Grade 2 Mathematics

Blackline Masters

BLM K—4.1

Assessment Checklist

Student's Name						Comments

BLM 2.N.1.1

Eyes and Fingers

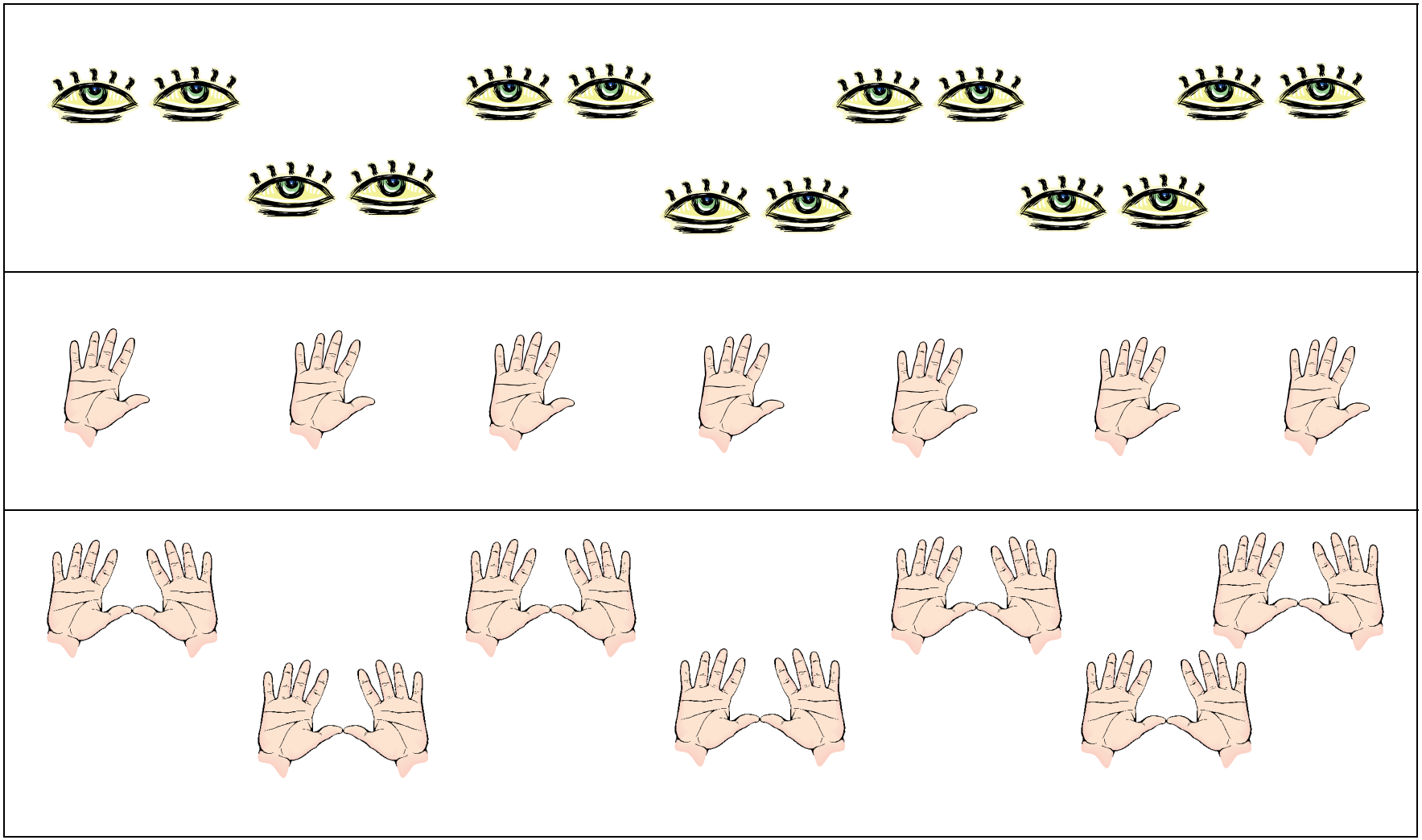

BLM 2.N.1.2

Ten-Strips

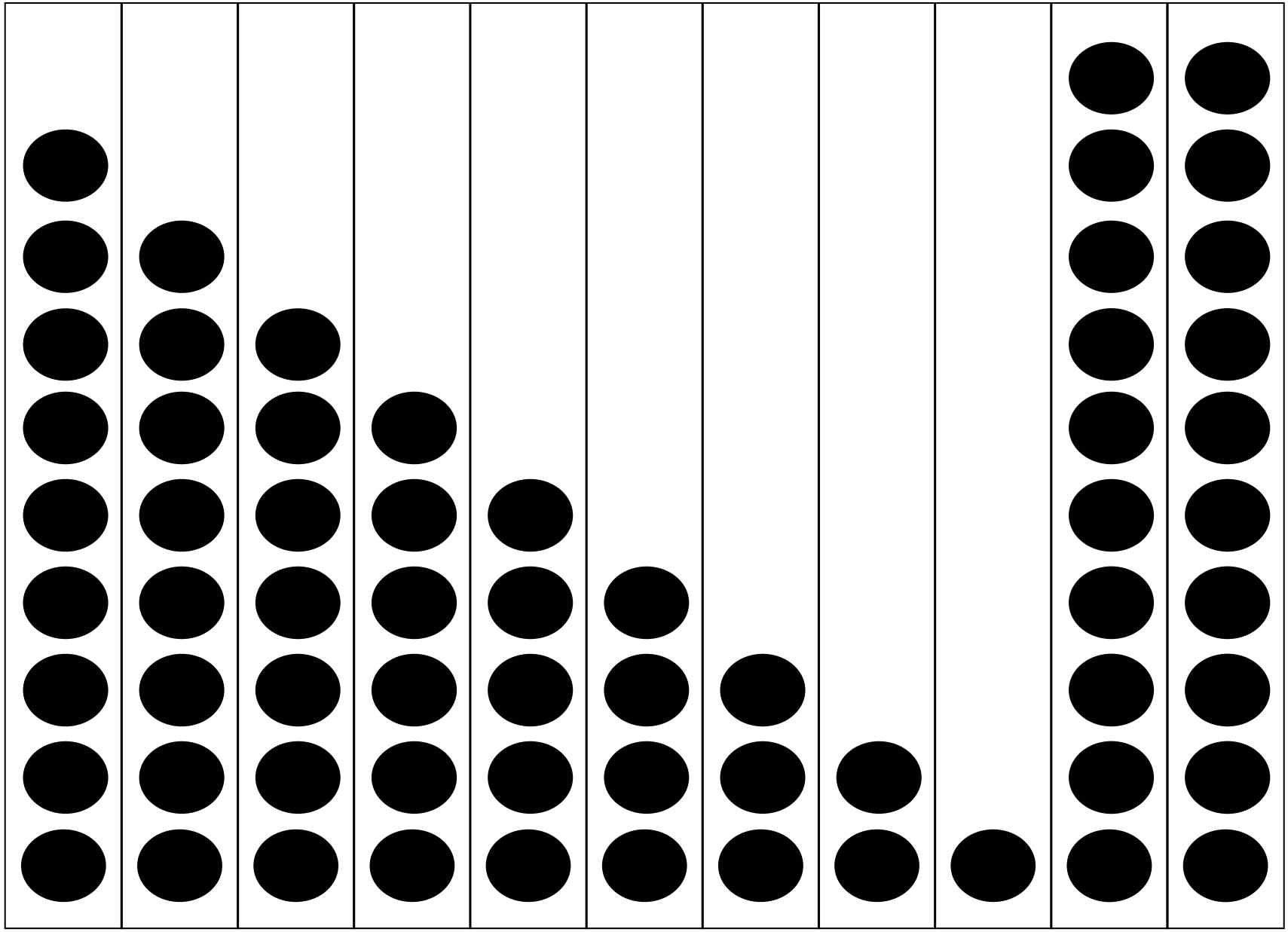

Ten-Strips (continued)

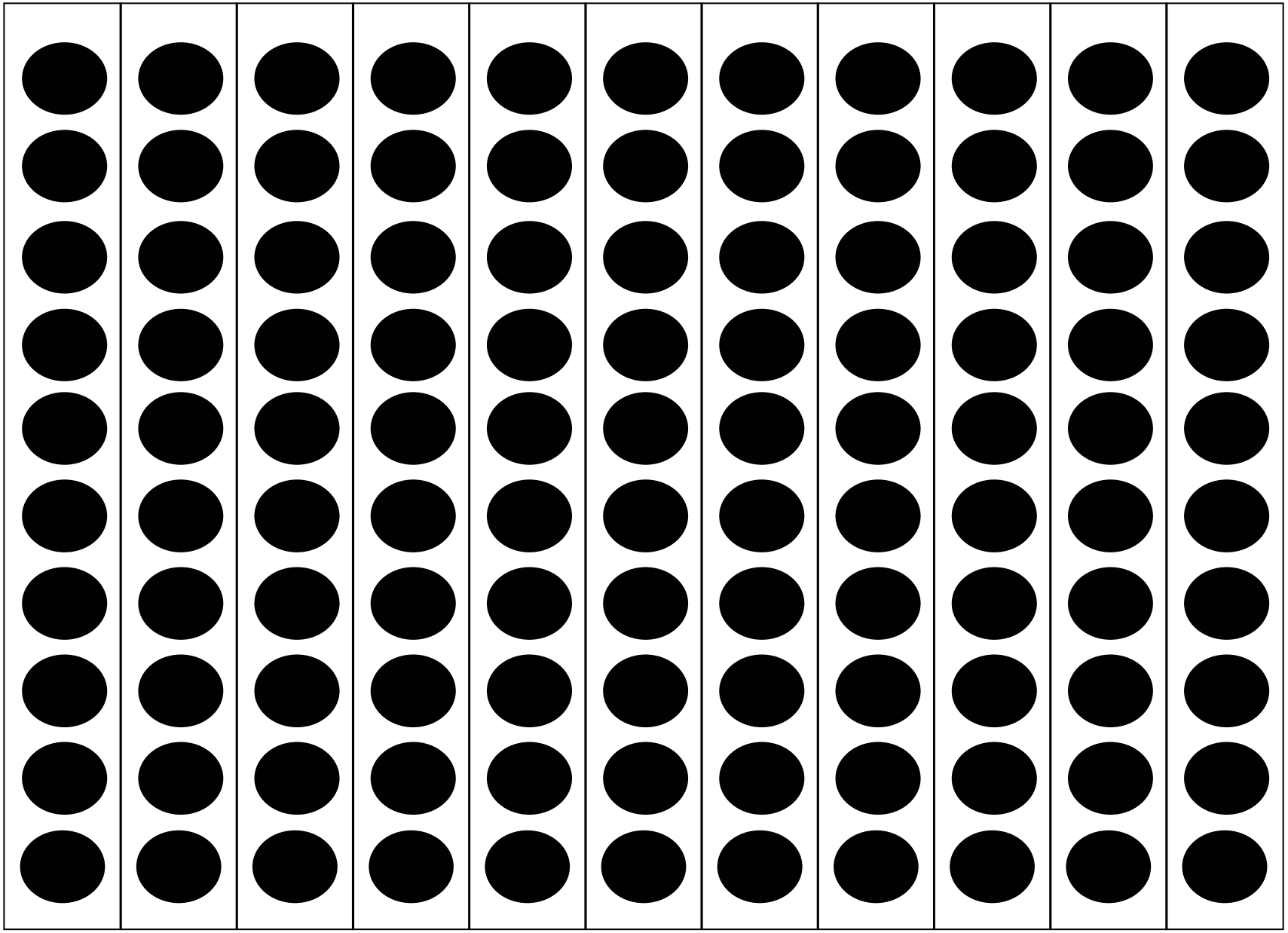

BLM 2.N.1.3

Hundred Chart

1	2	3	4	5	6	7	8	9	10
11	12	13	14	15	16	17	18	19	20
21	22	23	24	25	26	27	28	29	30
31	32	33	34	35	36	37	38	39	40
41	42	43	44	45	46	47	48	49	50
51	52	53	54	55	56	57	58	59	60
61	62	63	64	65	66	67	68	69	70
71	72	73	74	75	76	77	78	79	80
81	82	83	84	85	86	87	88	89	90
91	92	93	94	95	96	97	98	99	100

BLM 2.N.1.4

Number Cards 1 to 100

1	2
3	4

Number Cards 1 to 100 (continued)

5	6
7	8

Number Cards 1 to 100 (continued)

9	10
11	12

Number Cards 1 to 100 (continued)

13	14
15	16

Number Cards 1 to 100 (continued)

17	18
19	20

Number Cards 1 to 100 (continued)

21	22
23	24

Number Cards 1 to 100 (continued)

25	26
27	28

Number Cards 1 to 100 (continued)

29	30
31	32

Number Cards 1 to 100 (continued)

33	34
35	36

Number Cards 1 to 100 (continued)

37	38
39	40

Number Cards 1 to 100 (continued)

41	42
43	44

Number Cards 1 to 100 (continued)

45	46
47	48

Number Cards 1 to 100 (continued)

49	50
51	52

Number Cards 1 to 100 (continued)

53	54
55	56

Number Cards 1 to 100 (continued)

57	58
59	60

Number Cards 1 to 100 (continued)

61	62
63	64

Number Cards 1 to 100 (continued)

65	66
67	68

Number Cards 1 to 100 (continued)

69	70
71	72

Number Cards 1 to 100 (continued)

73	74
75	76

Number Cards 1 to 100 (continued)

77	78
79	80

Number Cards 1 to 100 (continued)

81	82
83	84

Number Cards 1 to 100 (continued)

85	86
87	88

Number Cards 1 to 100 (continued)

89	90
91	92

Number Cards 1 to 100 (continued)

93	94
95	96

Number Cards 1 to 100 (continued)

97	98
99	0

Number Cards 1 to 100 (continued)

100	

Spinner by 2s, 5s, and 10s

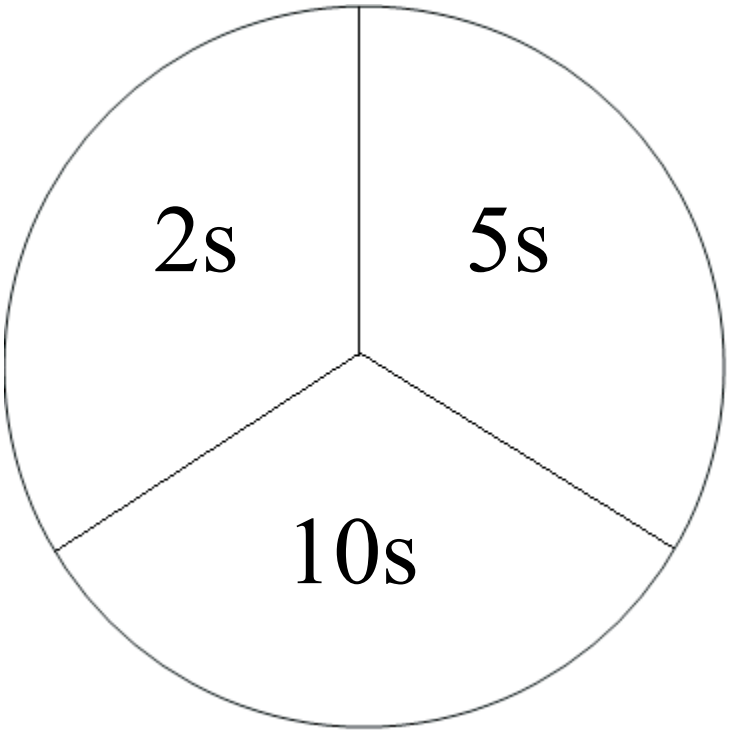

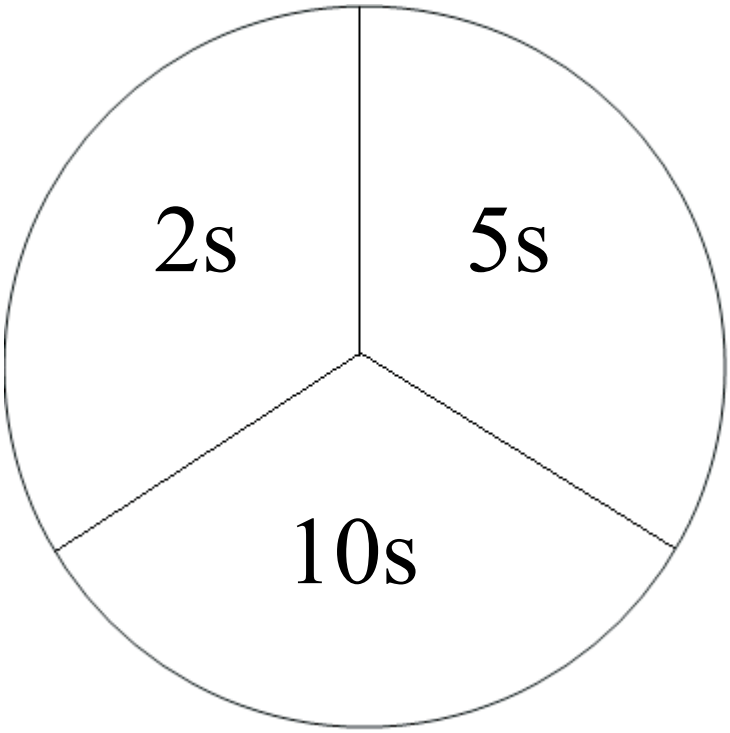

BLM 2.N.2.1

Large Ten Frames

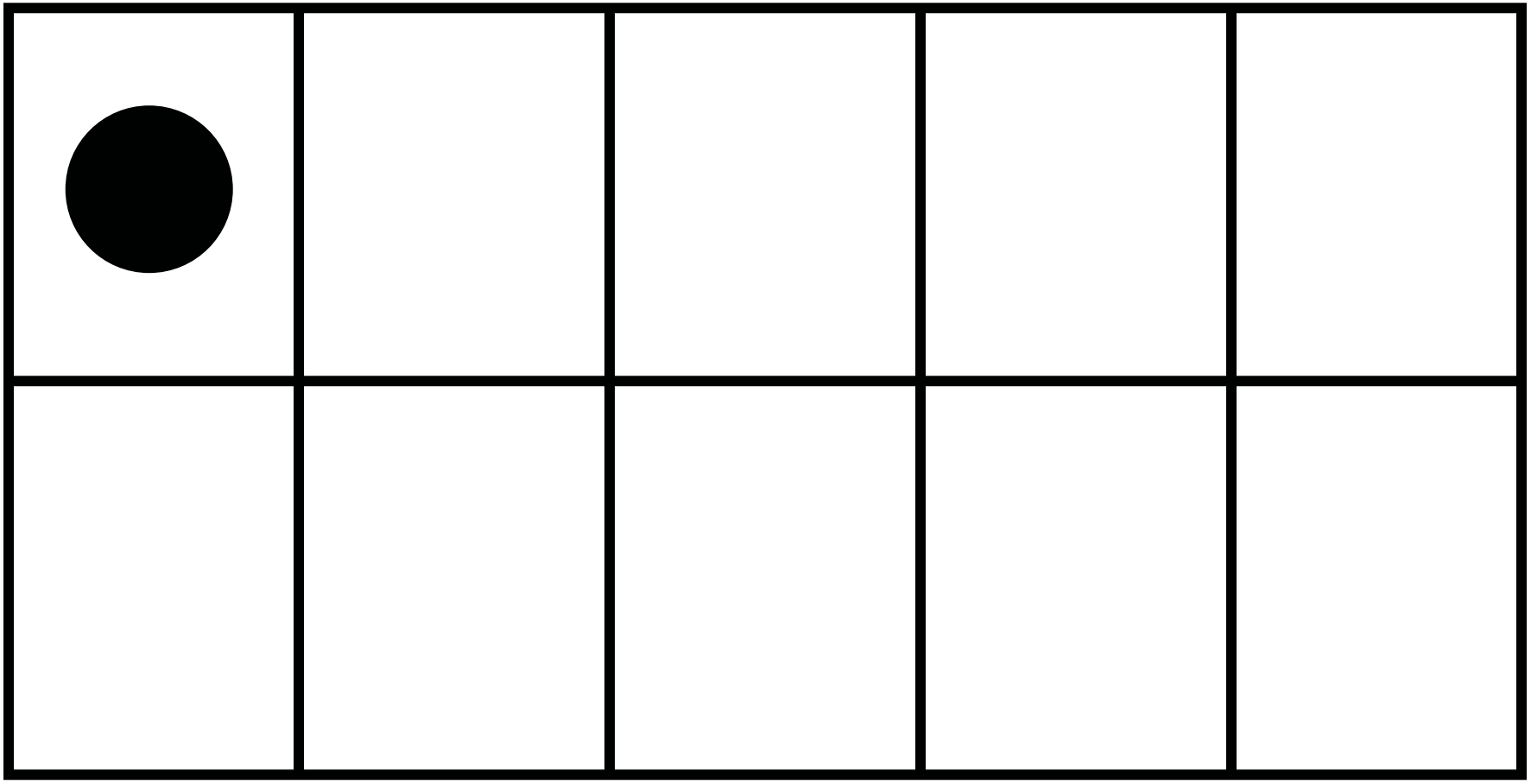

BLM 2.N.2.1

Large Ten Frames (continued)

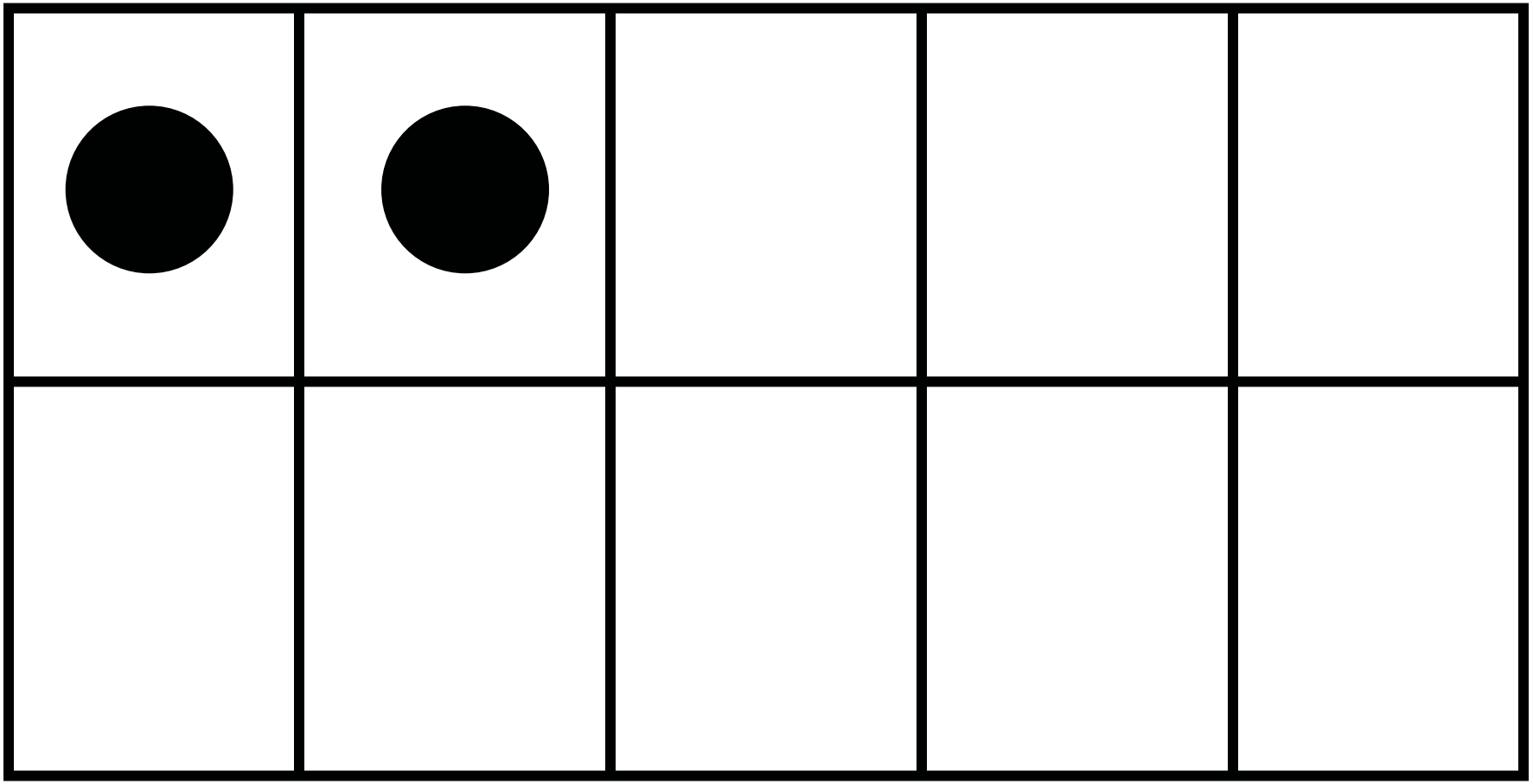

BLM 2.N.2.1

Large Ten Frames (continued)

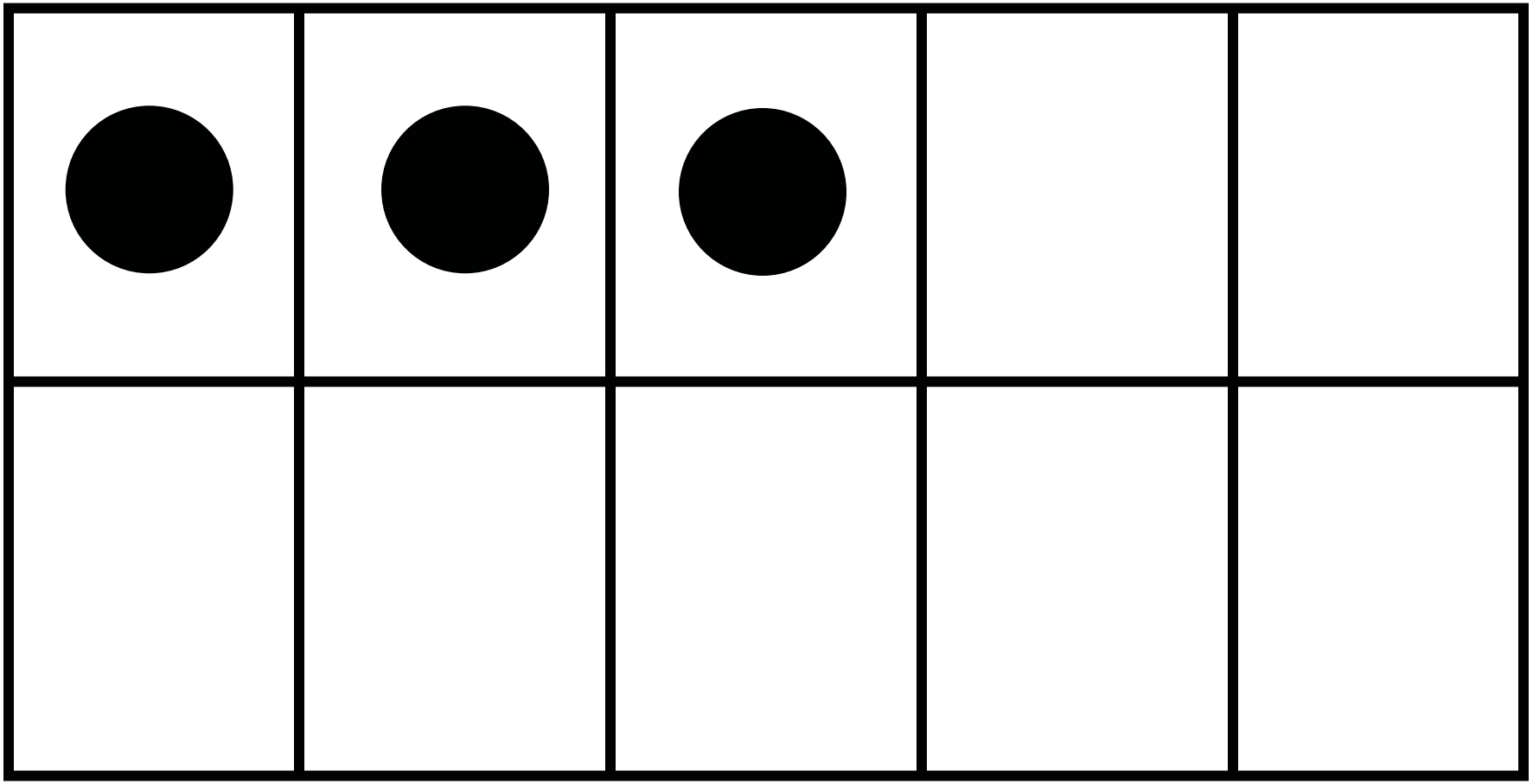

BLM 2.N.2.1

Large Ten Frames (continued)

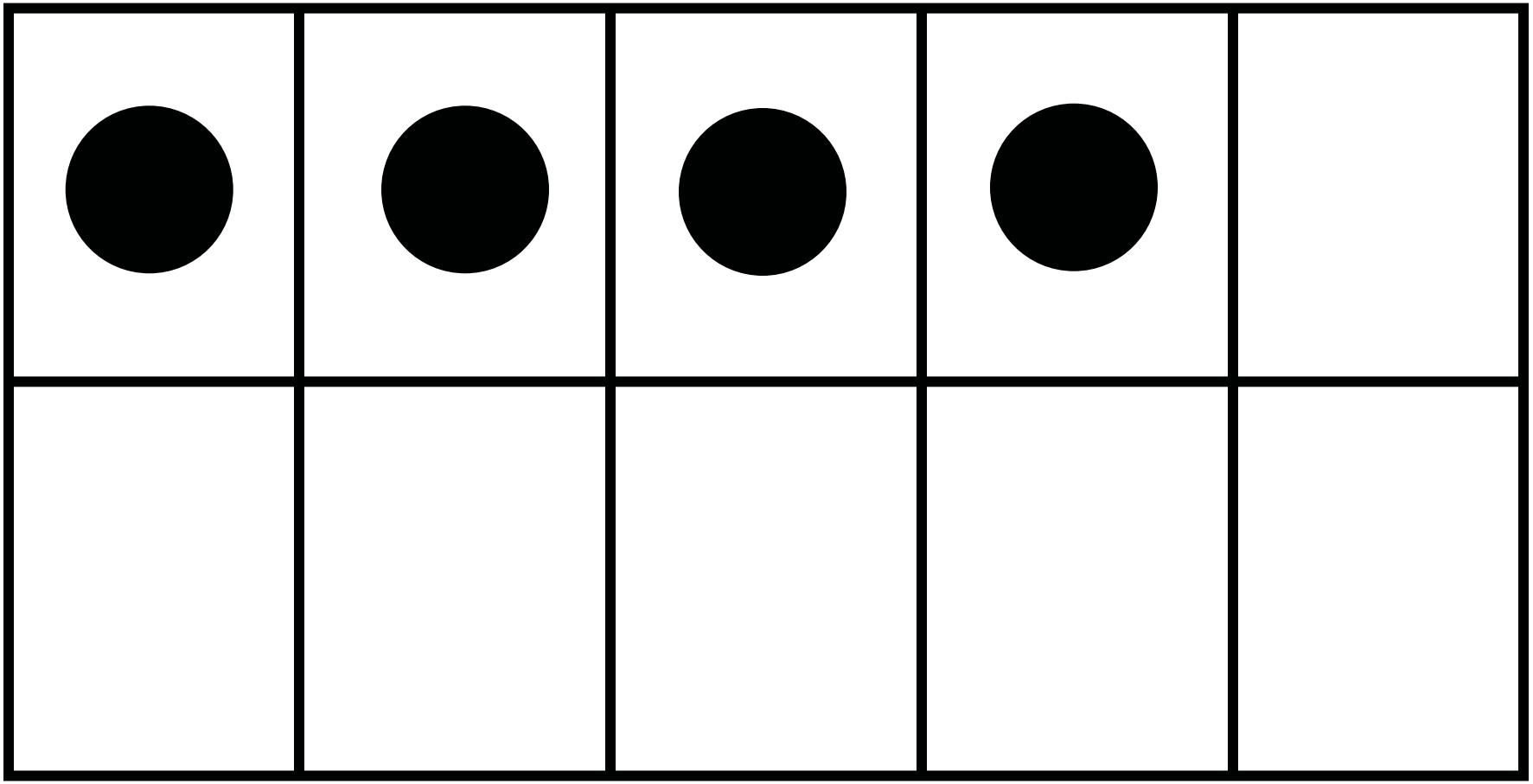

BLM 2.N.2.1

Large Ten Frames (continued)

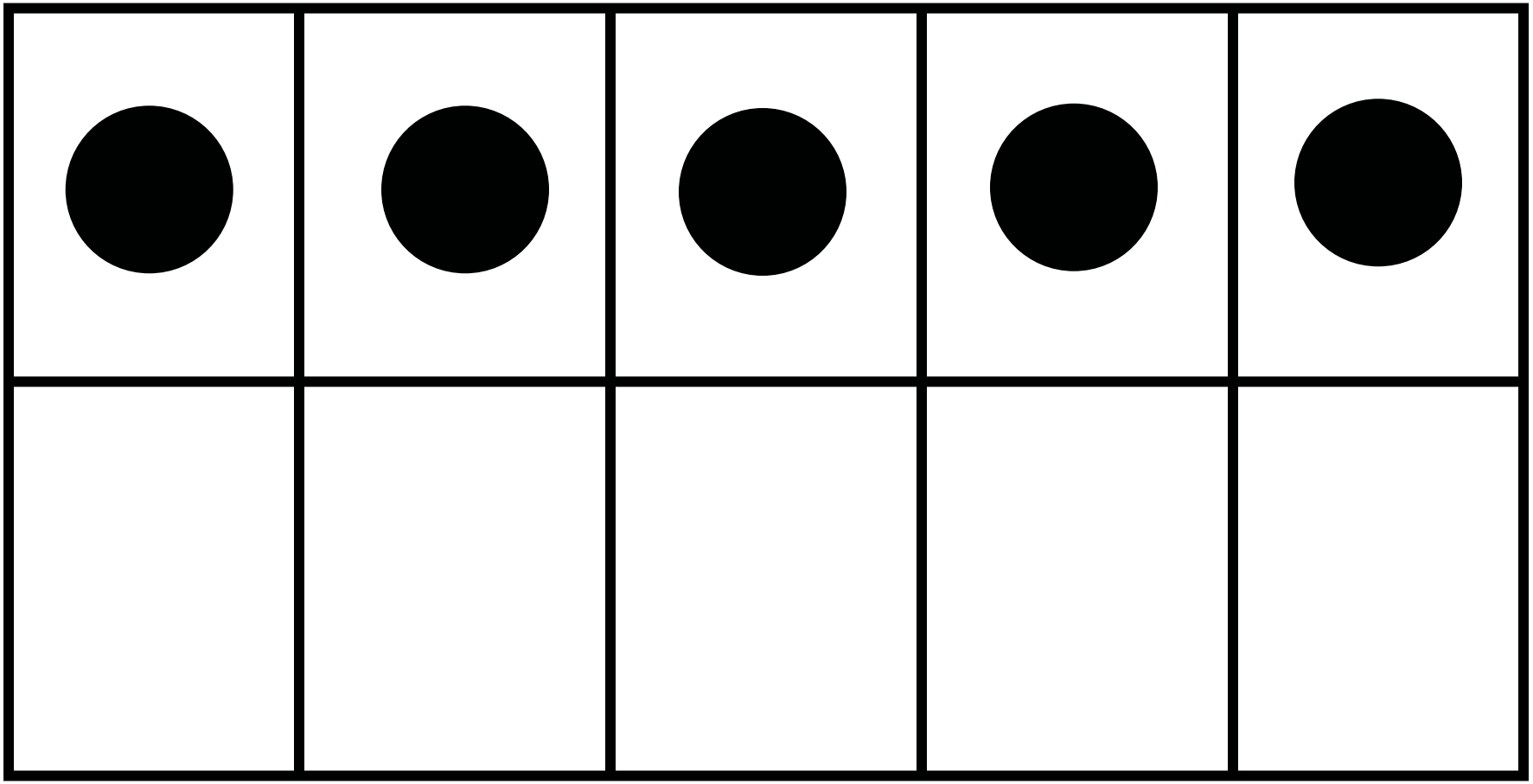

BLM 2.N.2.1

Large Ten Frames (continued)

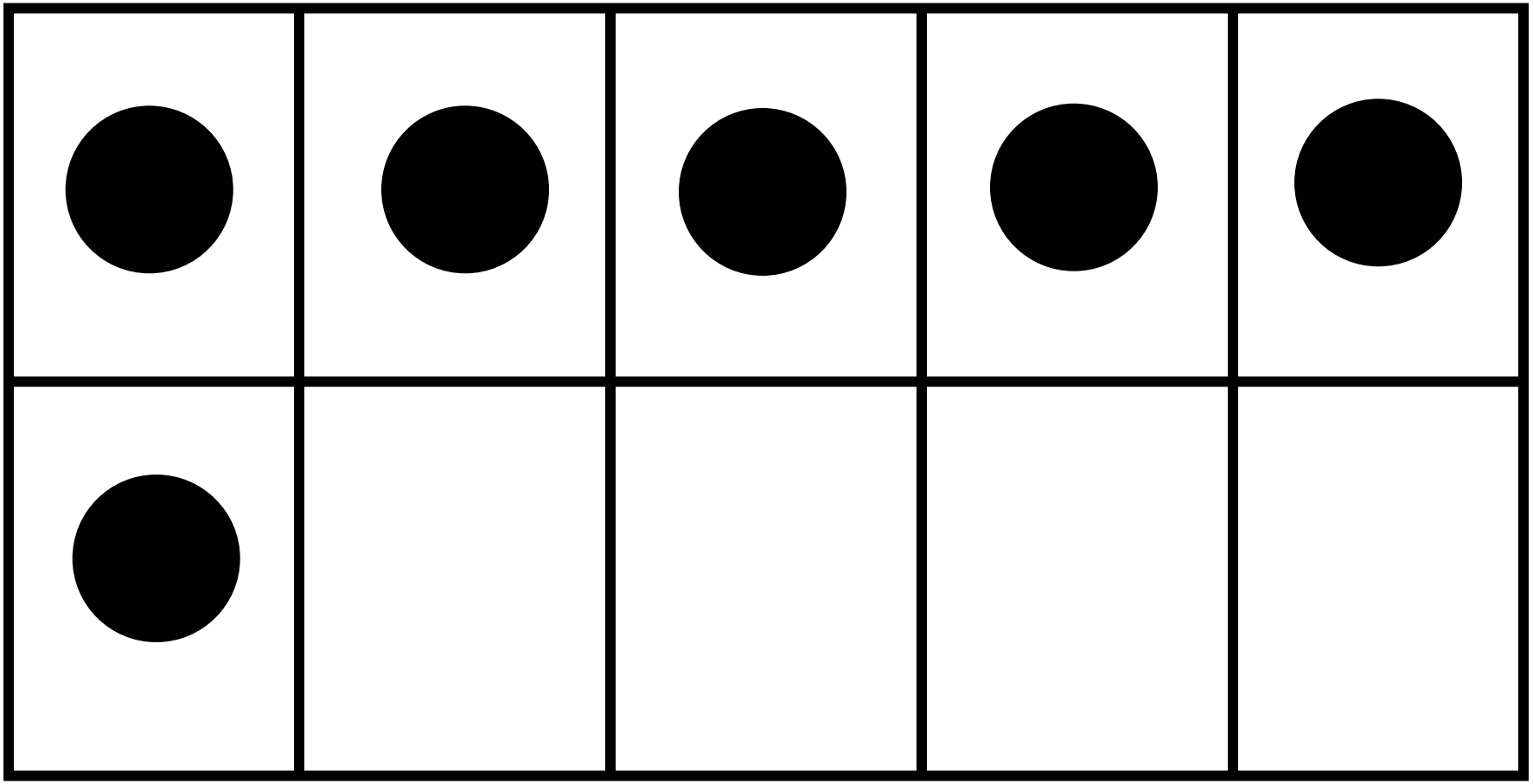

BLM 2.N.2.1

Large Ten Frames (continued)

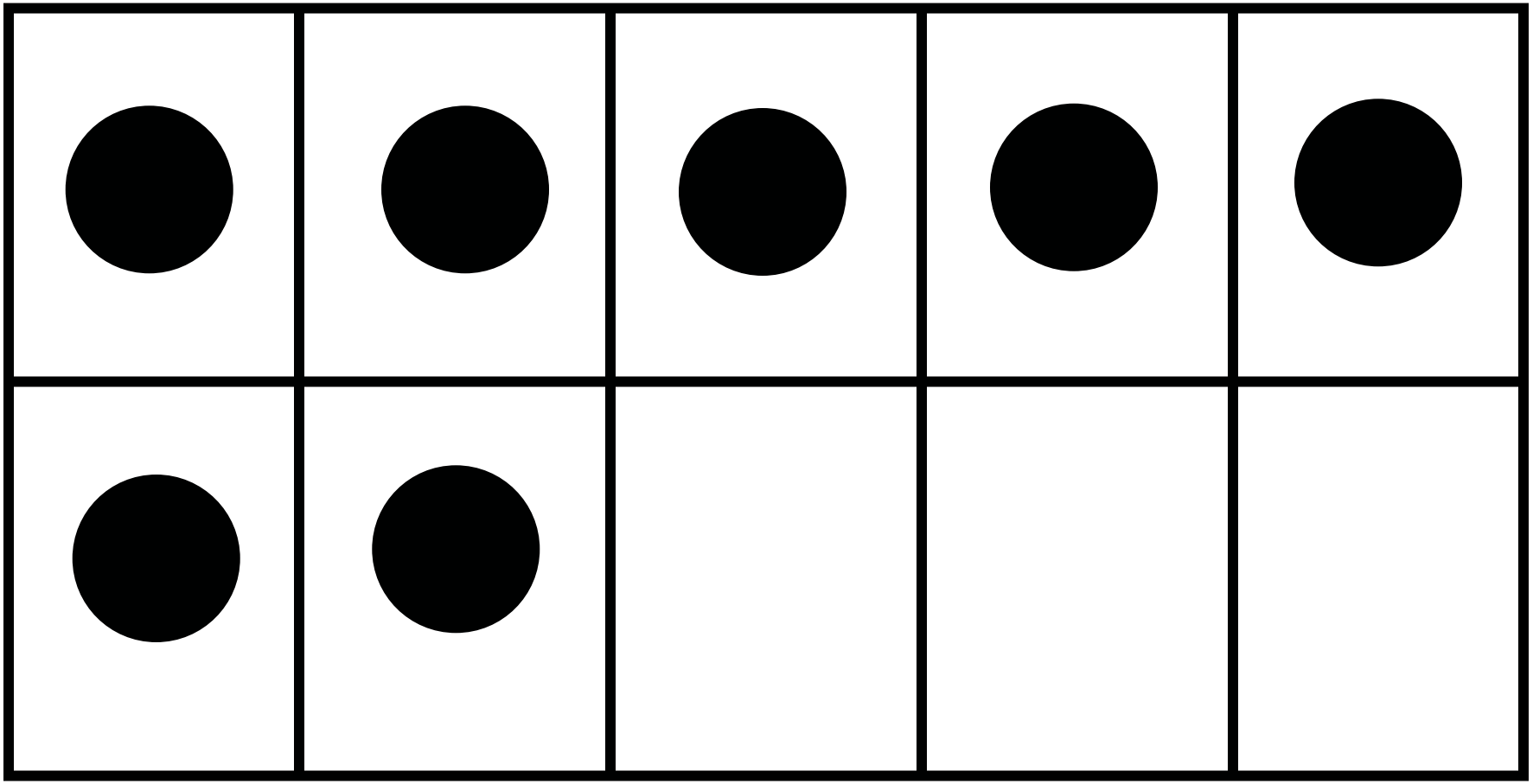

BLM 2.N.2.1

Large Ten Frames (continued)

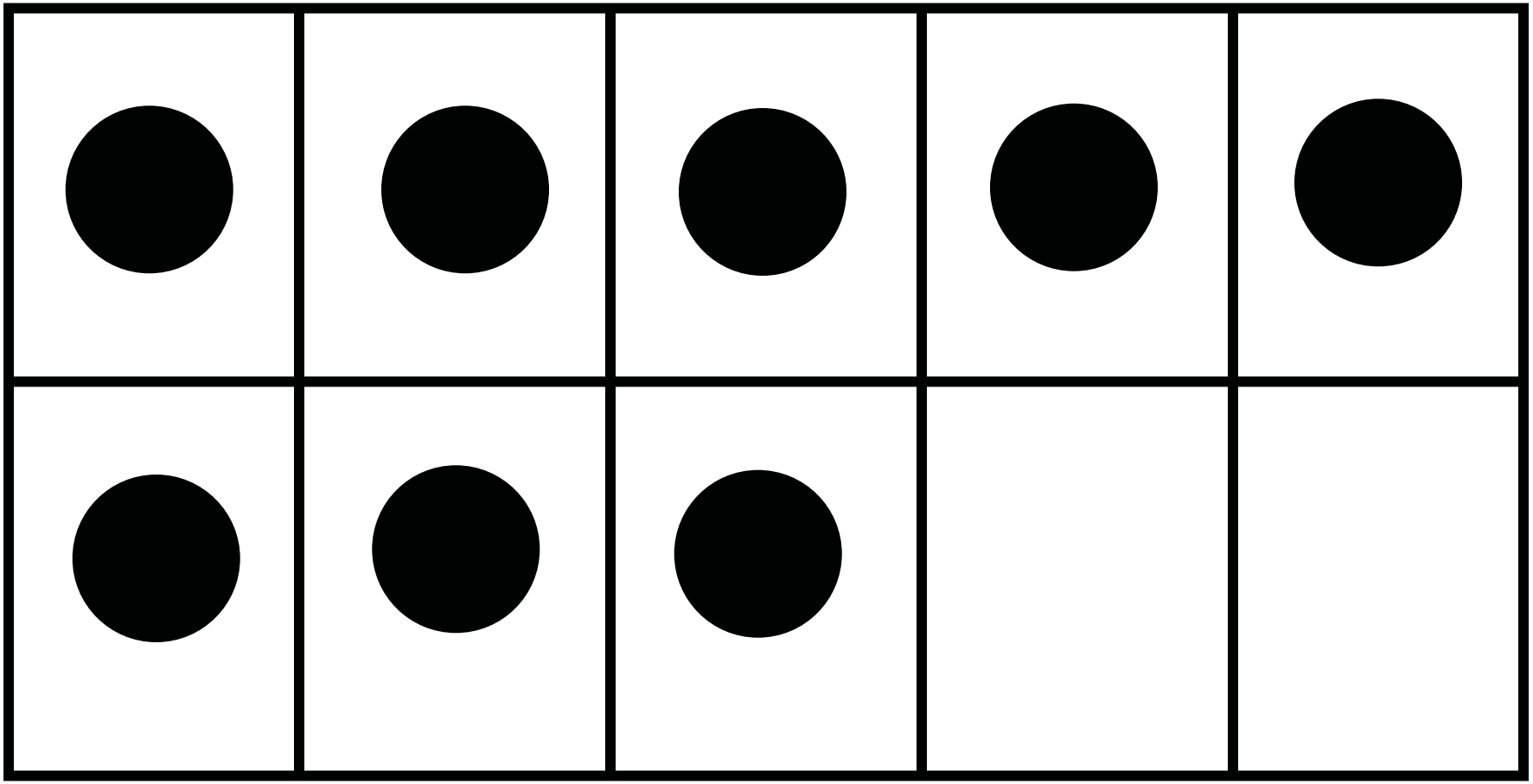

BLM 2.N.2.1

Large Ten Frames (continued)

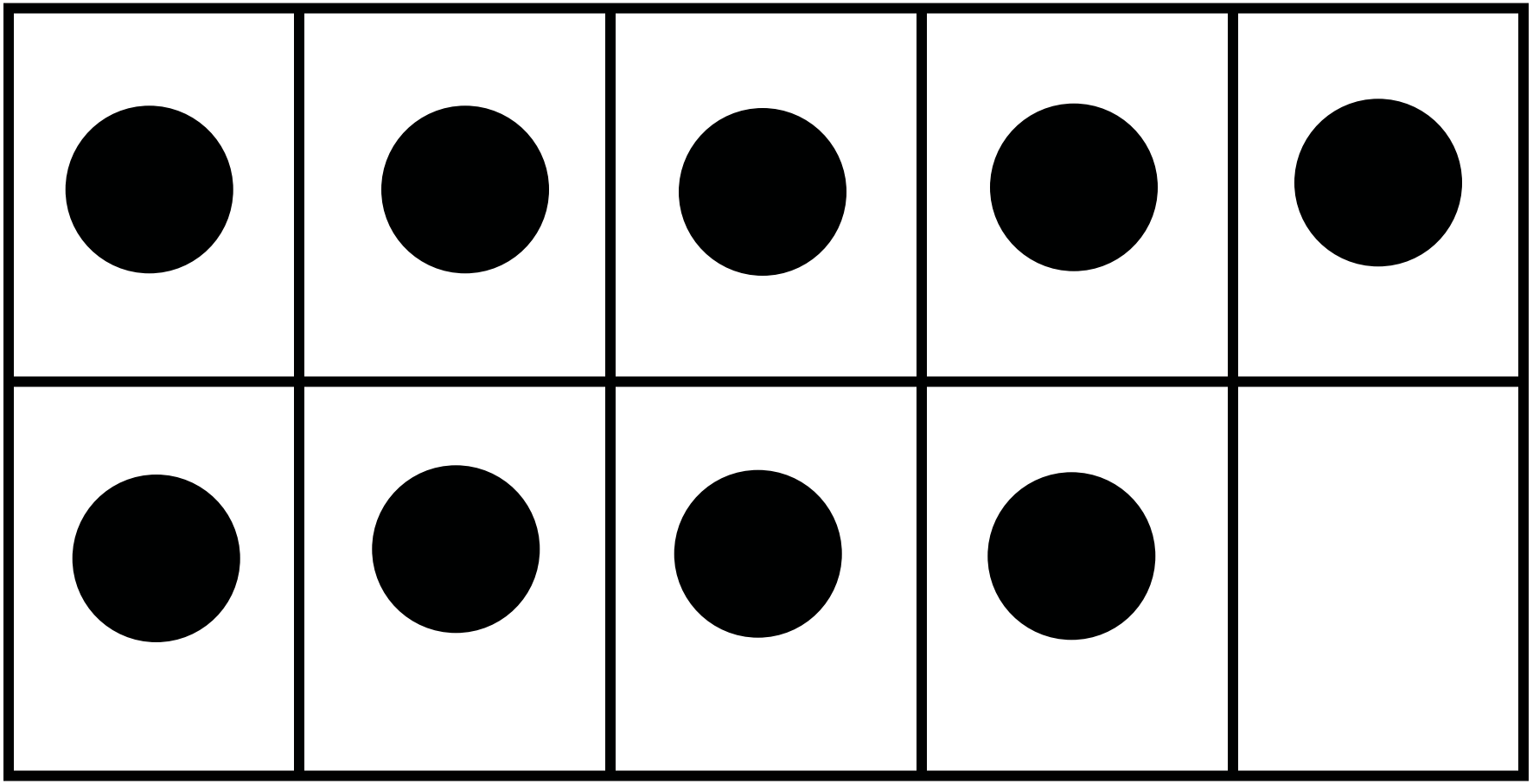

BLM 2.N.2.1

Large Ten Frames (continued)

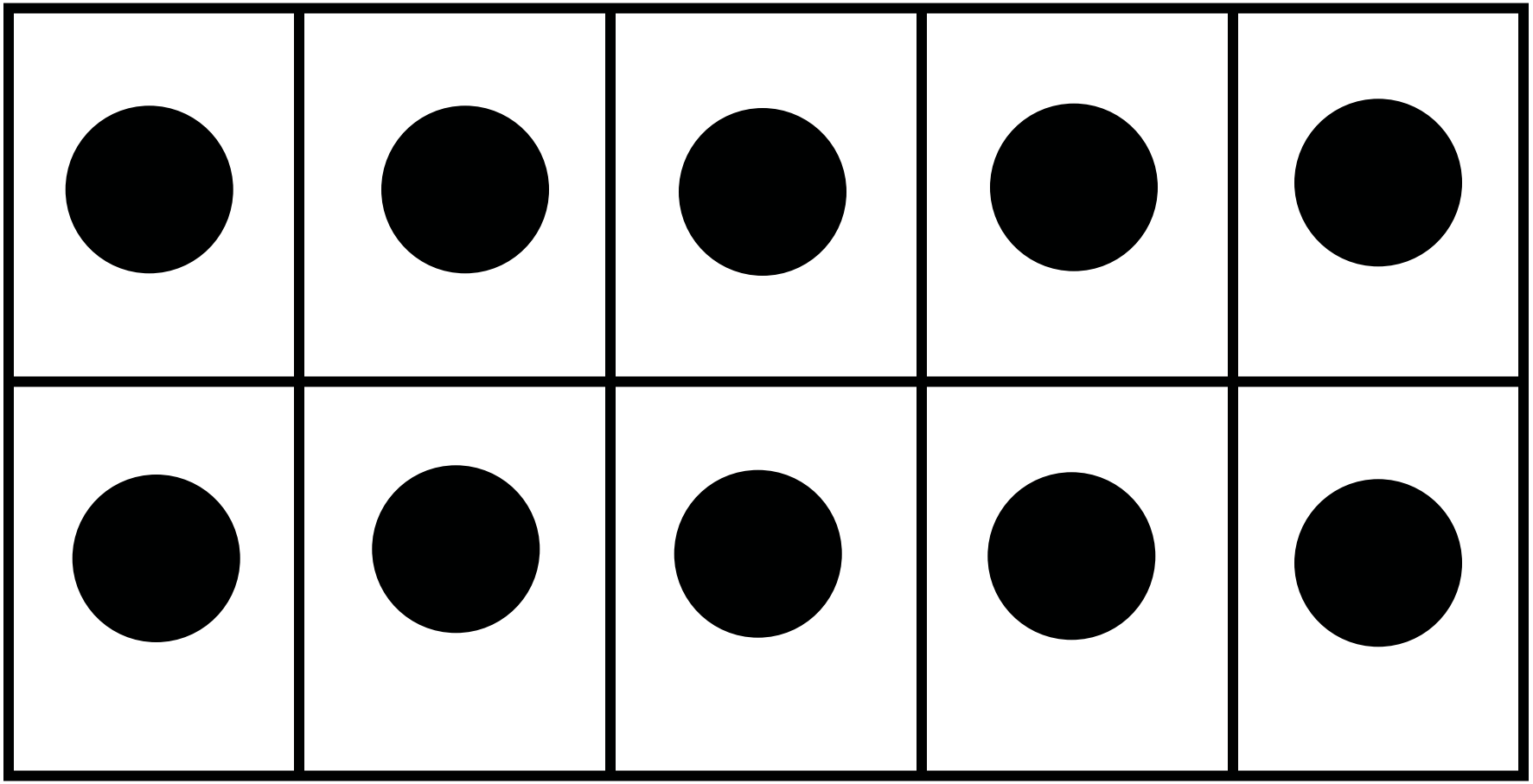

BLM 2.N.2.1

Large Ten Frames (continued)

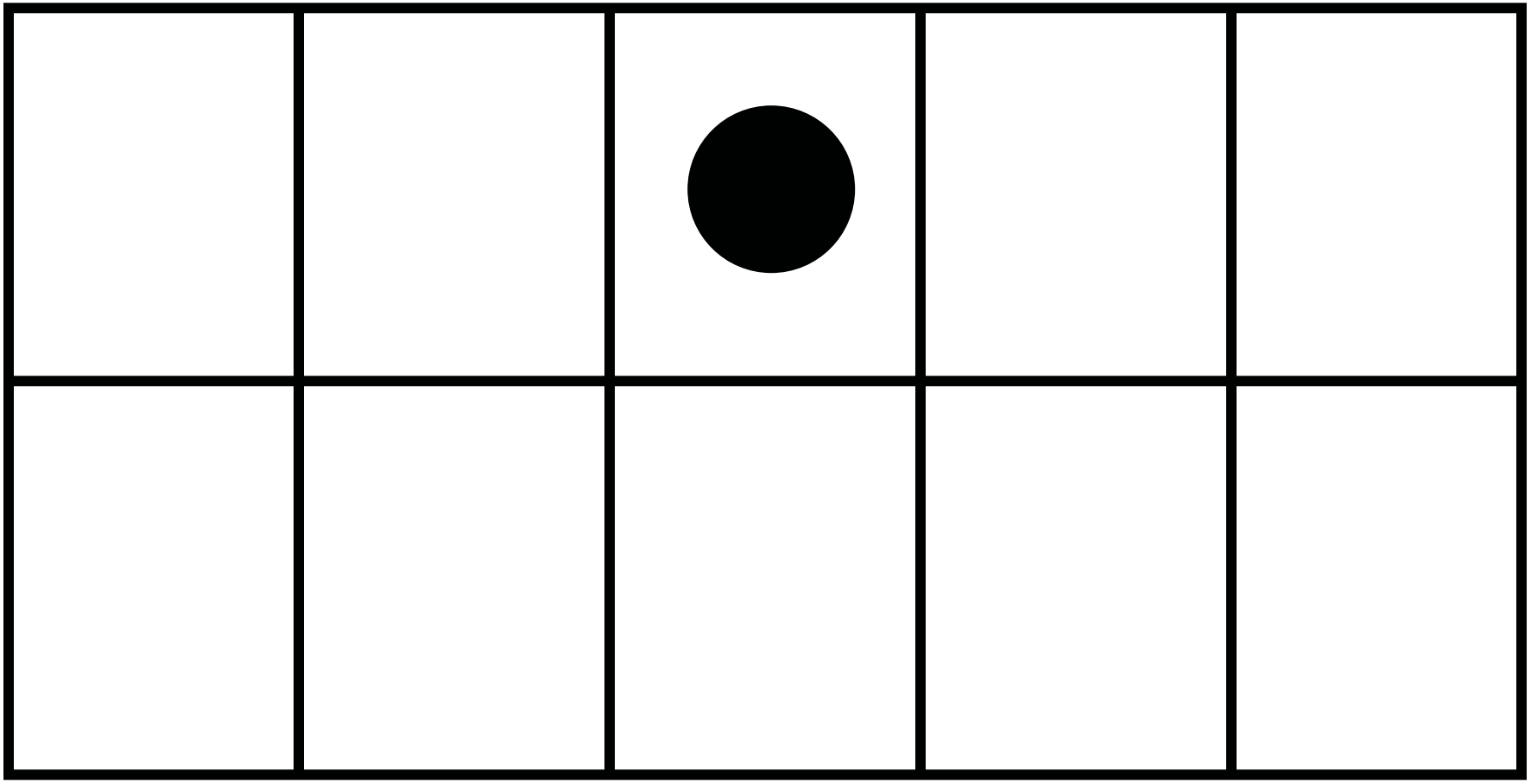

BLM 2.N.2.1

Large Ten Frames (continued)

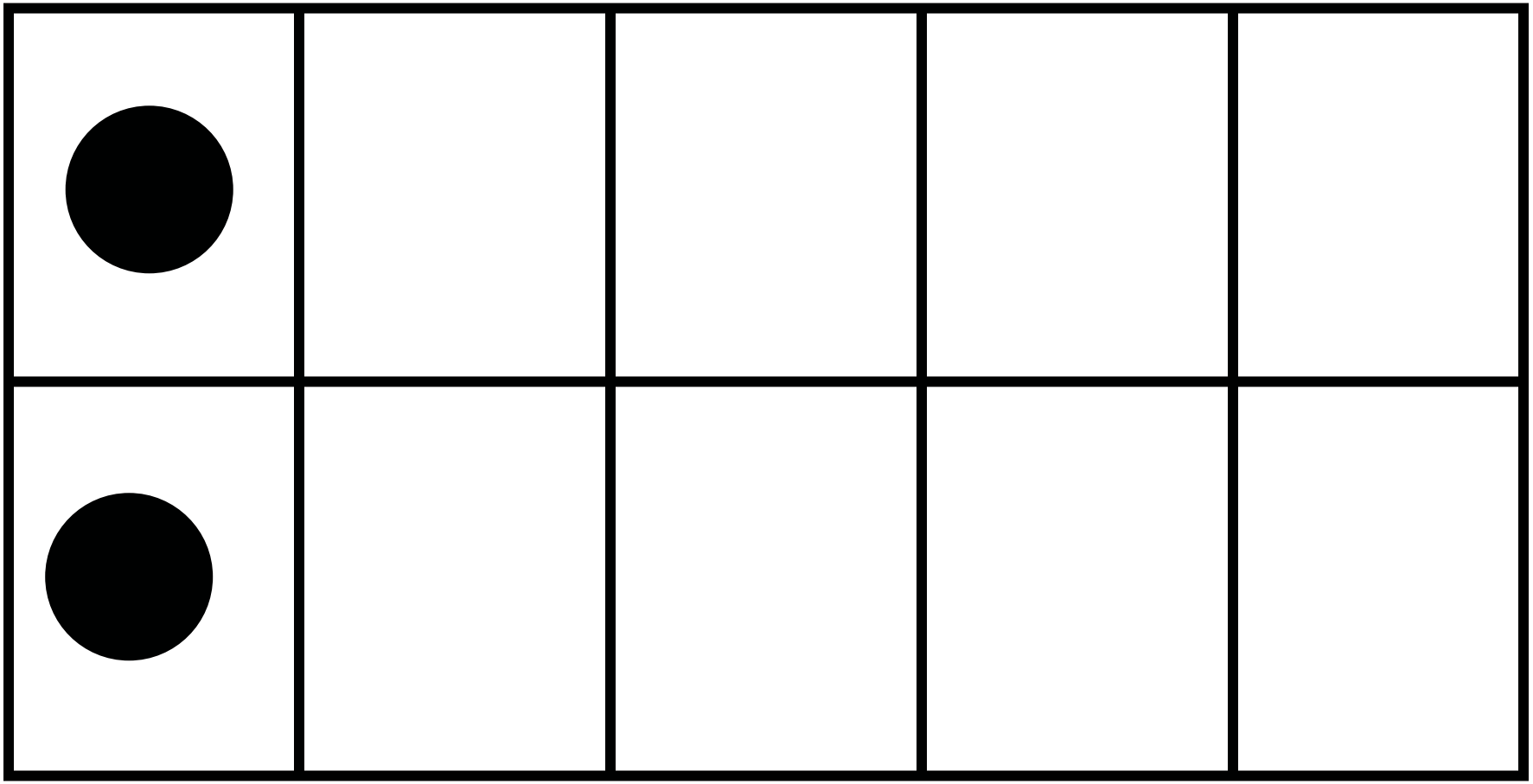

BLM 2.N.2.1

Large Ten Frames (continued)

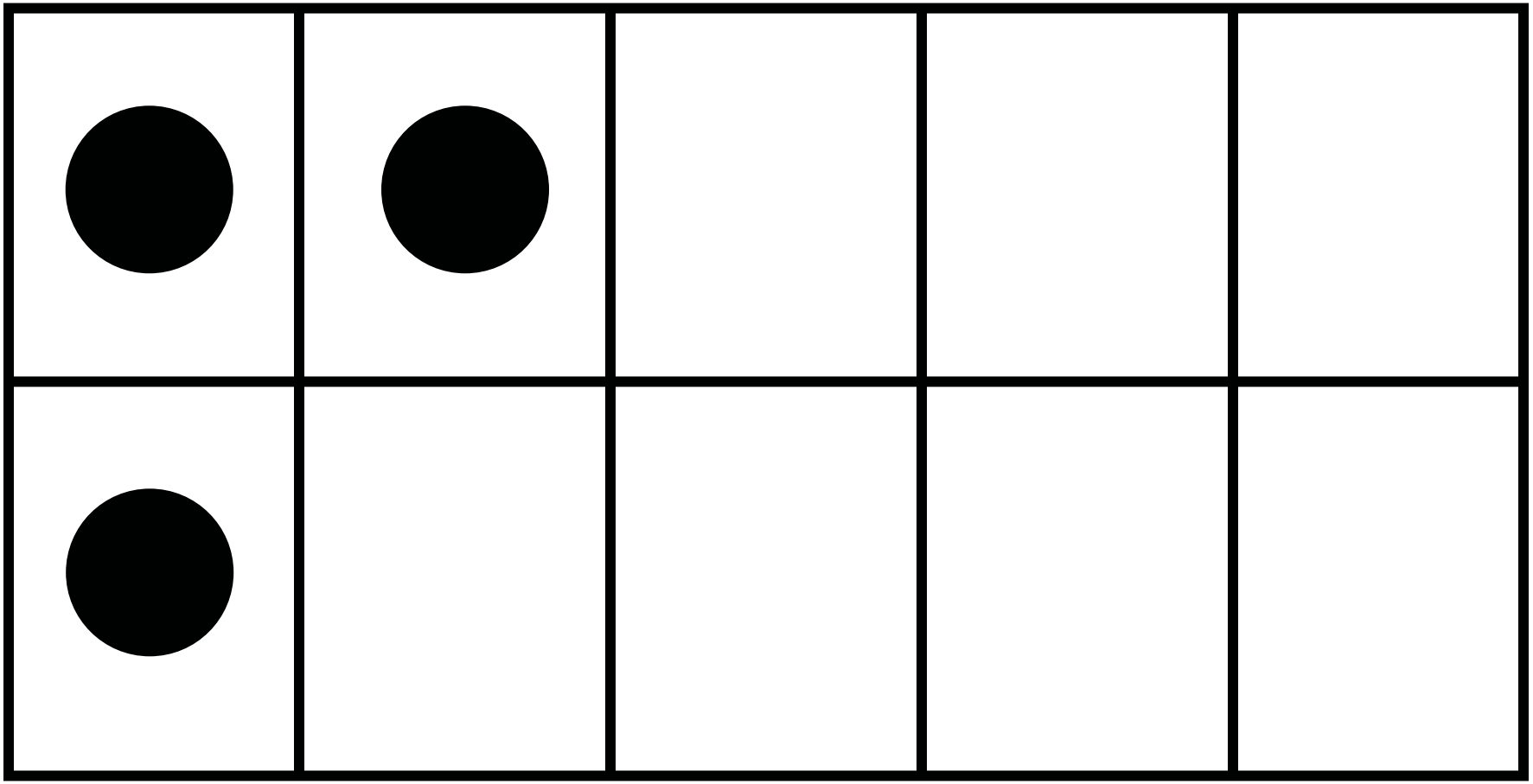

BLM 2.N.2.1

Large Ten Frames (continued)

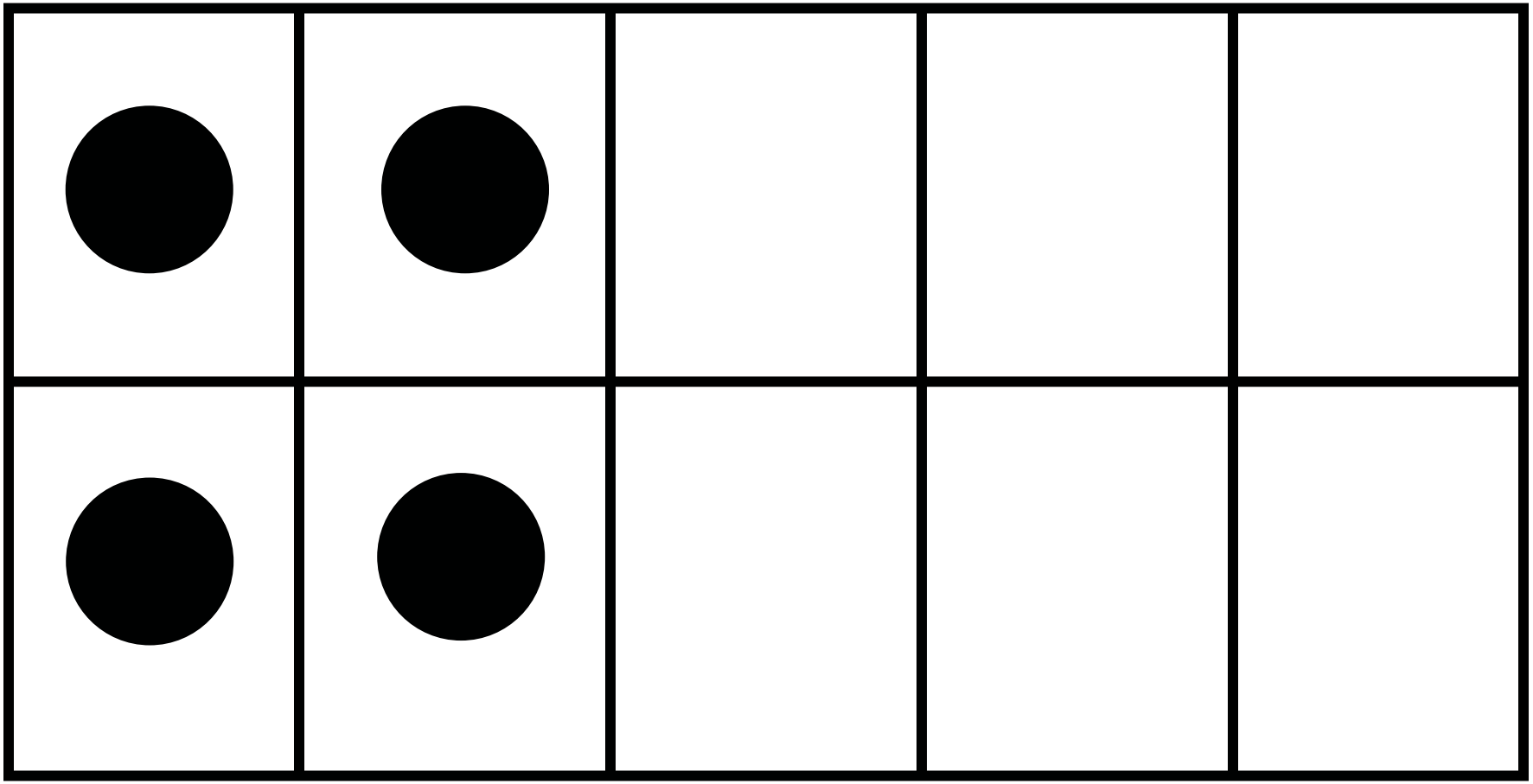

BLM 2.N.2.1

Large Ten Frames (continued)

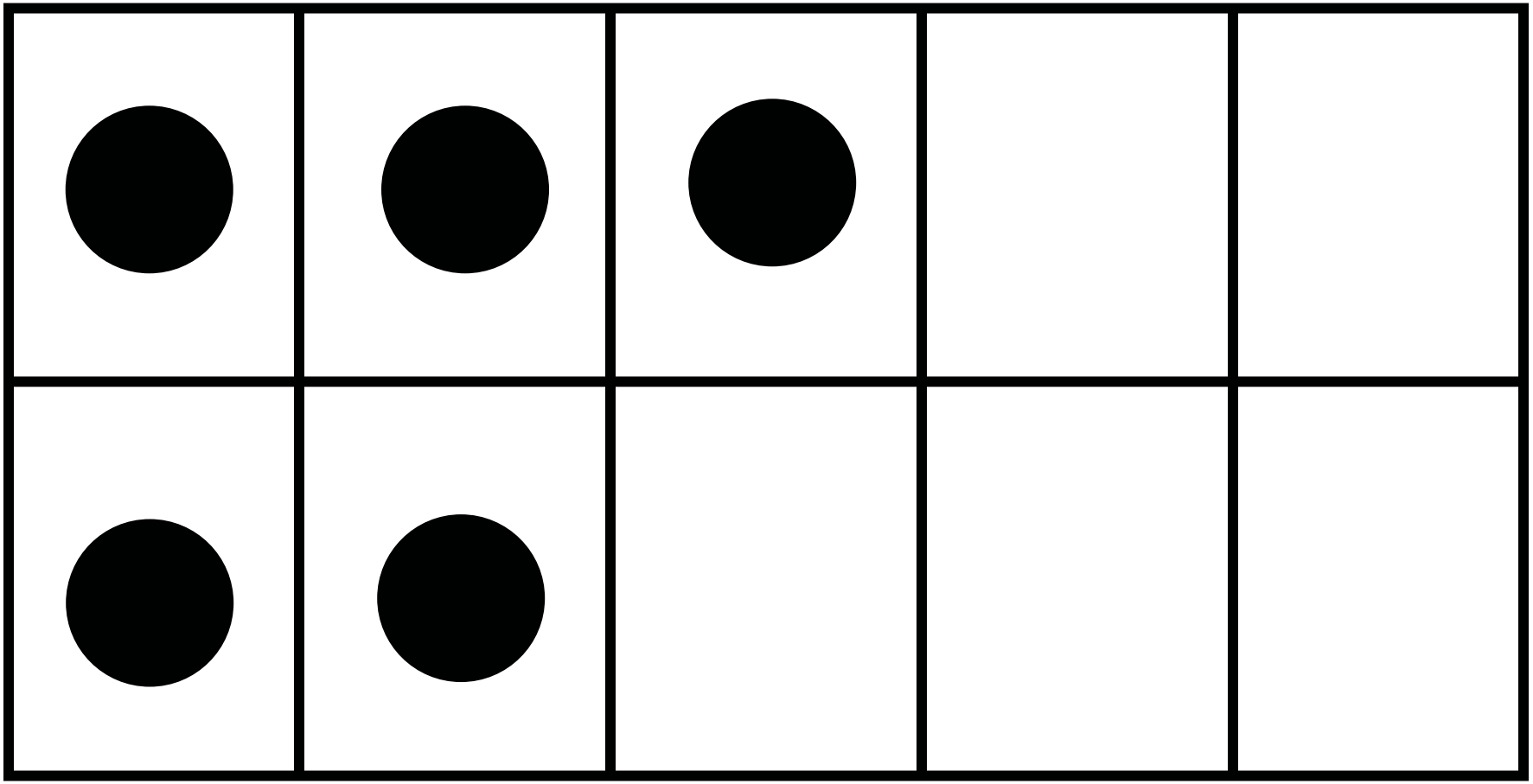

BLM 2.N.2.1

Large Ten Frames (continued)

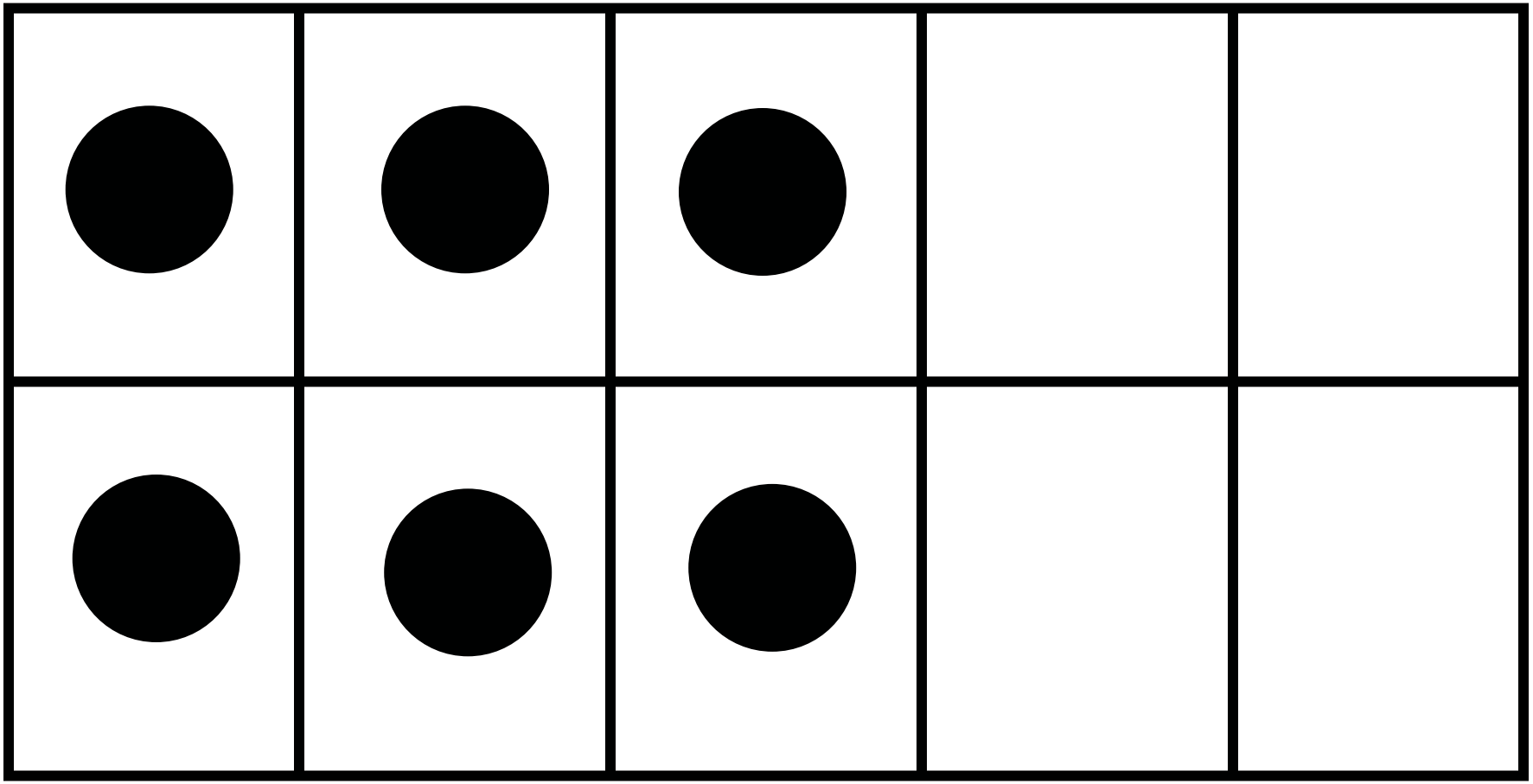

BLM 2.N.2.1

Large Ten Frames (continued)

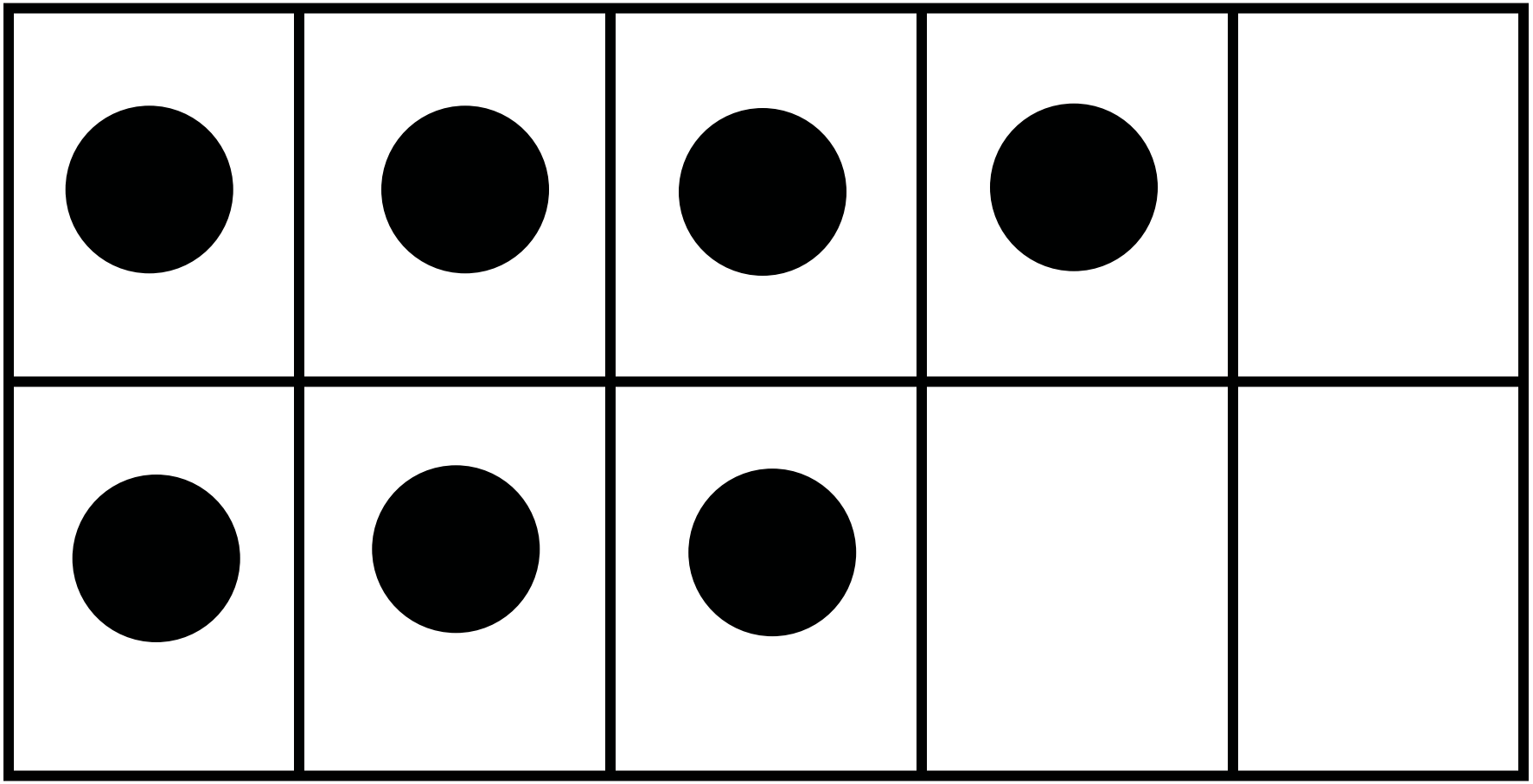

BLM 2.N.2.1

Large Ten Frames (continued)

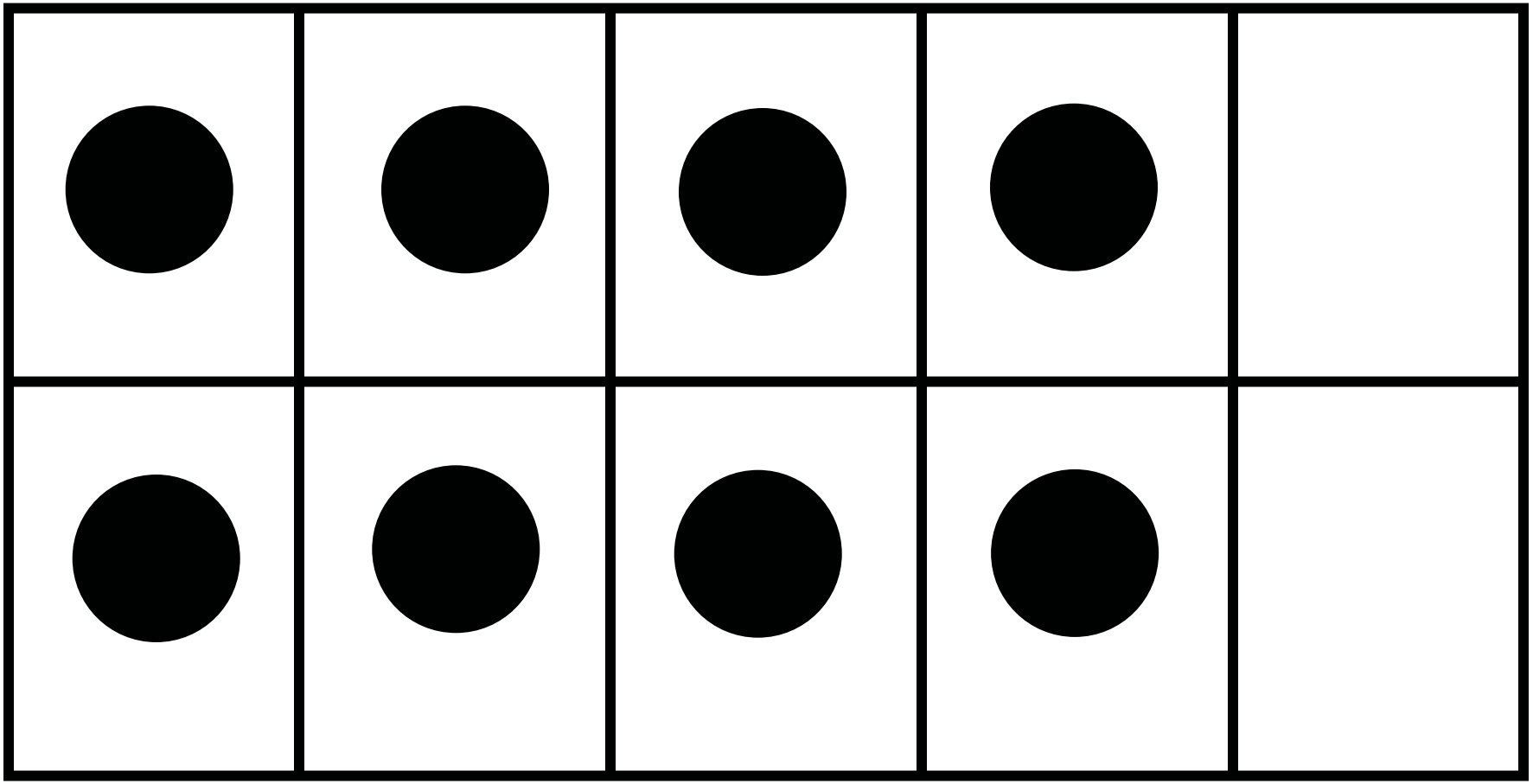

BLM 2.N.2.1

Large Ten Frames (continued)

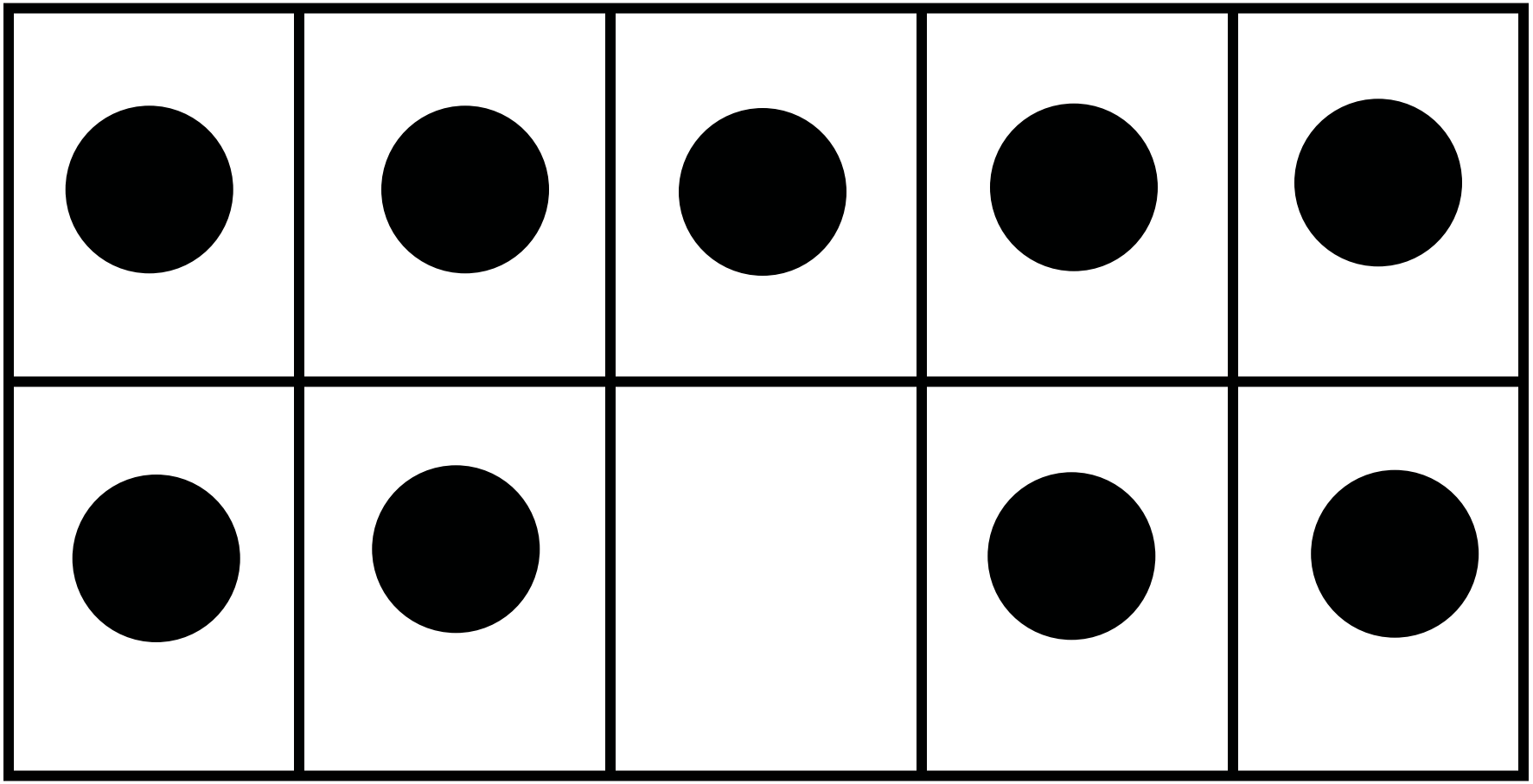

BLM 2.N.2.1

Large Ten Frames (continued)

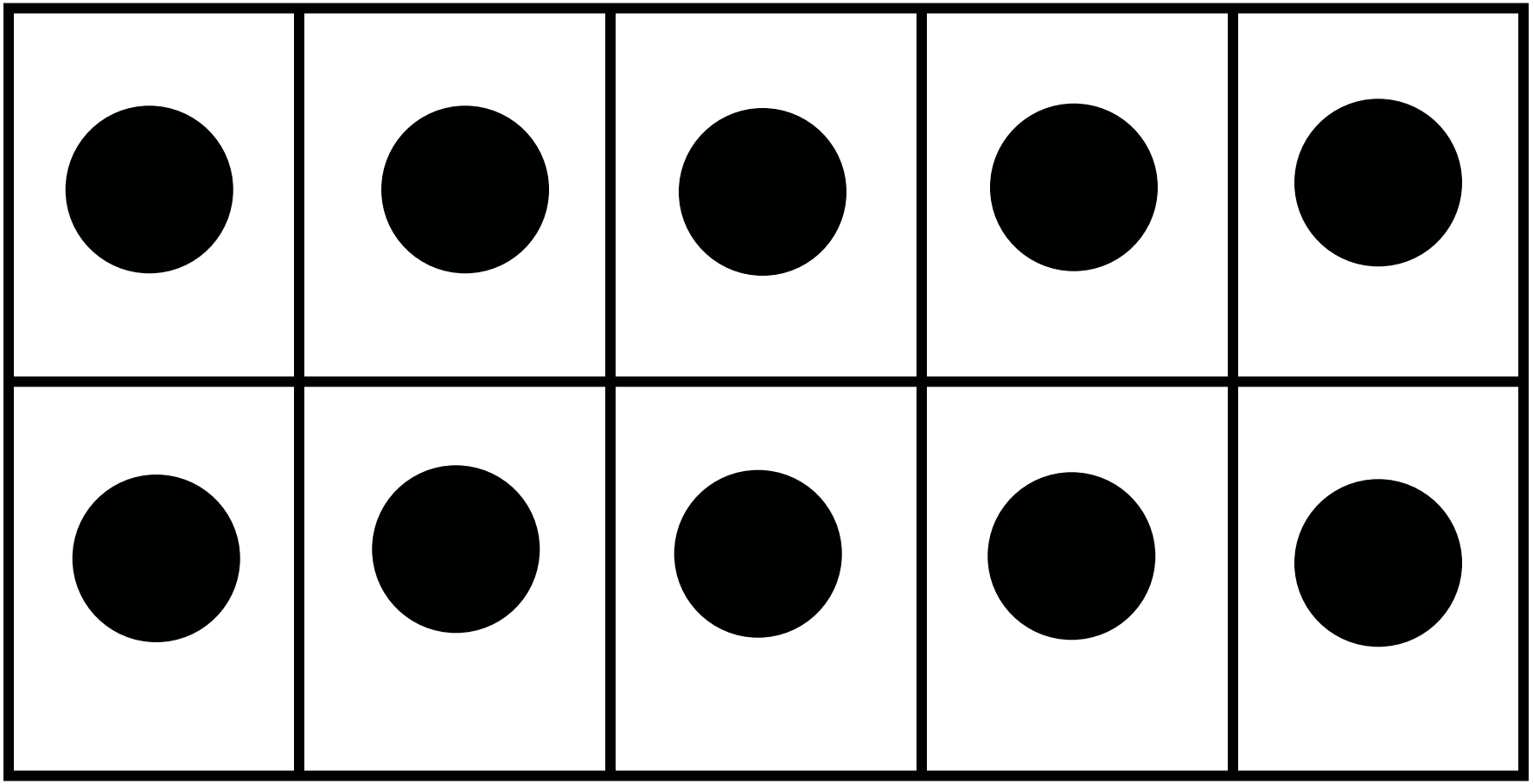

BLM 2.N.2.2

Centimetre Grid Paper

Ordinal Concentration Cards

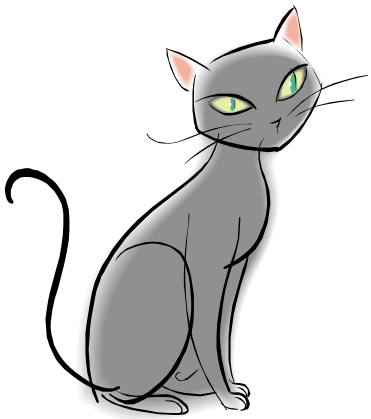

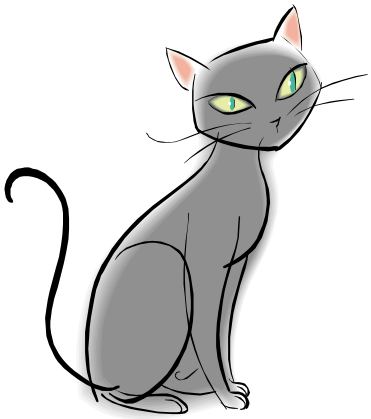

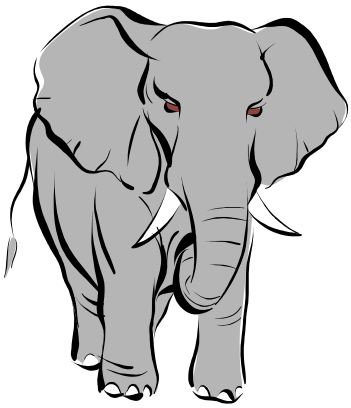

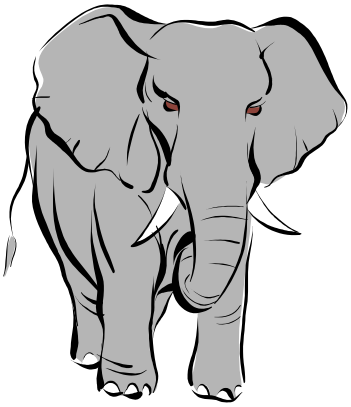

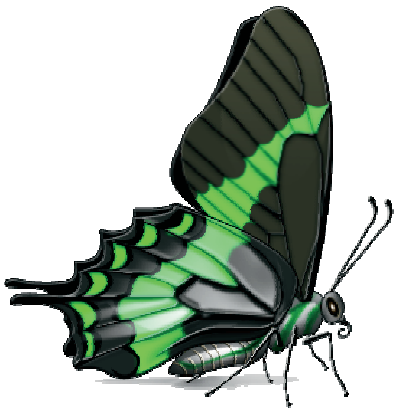

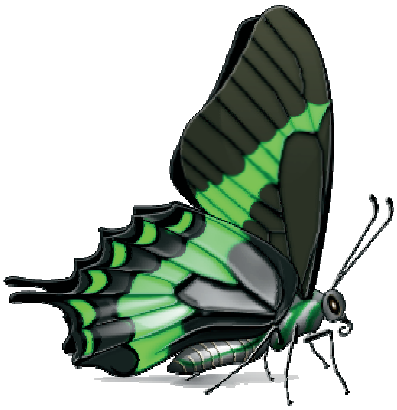

Ordinal Concentration Cards (continued)

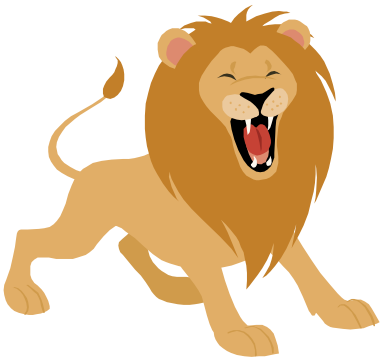

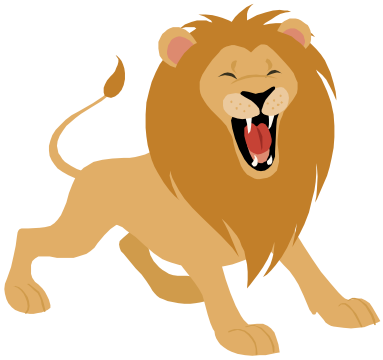

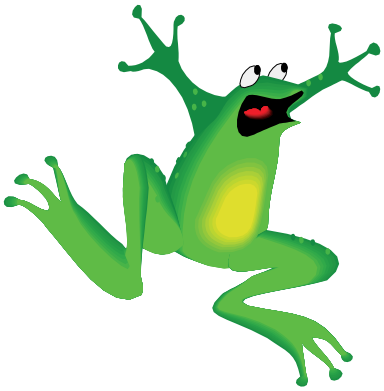

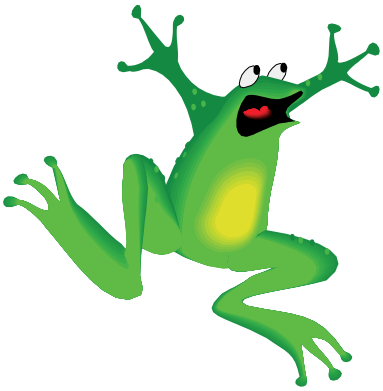

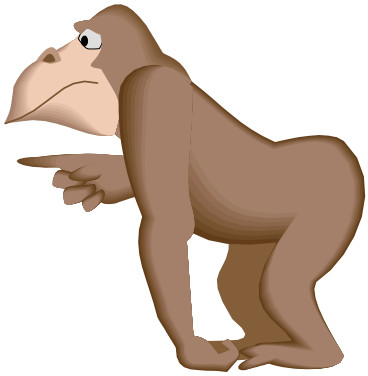

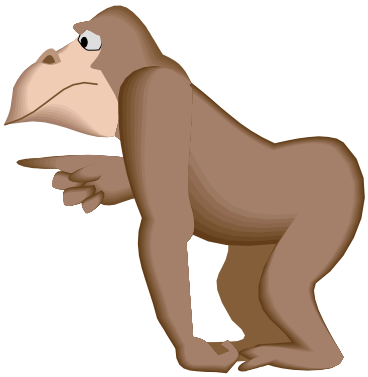

Ordinal Concentration Cards (continued)

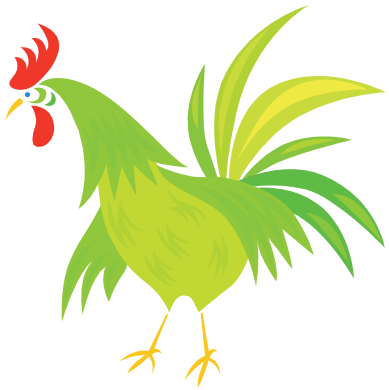

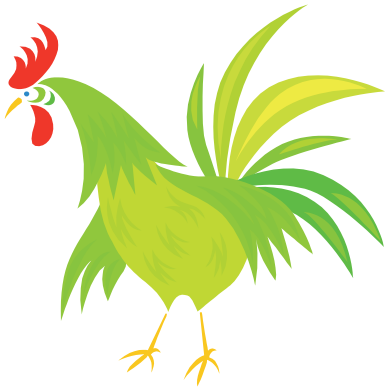

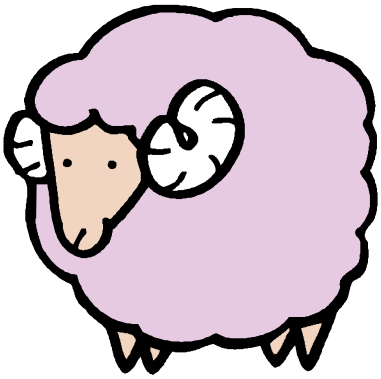

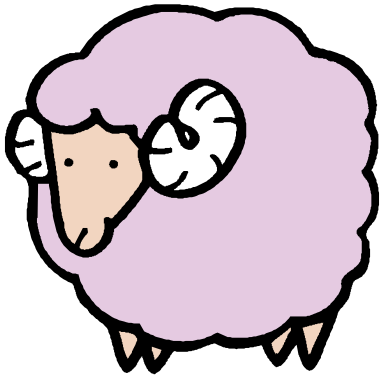

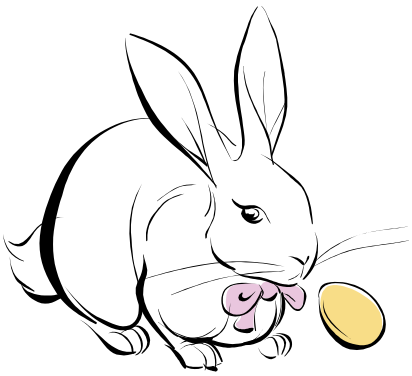

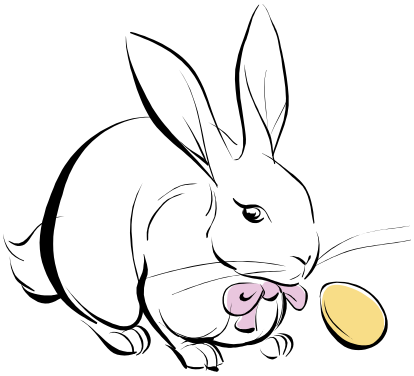

Ordinal Concentration Cards (continued)

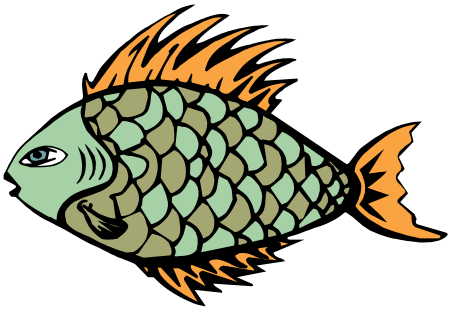	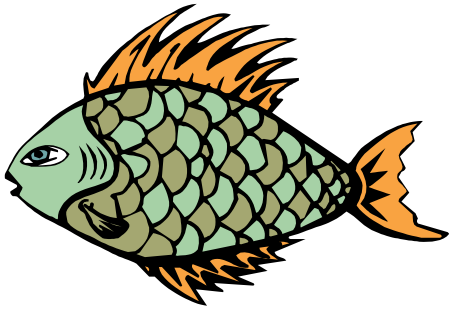
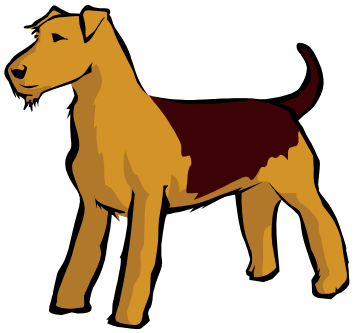	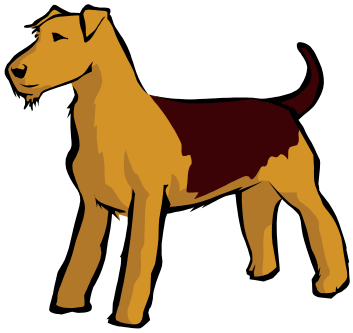
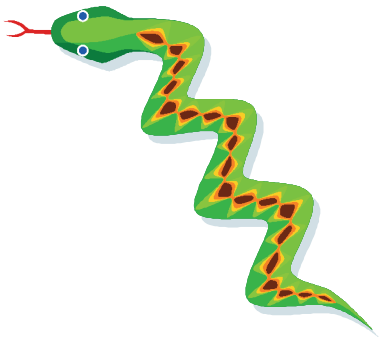	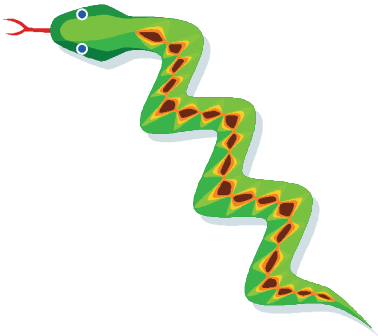

BLM 2.N.4.1

Number of the Day

Write the number in words _____

Show the number using:

Pictures	Tallies
Ten frames	Base-10 blocks
Money (in two different ways)	
Number sentences	

BLM 2.N.4.2

I Can—Number of the Day

Name:				
Represent and describe numbers to 100, concretely, pictorially, and symbolically.				
	September	**November**	**March**	**June**
I can				
I can				
I can				
I can				

Race to Twenty

Race to Thirty

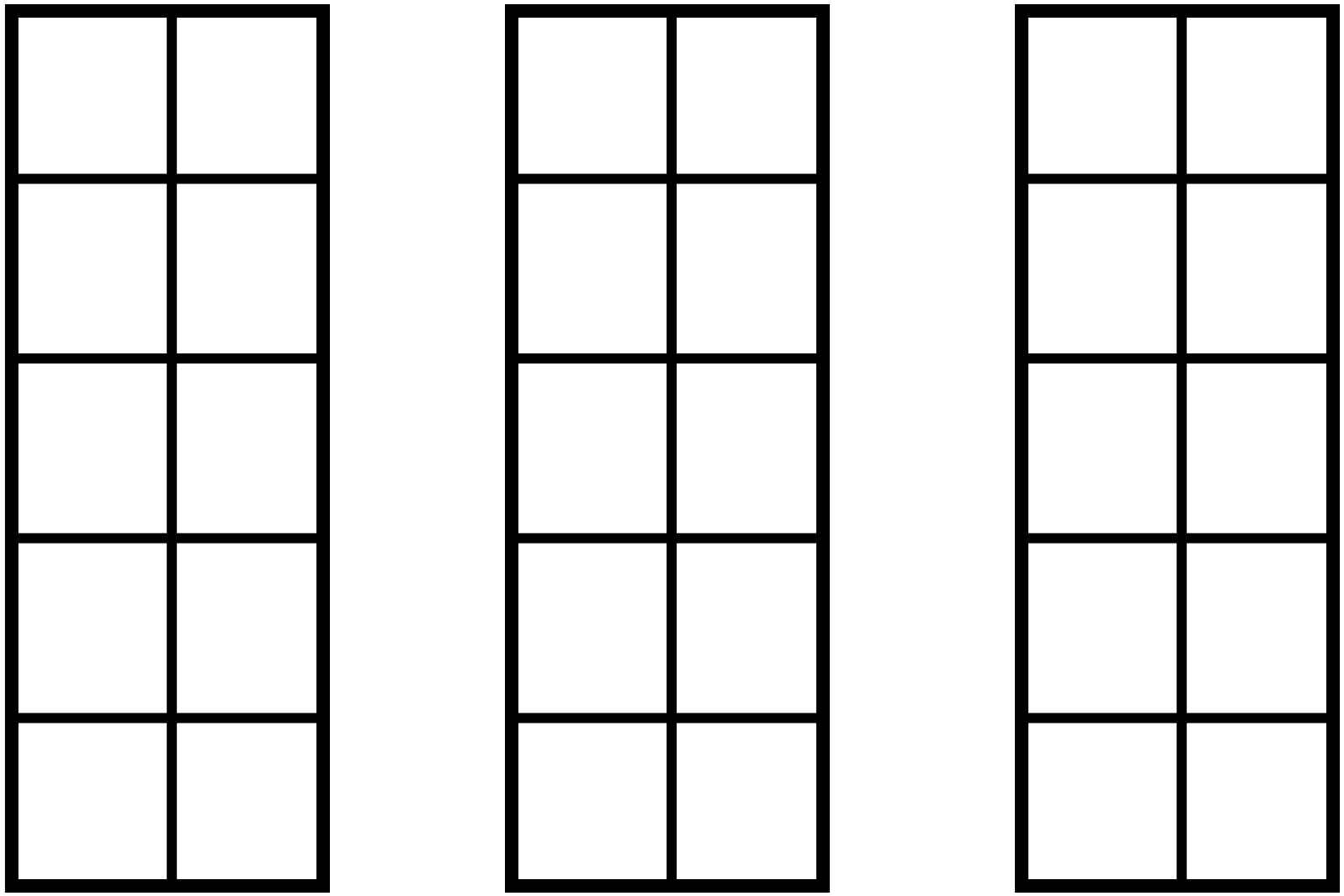

BLM 2.N.4.5

Race to Forty

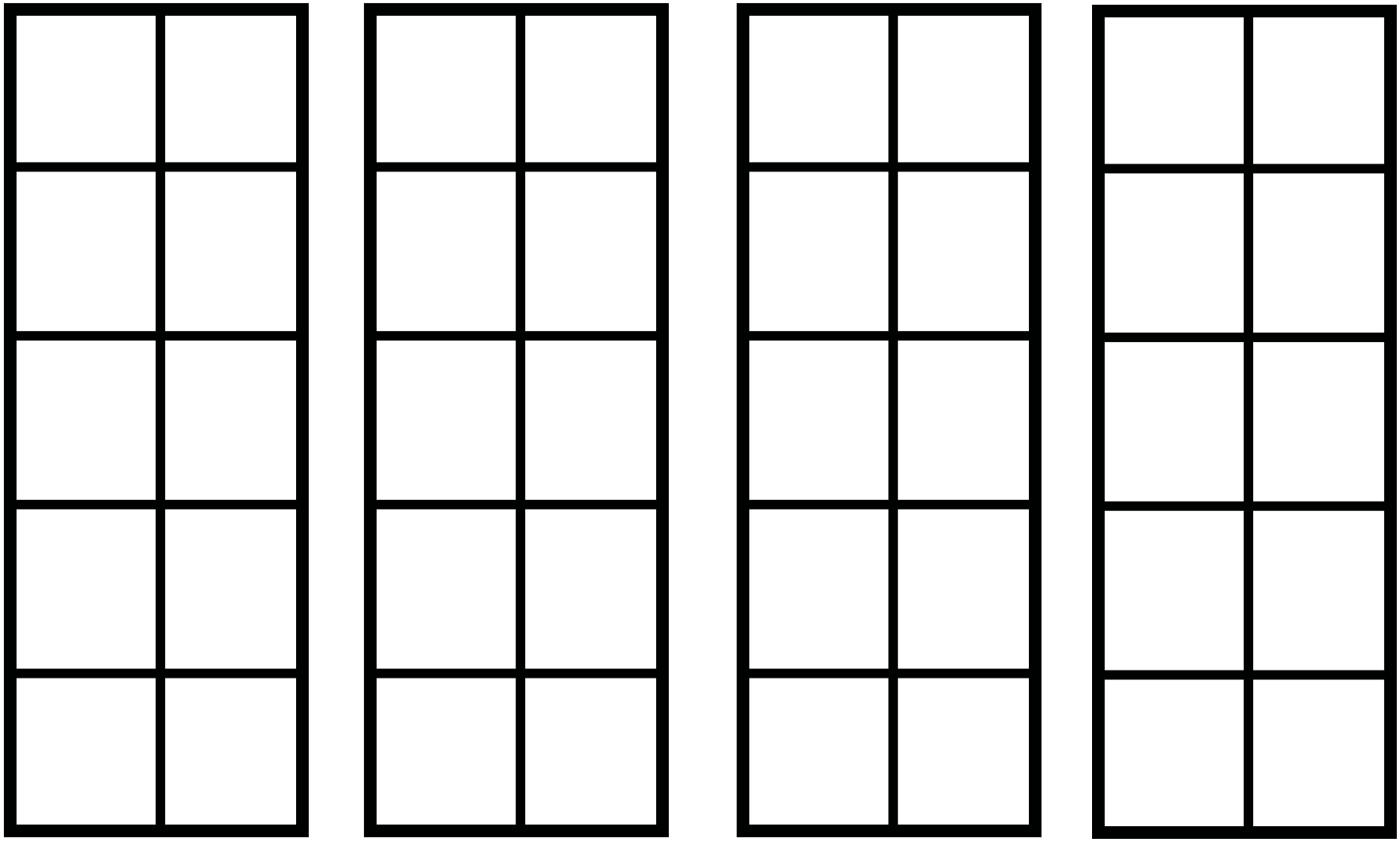

BLM 2.N.4.6

Race to Fifty

How Many More?

Materials:

Game grid for each student
Game markers or chips for each student
Two sets of Number cards (0 to the target number)

Directions:

A target number is chosen (20, 30, 40 or 50). Each student writes numbers between 0 and the target number on their grid. Numbers can be written twice.

The leader draws a number card and calls it out. Students cover the compatible number on their game grid. The first student to cover four numbers in a row wins that game.

Note: Provide supports such as ten frames, counters, or base-10 materials for students.

How Many More? (continued)

How Many More? (continued)

1	2	3	4	5	6	7	8	9	10
11	12	13	14	15	16	17	18	19	20
21	22	23	24	25	26	27	28	29	30
31	32	33	34	35	36	37	38	39	40
41	42	43	44	45	46	47	48	49	50

BLM 2.N.4.7

How Many More? (continued)

1	2	3	4	5	6	7	8	9	10
11	12	13	14	15	16	17	18	19	20
21	22	23	24	25	26	27	28	29	30
31	32	33	34	35	36	37	38	39	40
41	42	43	44	45	46	47	48	49	50

BLM 2.N.4.8

Ten Frames

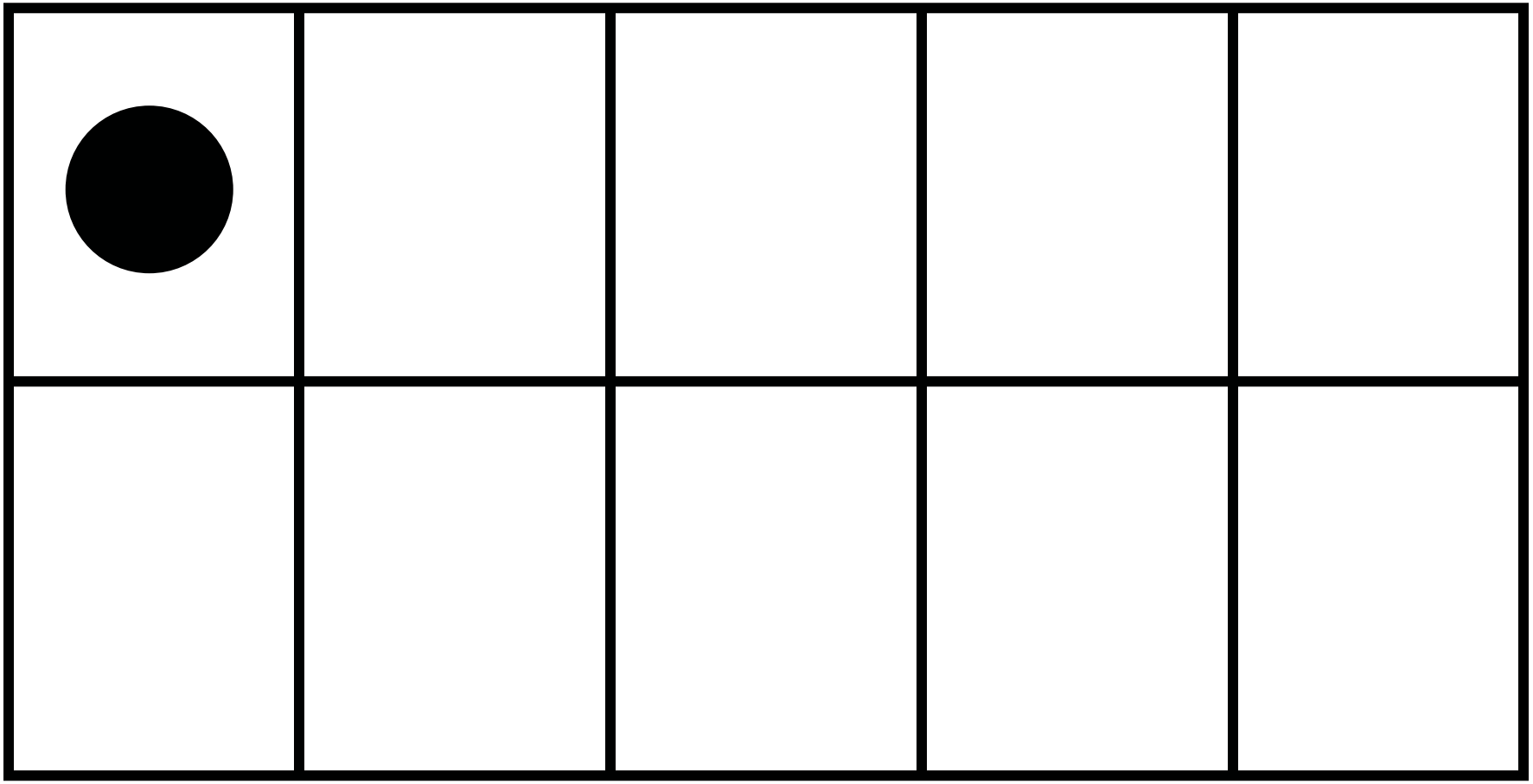

BLM 2.N.4.8

Ten Frames (continued)

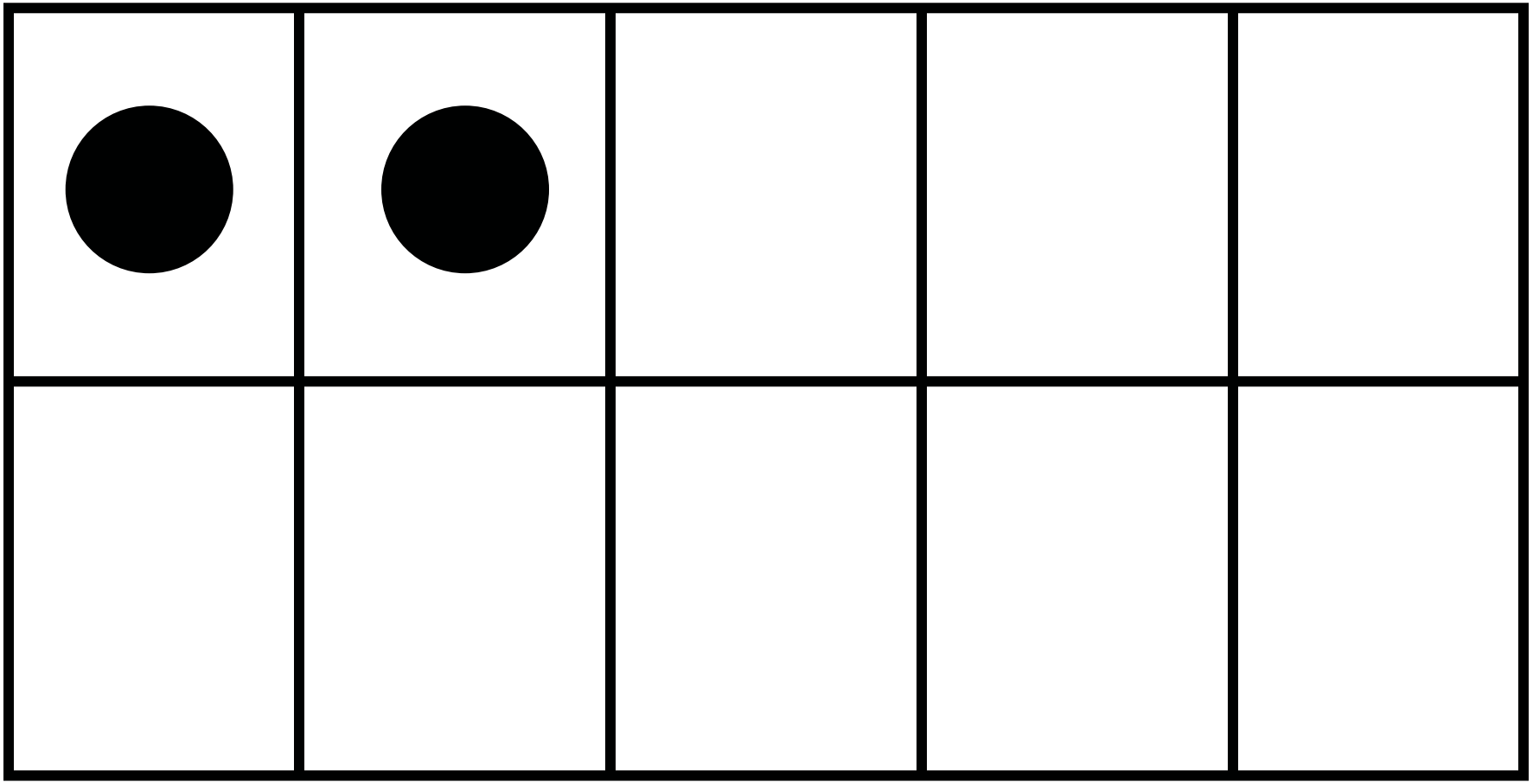

BLM 2.N.4.8

Ten Frames (continued)

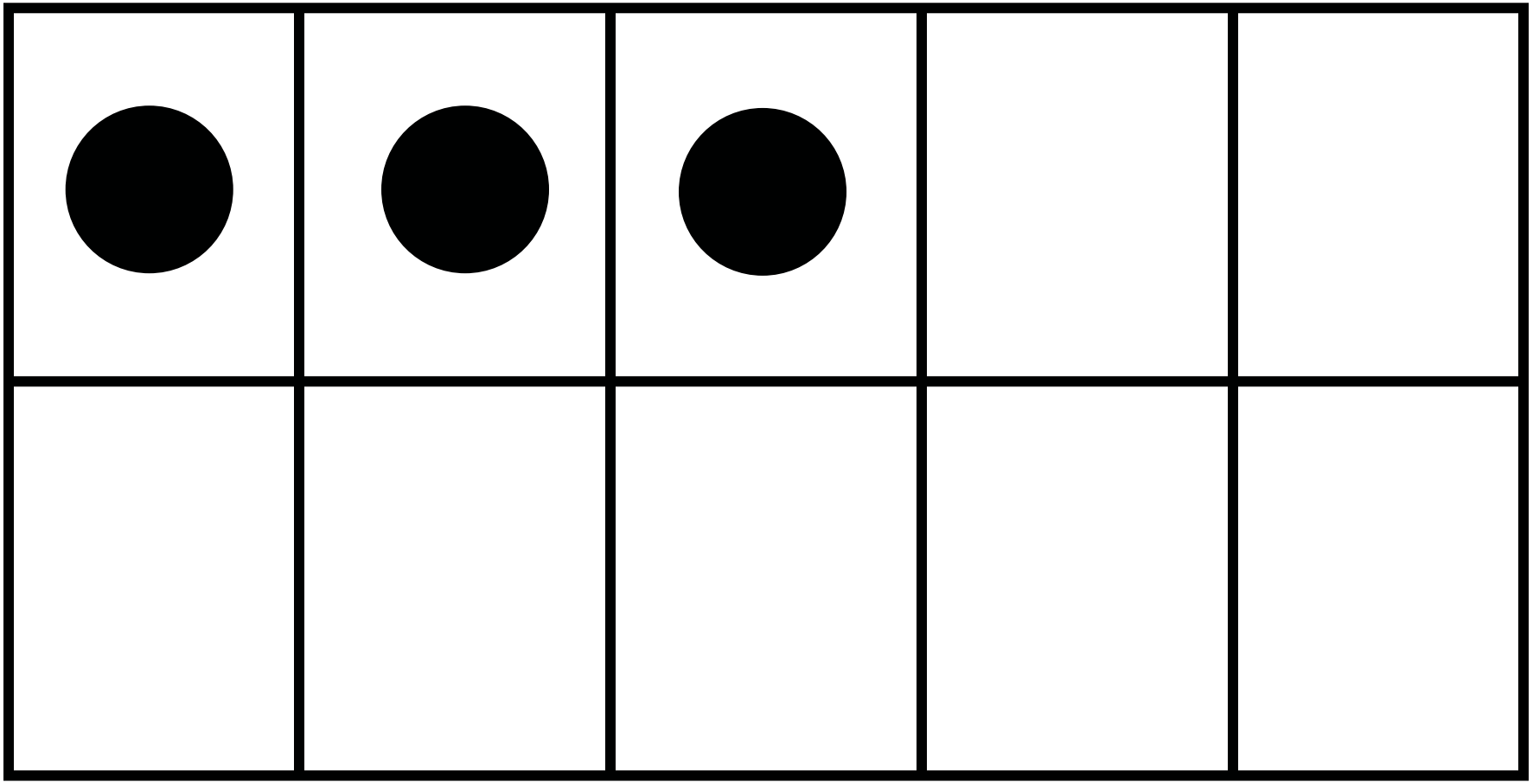

BLM 2.N.4.8

Ten Frames (continued)

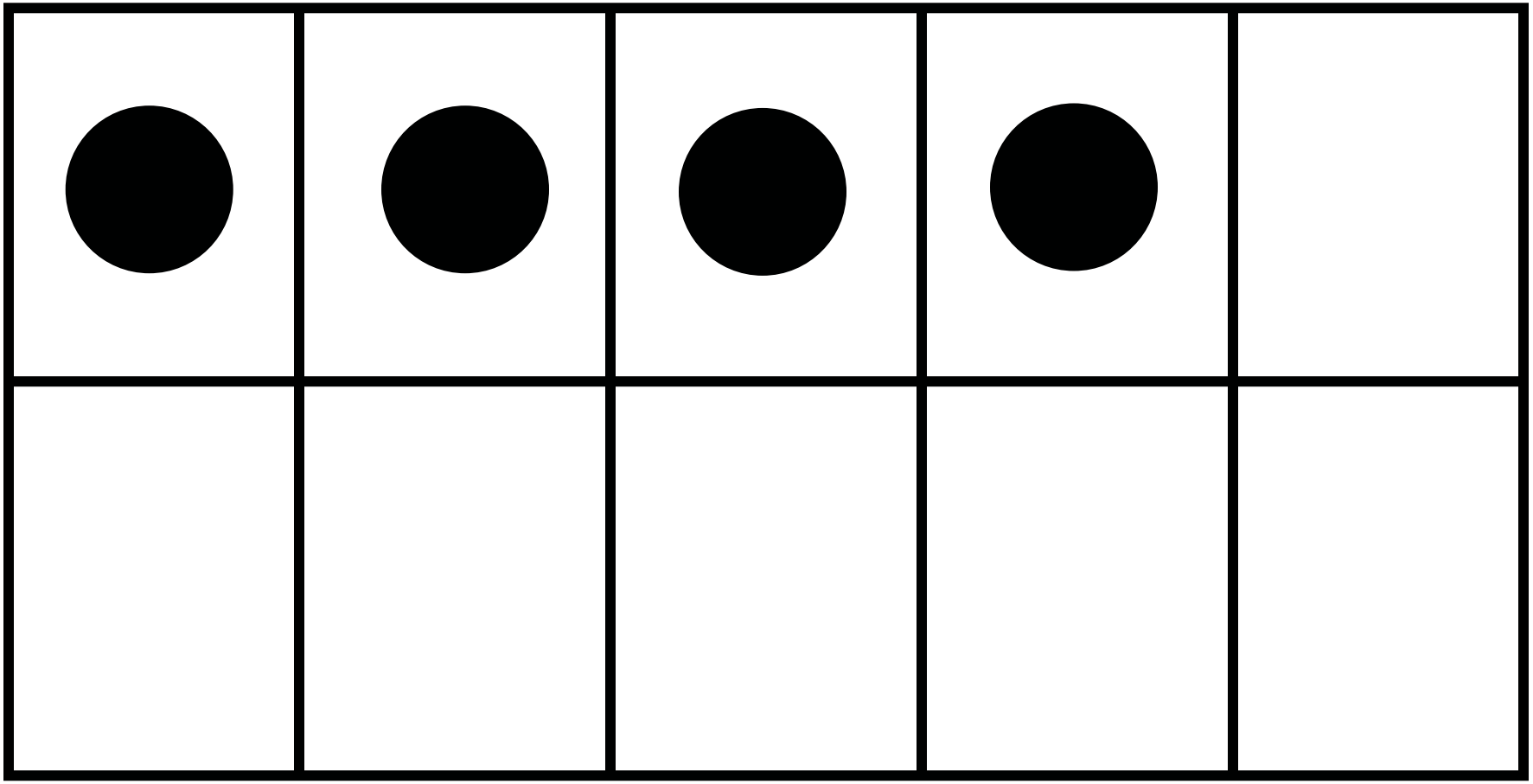

BLM 2.N.4.8

Ten Frames (continued)

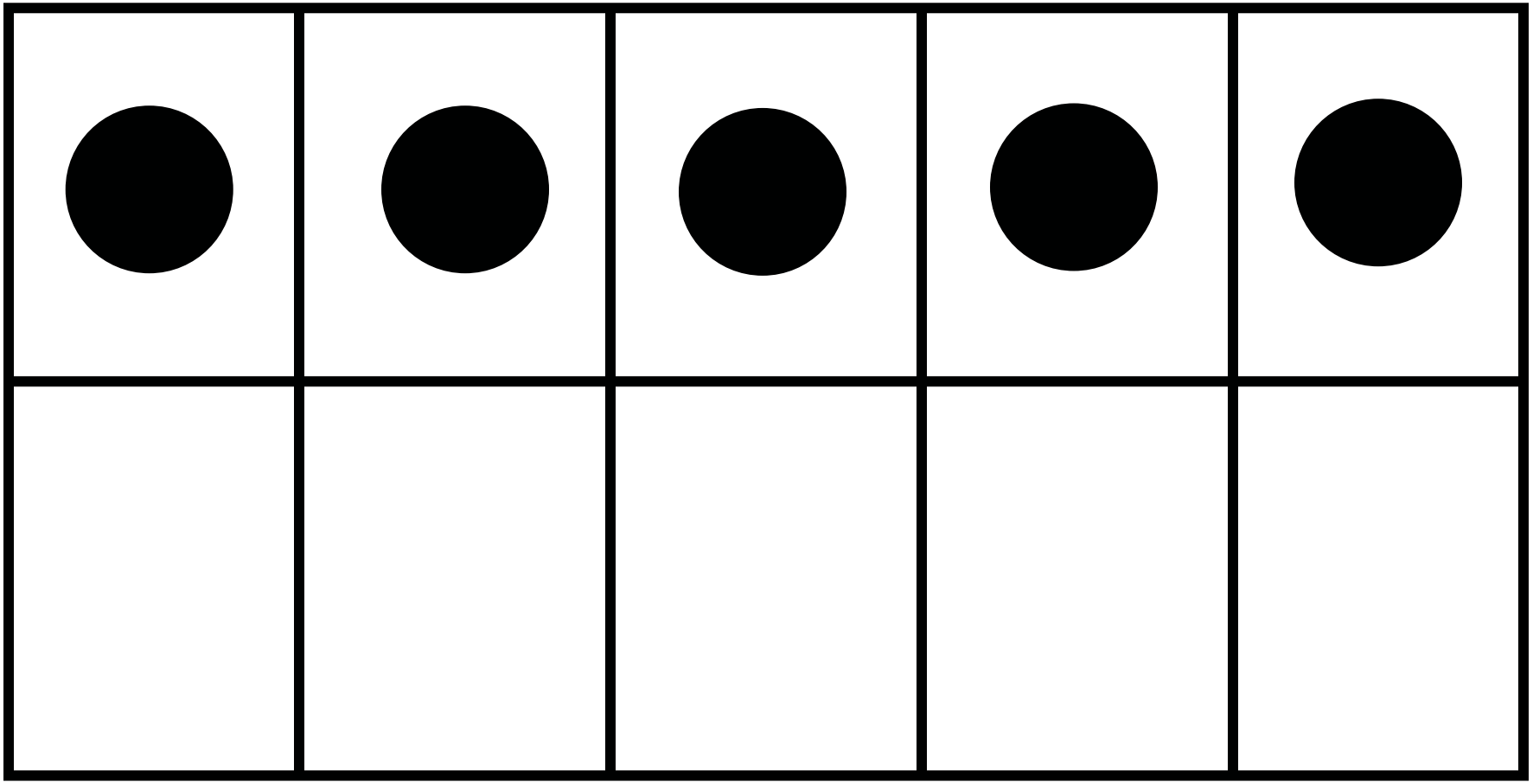

BLM 2.N.4.8

Ten Frames (continued)

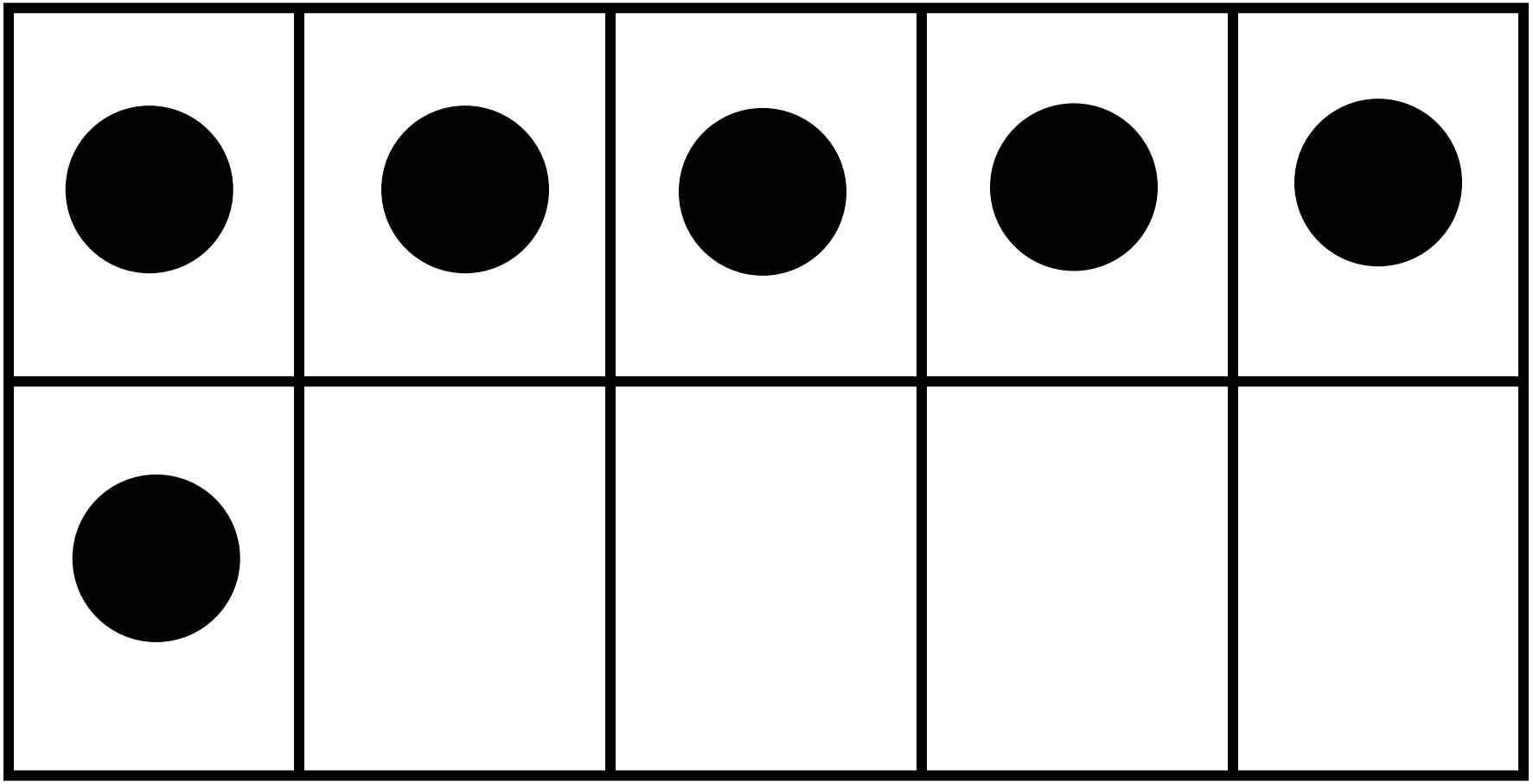

BLM 2.N.4.8

Ten Frames (continued)

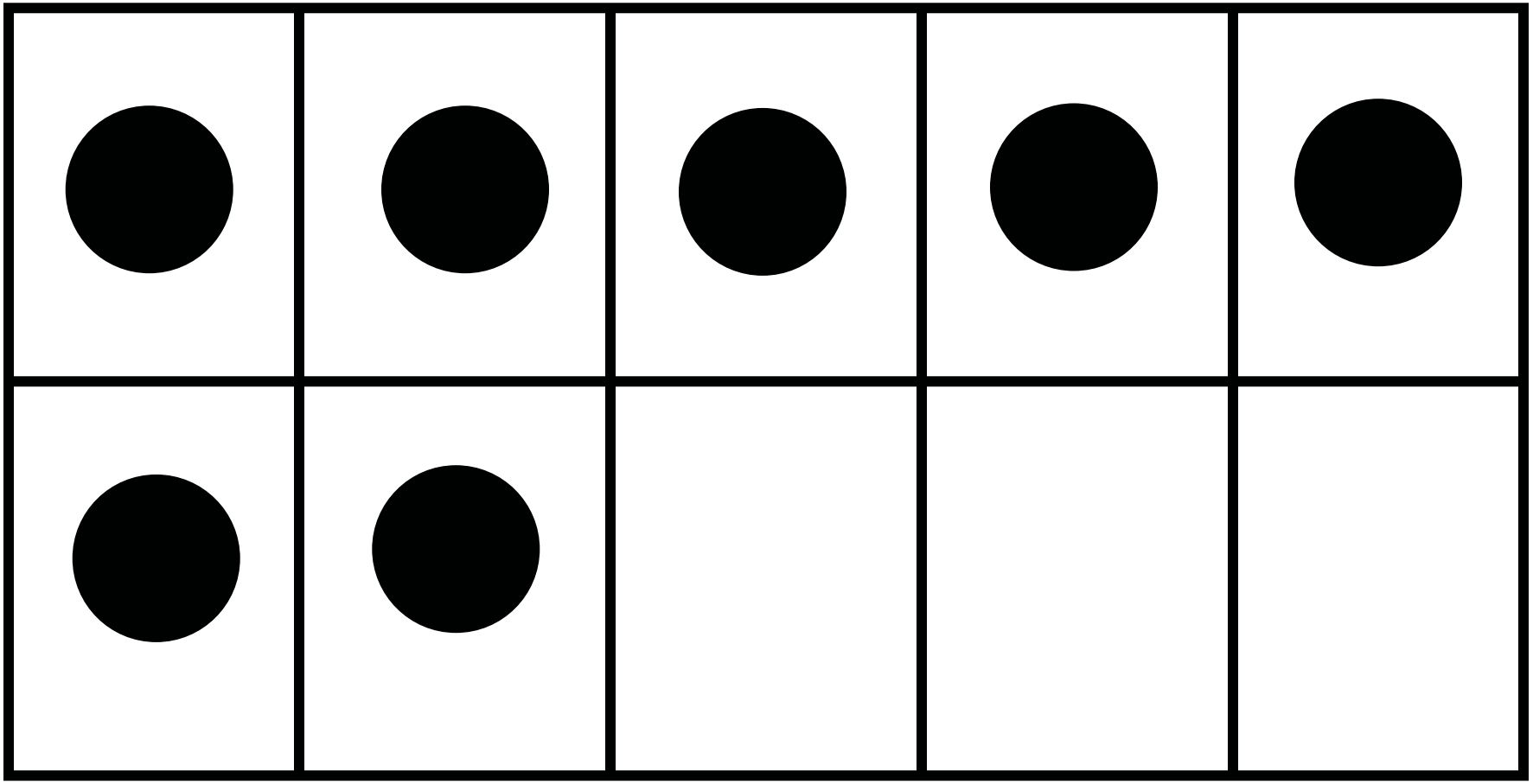

BLM 2.N.4.8

Ten Frames (continued)

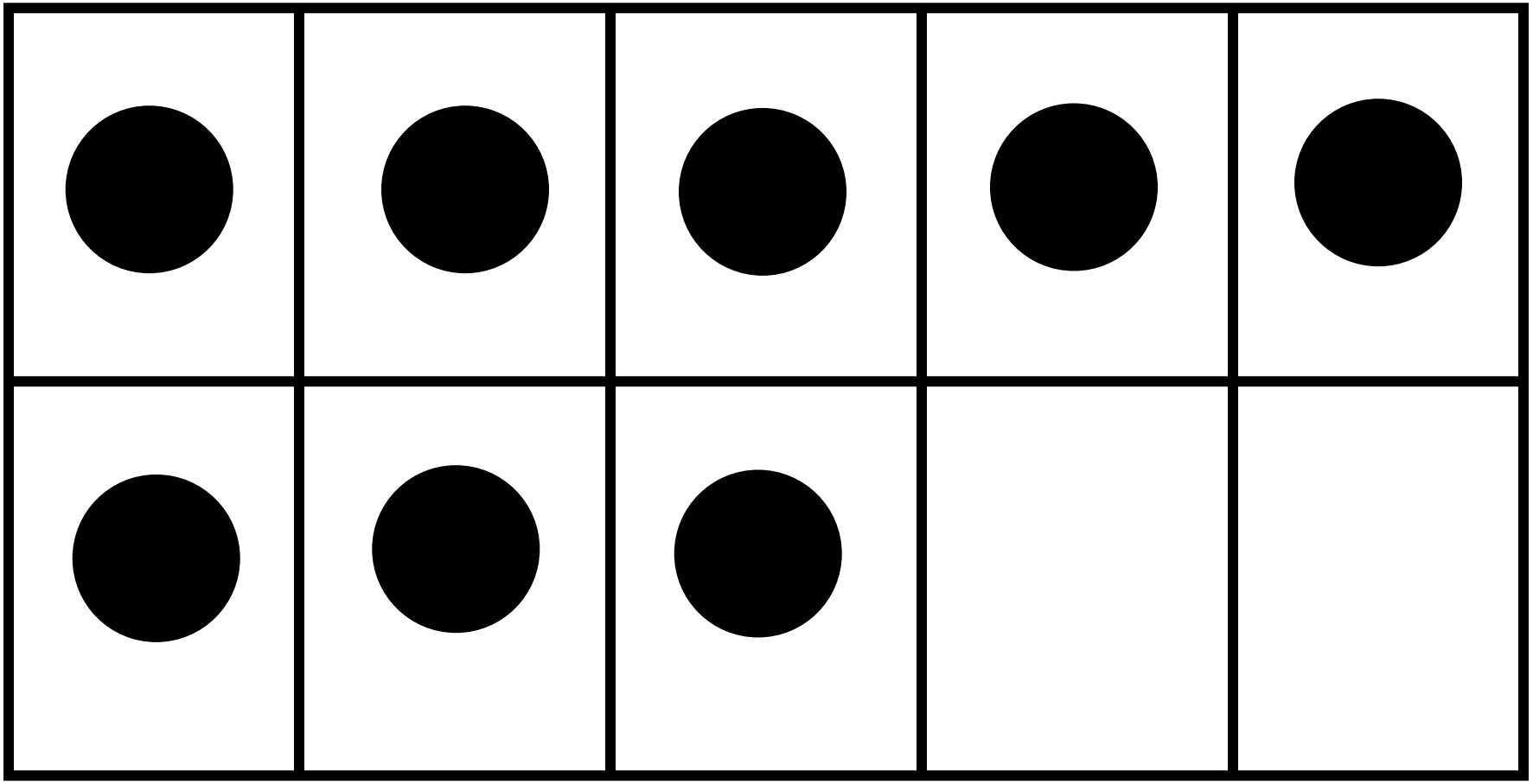

BLM 2.N.4.8

Ten Frames (continued)

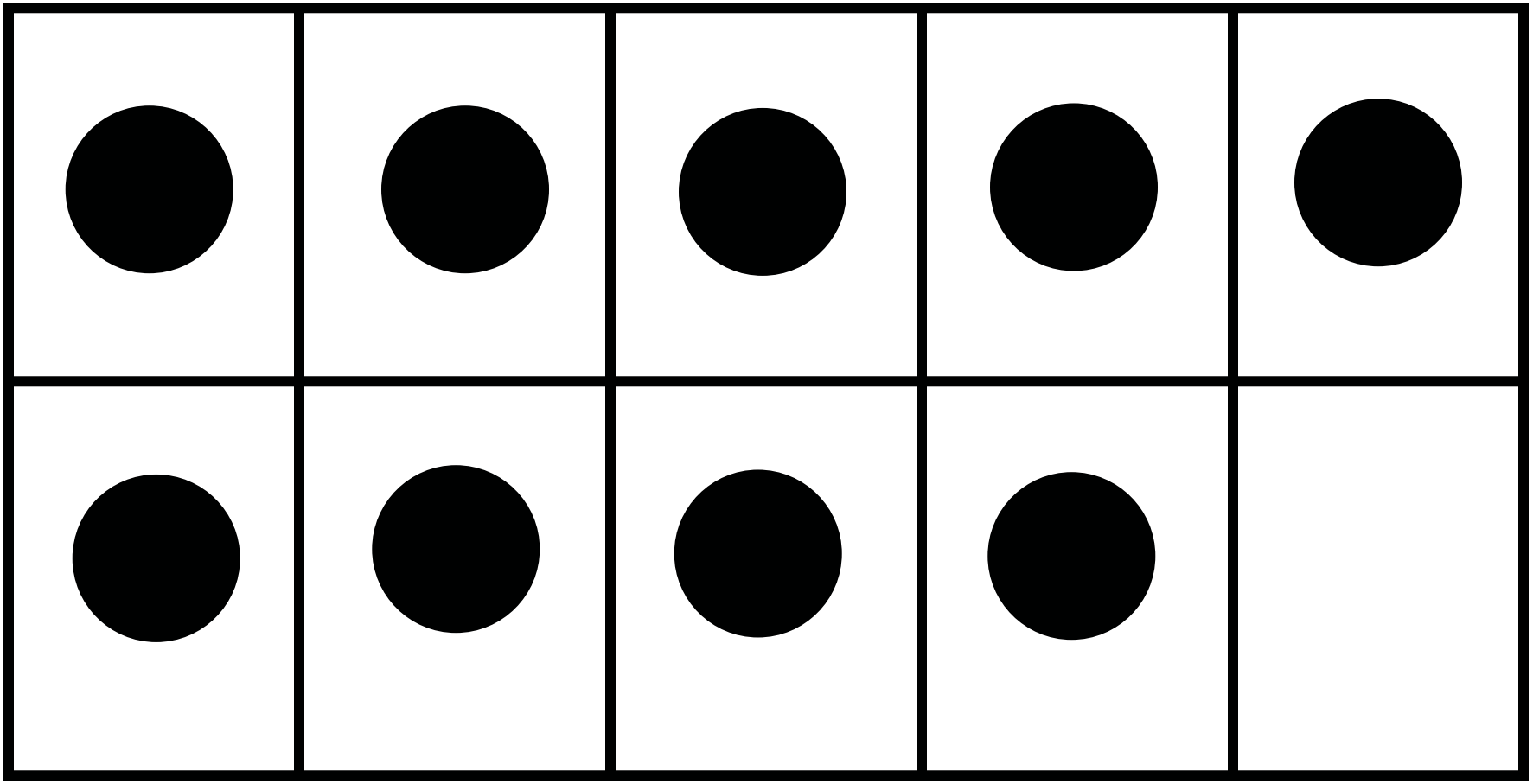

BLM 2.N.4.8

Ten Frames (continued)

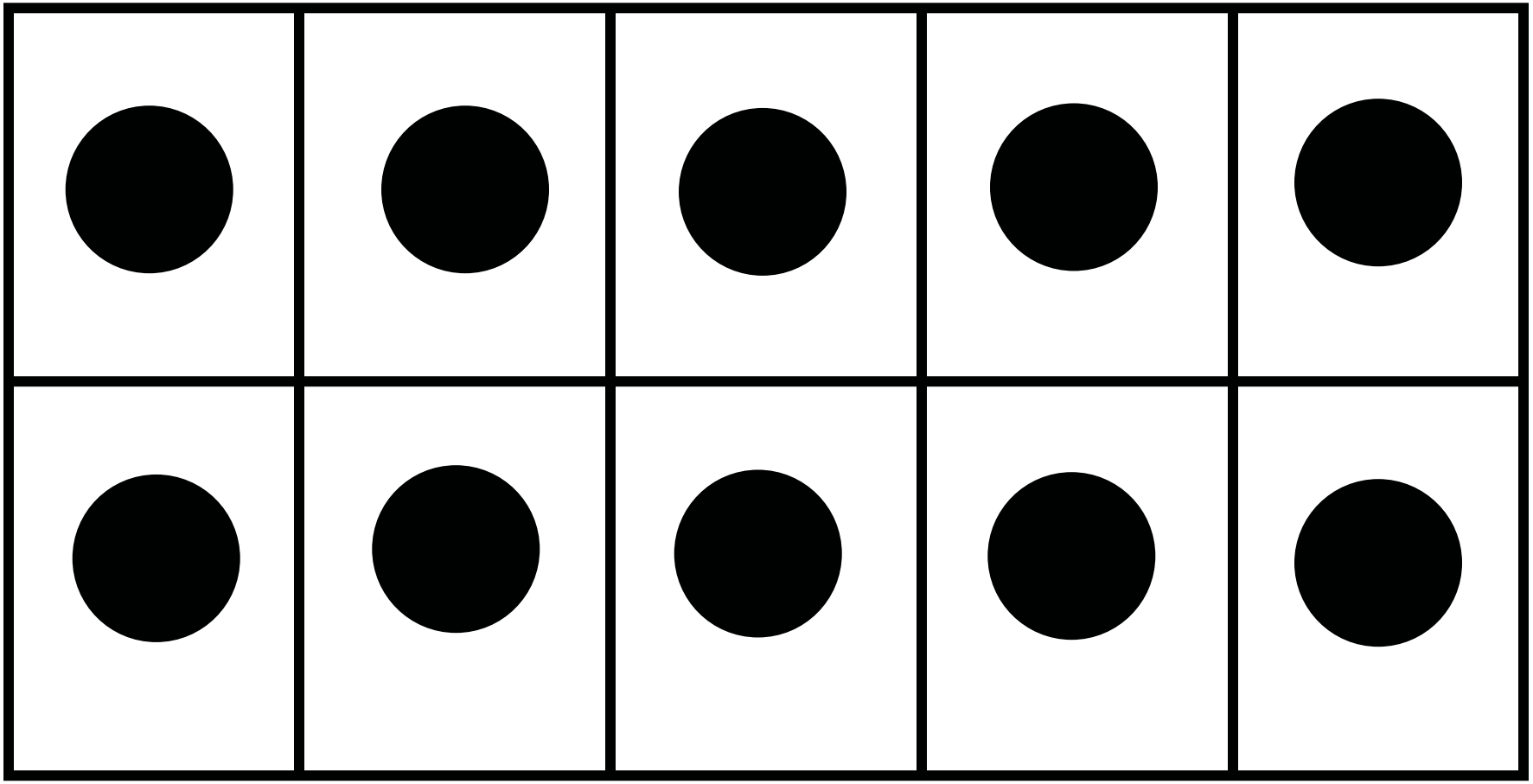

Ordering Numbers Checklist and Numbers

Students	Order and Read Numbers 10 to 20	Order and Read Multiples of 10 to 100	Order and Read Numbers 32 to 42

BLM 2.N.5.1

Ordering Numbers Checklist and Numbers (continued)

1	2
3	4

Ordering Numbers Checklist and Numbers (continued)

5	6
7	8

Ordering Numbers Checklist and Numbers (continued)

9	10
11	12

Ordering Numbers Checklist and Numbers (continued)

13	14
15	16

BLM 2.N.5.1

Ordering Numbers Checklist and Numbers (continued)

17	18
19	20

Ordering Numbers Checklist and Numbers (continued)

21	22
23	24

Ordering Numbers Checklist and Numbers (continued)

25	26
27	28

Ordering Numbers Checklist and Numbers (continued)

29	30
31	32

Ordering Numbers Checklist and Numbers (continued)

33	34
35	36

Ordering Numbers Checklist and Numbers (continued)

37	38
39	40

Ordering Numbers Checklist and Numbers (continued)

41	42
43	44

Ordering Numbers Checklist and Numbers (continued)

45	46
47	48

Ordering Numbers Checklist and Numbers (continued)

49	50
51	52

Ordering Numbers Checklist and Numbers (continued)

53	54
55	56

Ordering Numbers Checklist and Numbers (continued)

57	58
59	60

Ordering Numbers Checklist and Numbers (continued)

61	62
63	64

Ordering Numbers Checklist and Numbers (continued)

65	66
67	68

Ordering Numbers Checklist and Numbers (continued)

69	70
71	72

Ordering Numbers Checklist and Numbers (continued)

73	74
75	76

Ordering Numbers Checklist and Numbers (continued)

77	78
79	80

Ordering Numbers Checklist and Numbers (continued)

81	82
83	84

Ordering Numbers Checklist and Numbers (continued)

85	86
87	88

Ordering Numbers Checklist and Numbers (continued)

89	90
91	92

Ordering Numbers Checklist and Numbers (continued)

93	94
95	96

Ordering Numbers Checklist and Numbers (continued)

97	98
99	0

Ordering Numbers Checklist and Numbers (continued)

100	

BLM 2.N.5.2

Hundred Chart

1	2	3	4	5	6	7	8	9	10
11	12	13	14	15	16	17	18	19	20
21	22	23	24	25	26	27	28	29	30
31	32	33	34	35	36	37	38	39	40
41	42	43	44	45	46	47	48	49	50
51	52	53	54	55	56	57	58	59	60
61	62	63	64	65	66	67	68	69	70
71	72	73	74	75	76	77	78	79	80
81	82	83	84	85	86	87	88	89	90
91	92	93	94	95	96	97	98	99	100

Picture Estimation—Teddy Bears

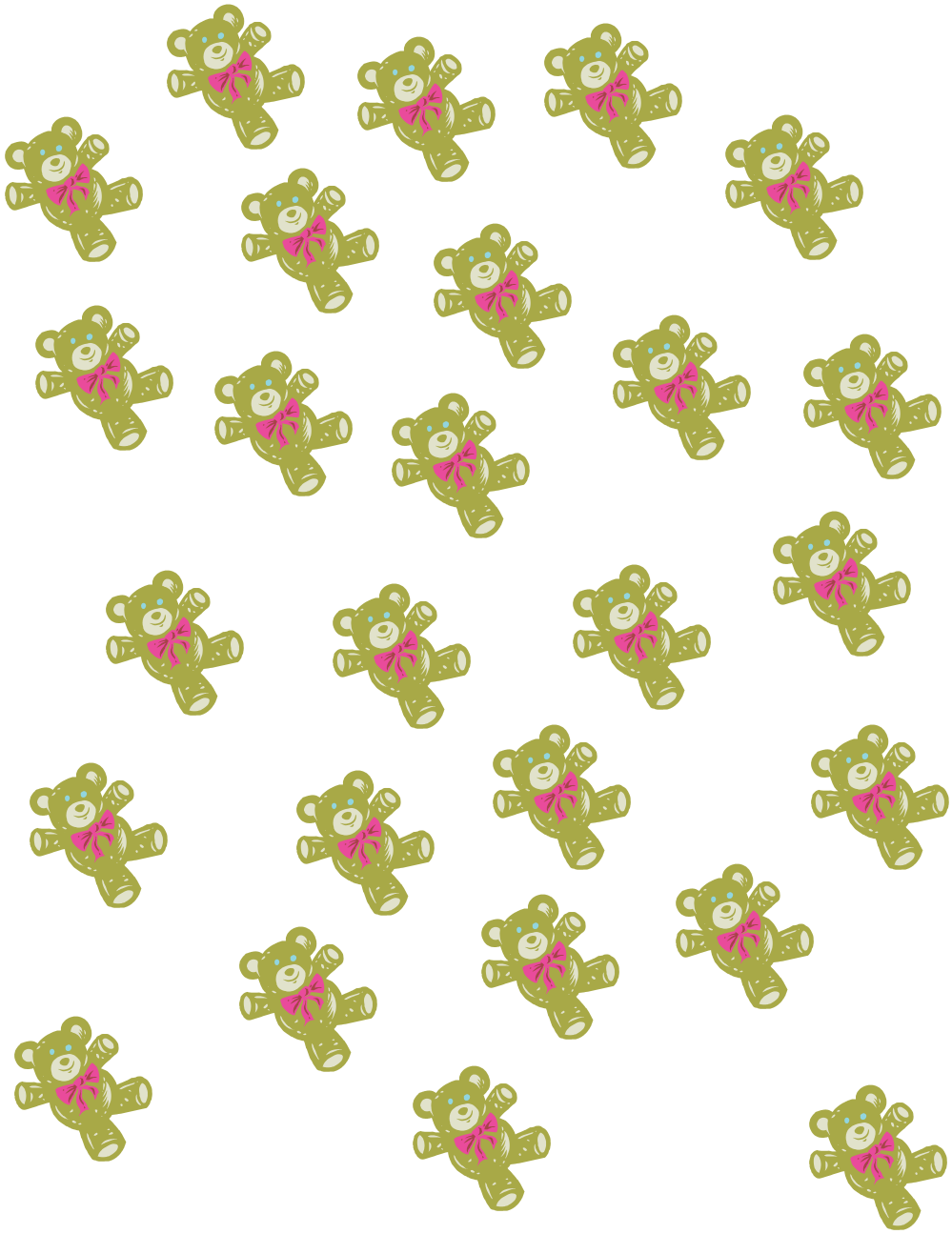

Picture Estimation—Butterflies

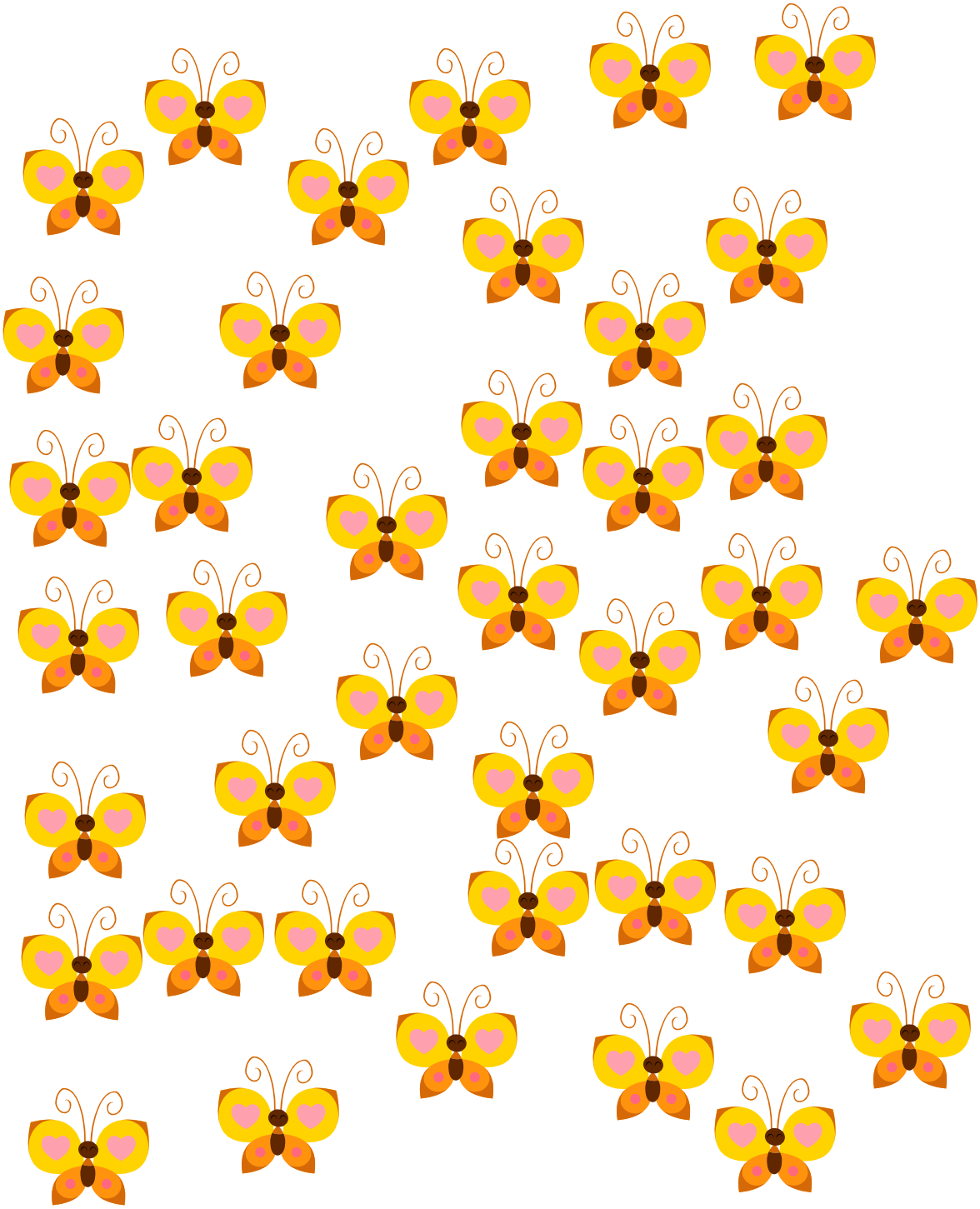

Picture Estimation—Dinosaurs

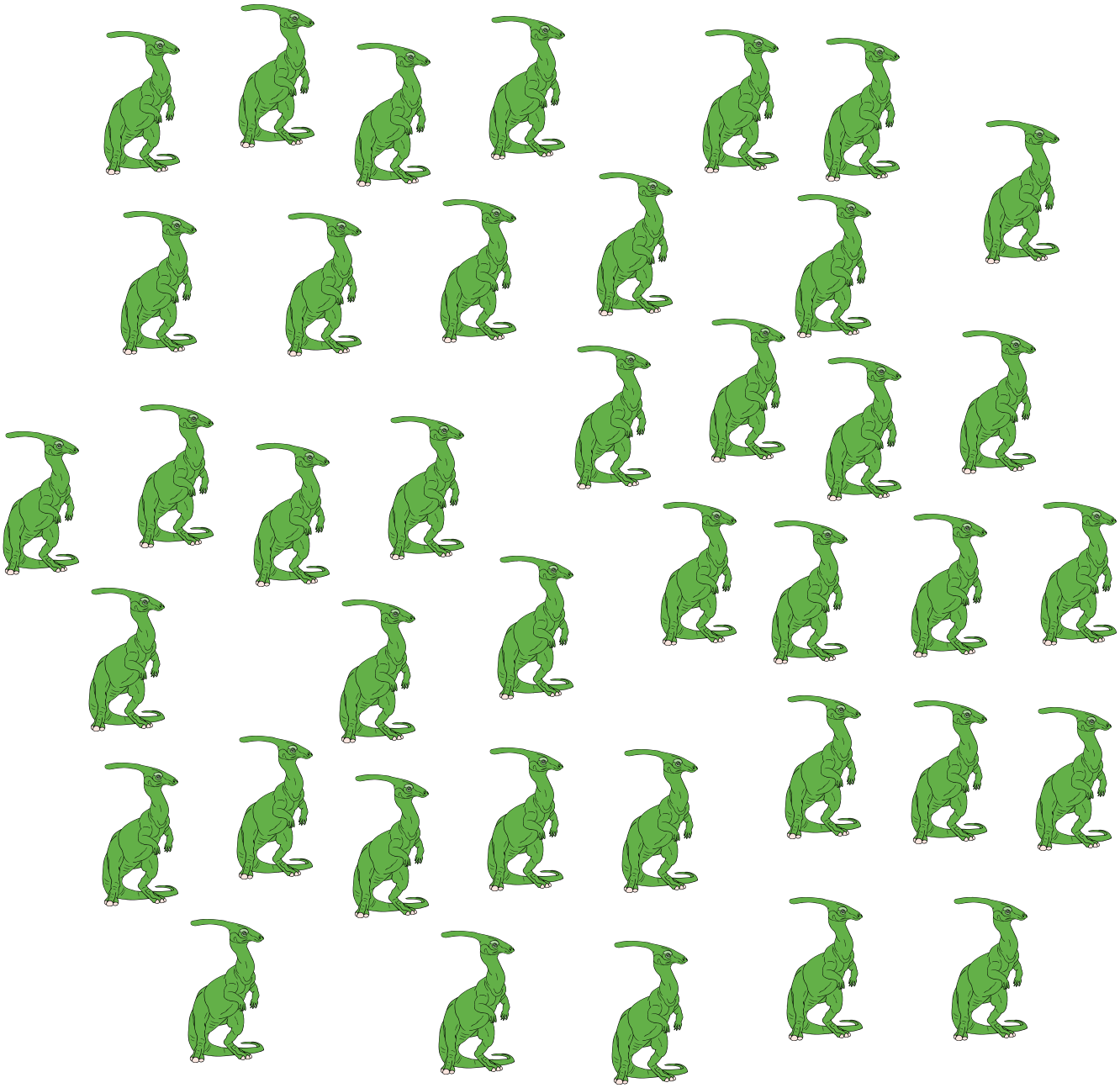

Picture Estimation—Robots

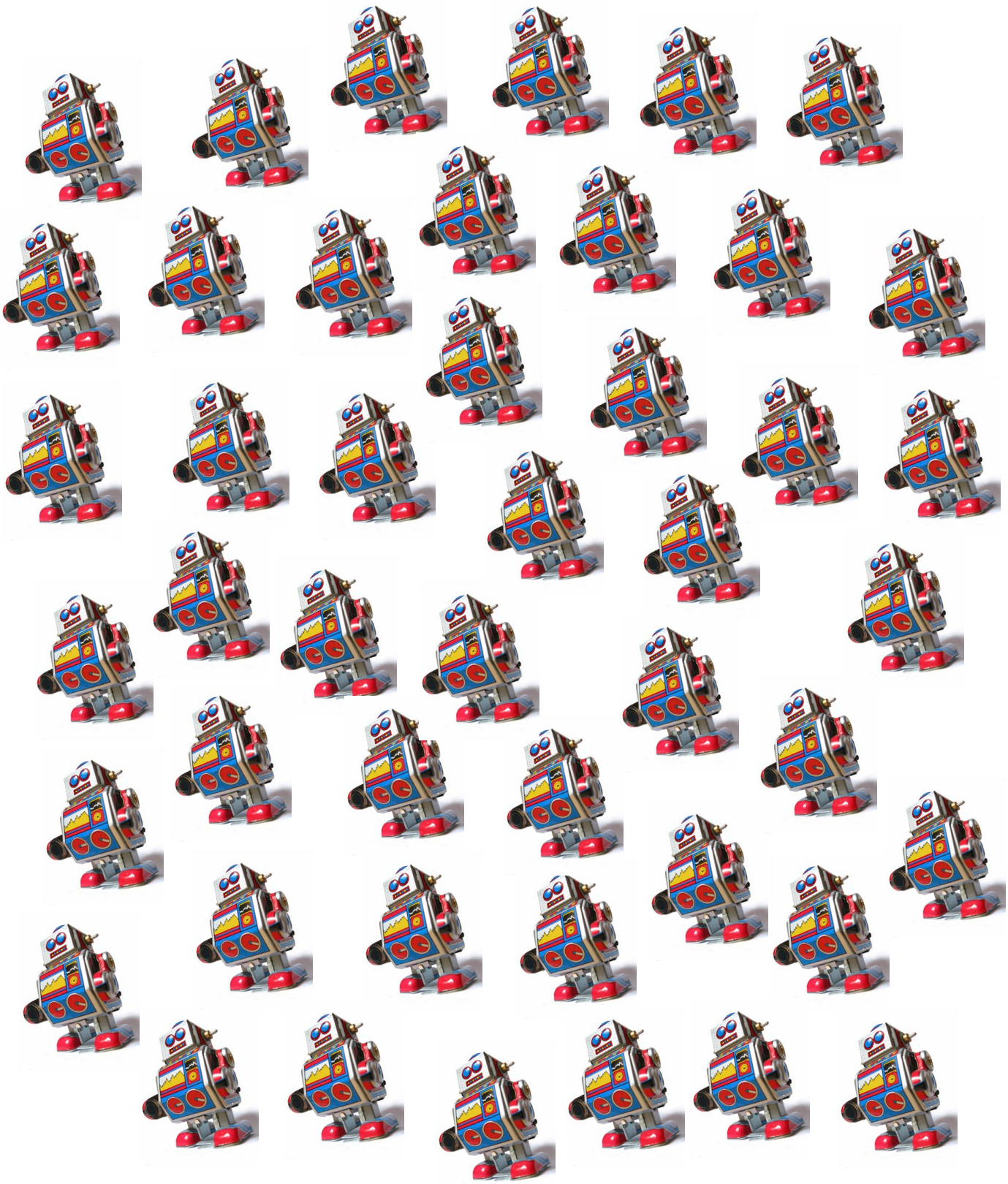

BLM 2.N.6.5

Estimation Handfuls

Name: _____

Take a handful of one of the objects, estimate, and then count the objects.
Record if your estimate was too small, just right, or too large.
Do this two more times with other objects.
Make a goal about how you can get better with estimating.

Object	Estimate	Actual	My Estimate Was Too Small, Just Right, Too Large
My goal:			

BLM 2.N.9.1

Problem Strip 1

4 – 2 = 2

Problem Strip 1 (continued)

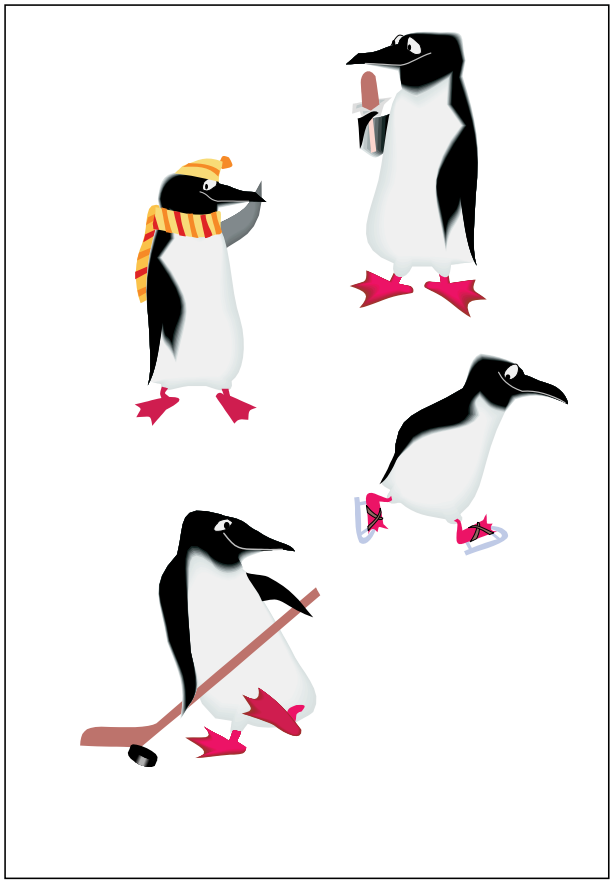

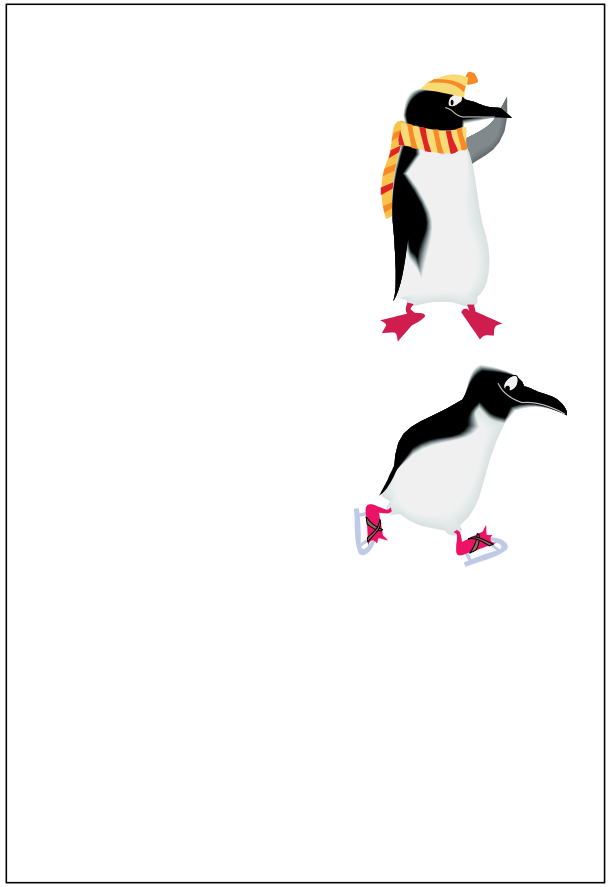

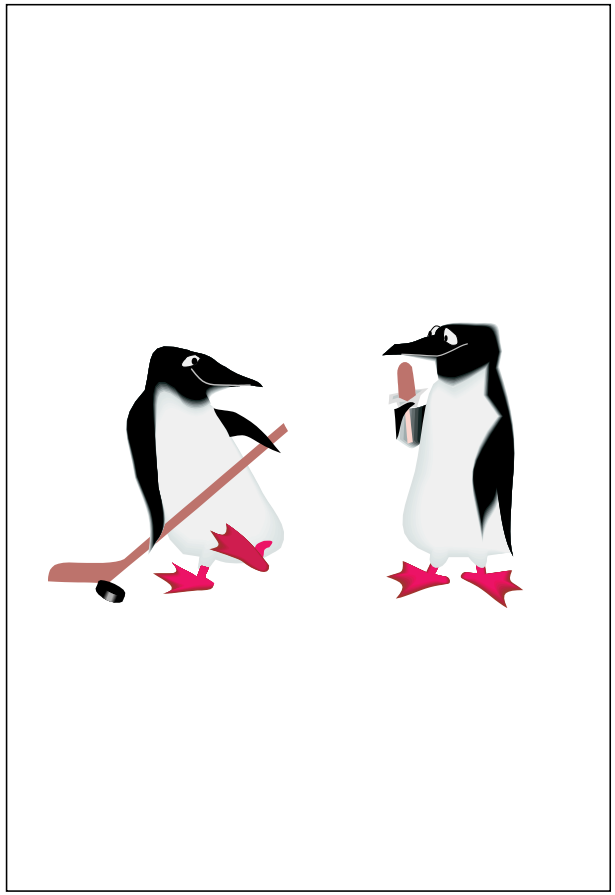

BLM 2.N.9.2

Problem Strip 2

8 – 5 = 3

Problem Strip 2 (continued)

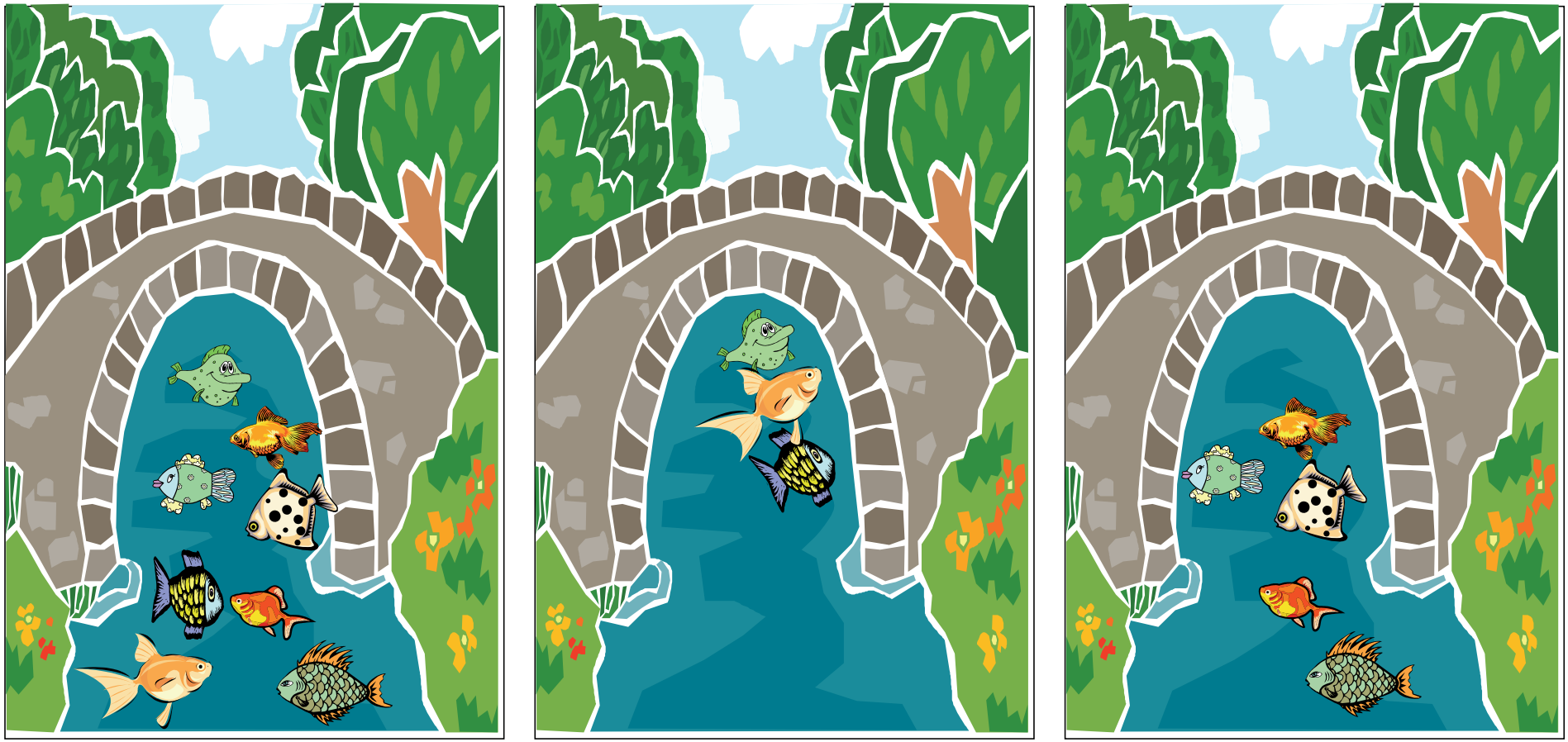

BLM 2.N.9.3

Problem Strip 3

5 – 2 = 3

Problem Strip 3 (continued)

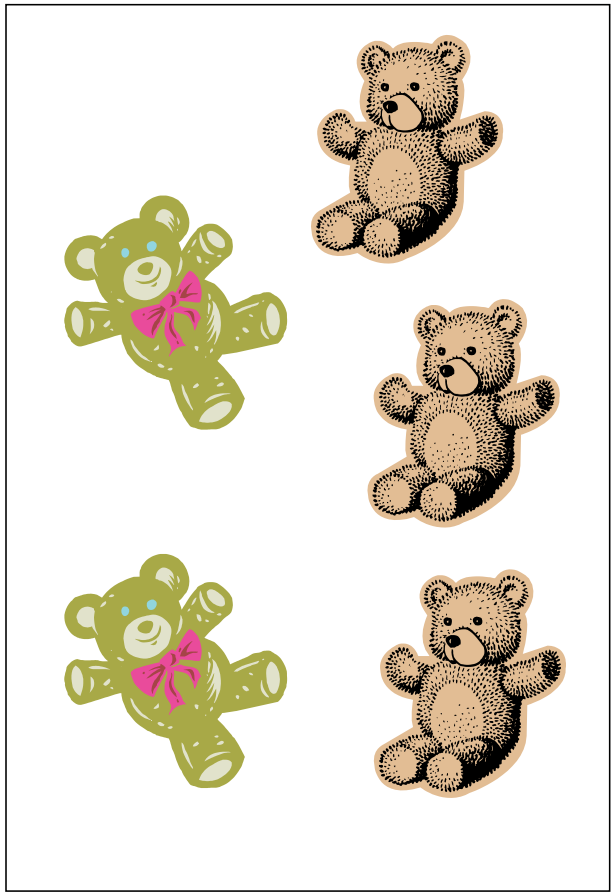

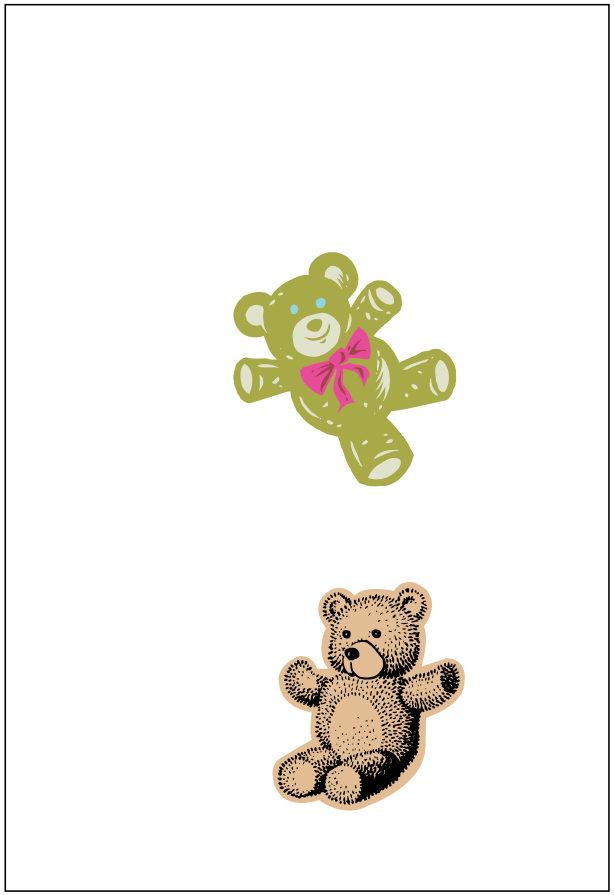

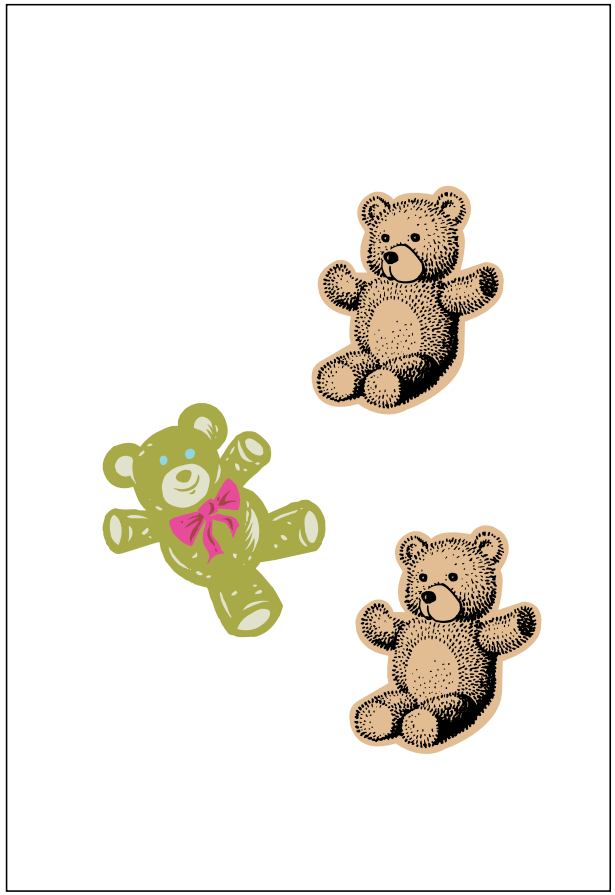

BLM 2.N.9.4

Dominoes

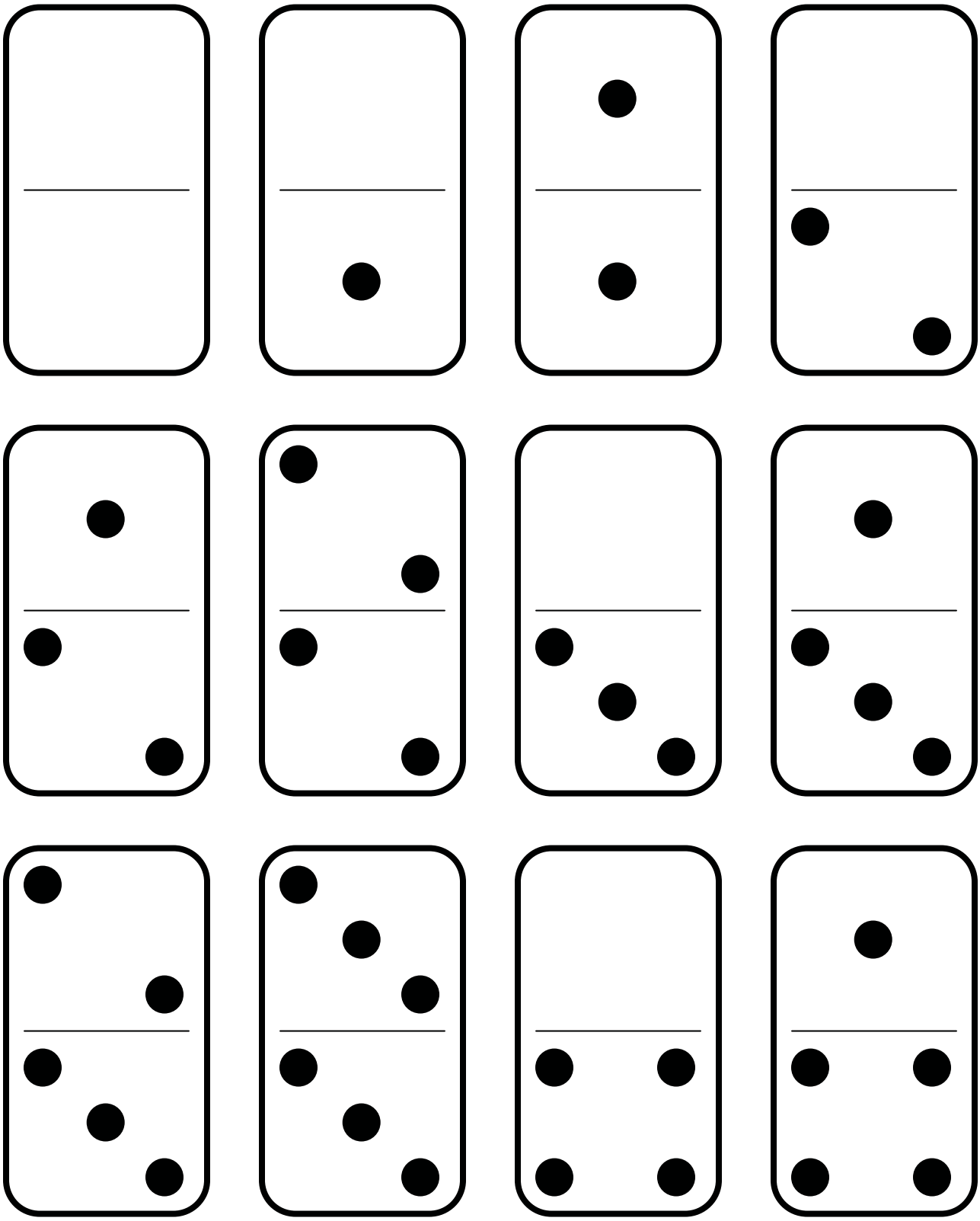

Dominoes (continued)

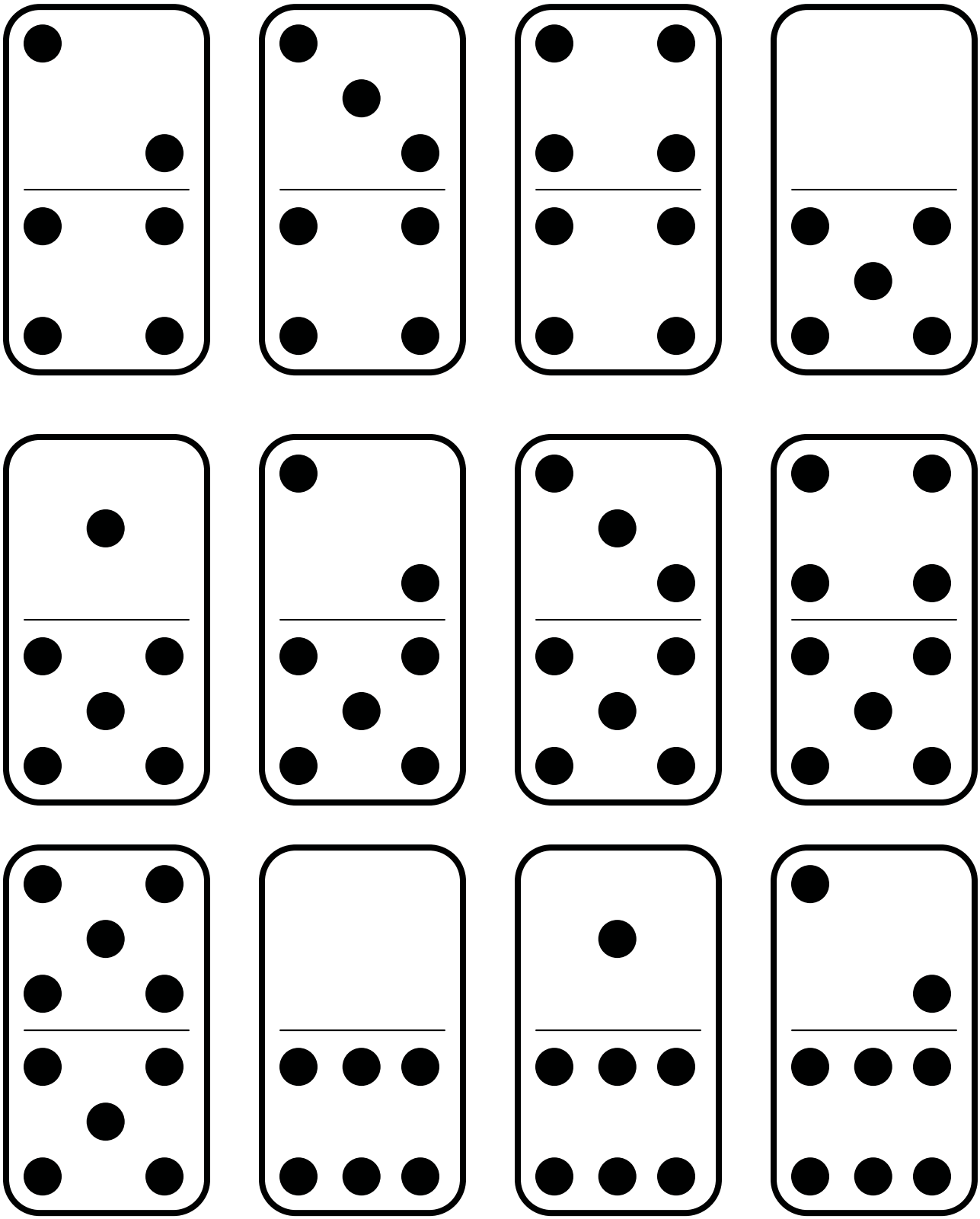

Dominoes (continued)

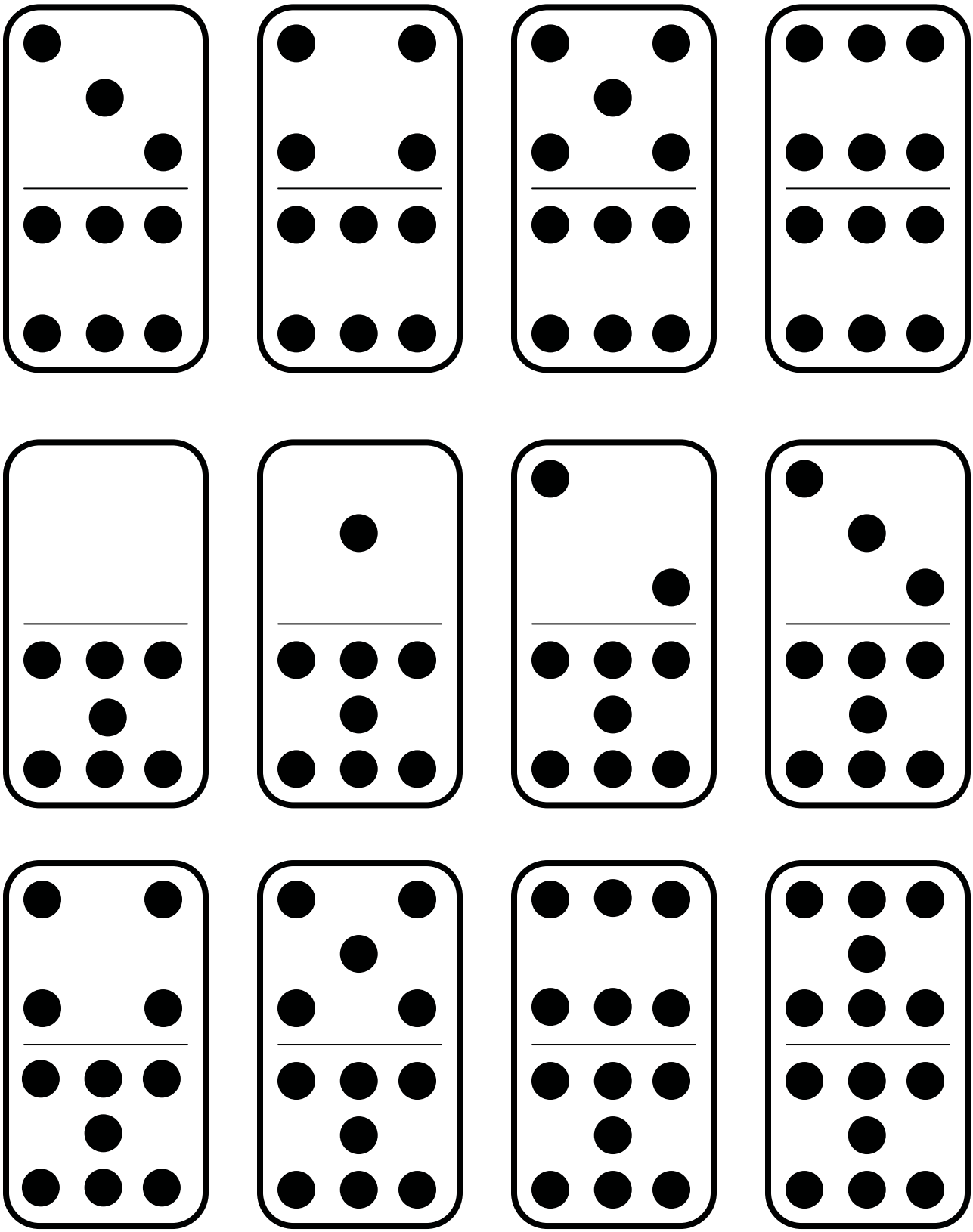

Dominoes (continued)

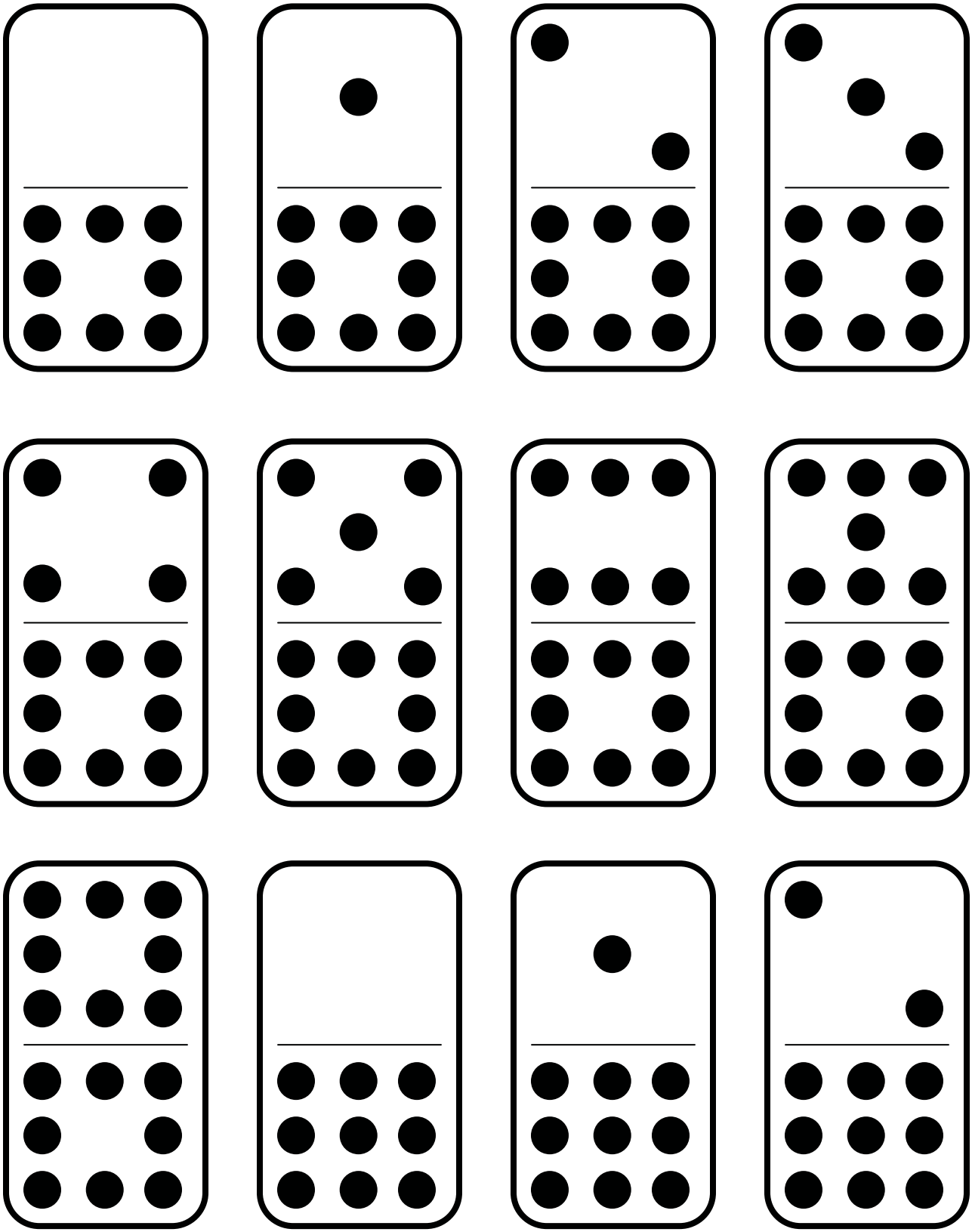

Dominoes (continued)

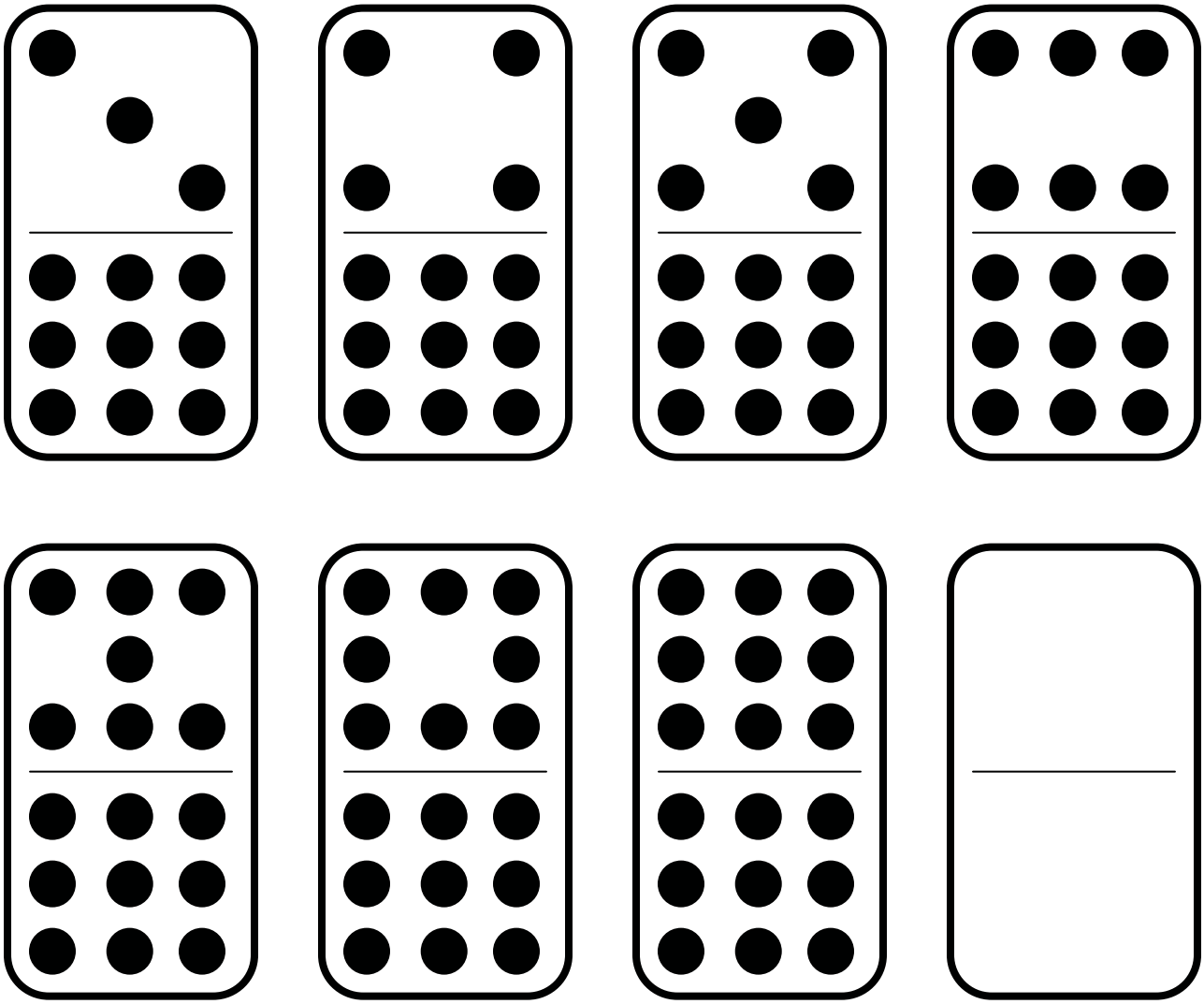

BLM 2.N.10.1

Strategy Checklist

Student	Doubles	Doubles ± 1	Doubles ± 2	Known Double	Make 10	Addition for Subtraction	Known Fact	Other

BLM 2.PR.1.1

Repeating Beads Question

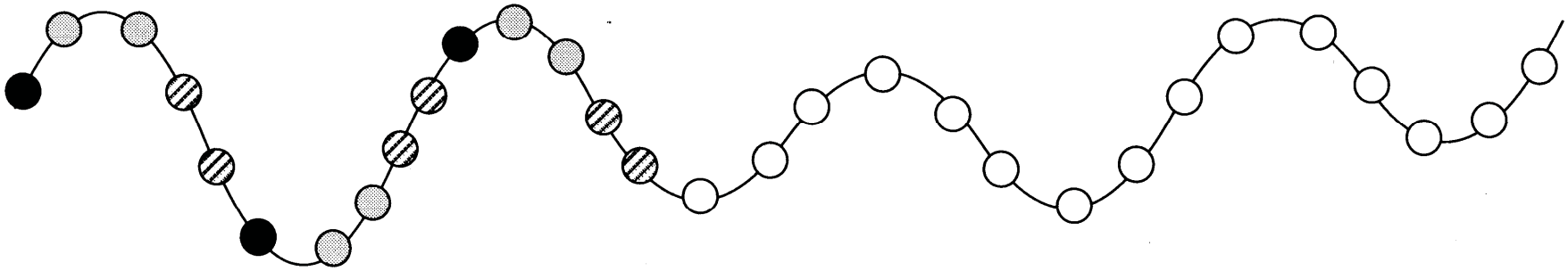

Journal Question

If this pattern continues, what will the 50th bead be? Explain or show your thinking.

_____

_____

_____

_____

BLM 2.PR.2.1

0 to 99 Chart

0	1	2	3	4	5	6	7	8	9
10	11	12	13	14	15	16	17	18	19
20	21	22	23	24	25	26	27	28	29
30	31	32	33	34	35	36	37	38	39
40	41	42	43	44	45	46	47	48	49
50	51	52	53	54	55	56	57	58	59
60	61	62	63	64	65	66	67	68	69
70	71	72	73	74	75	76	77	78	79
80	81	82	83	84	85	86	87	88	89
90	91	92	93	94	95	96	97	98	99

BLM 2.PR.2.2

Increasing Patterns

1. Identify and describe increasing patterns on the following chart.

2	4	6	8	10
12	14	16	18	20
22	24	26	28	30
32	34	36	38	40
42	44	46	48	50

2.

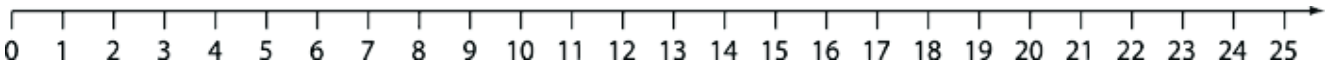

Use the number line to show an increasing pattern. Describe your pattern.

3.

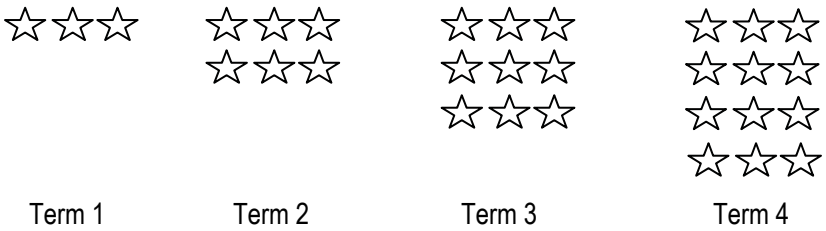

Explain how the pattern shown below grows. If this pattern continues, what would the next term look like?

BLM 2.PR.2.3

Presto Change-o!

Letters	**Sounds**
Actions	**Shapes**
Colours	**Size**
Numbers	**People**

Presto Change-o! (continued)

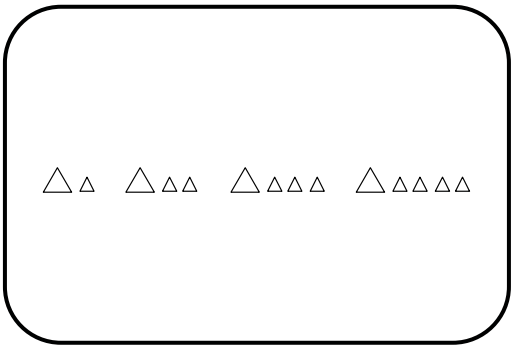

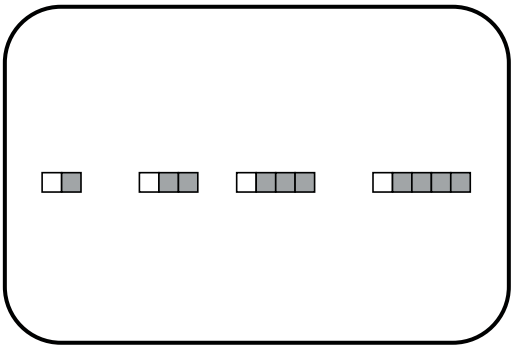

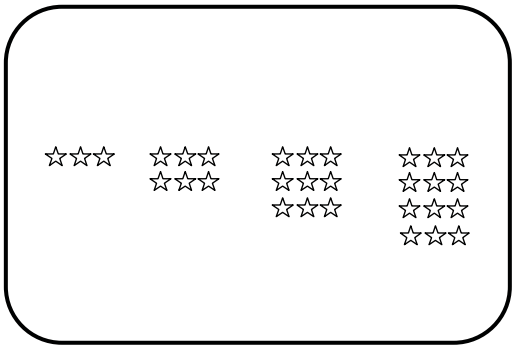

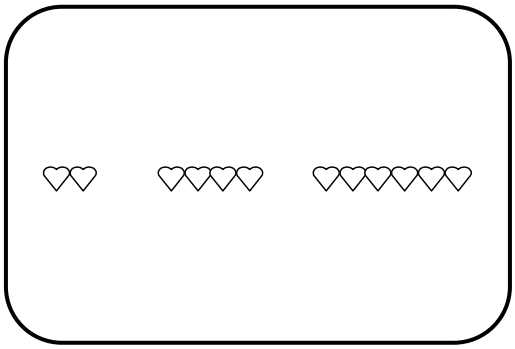

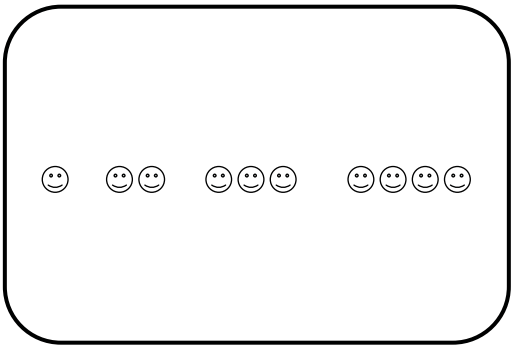

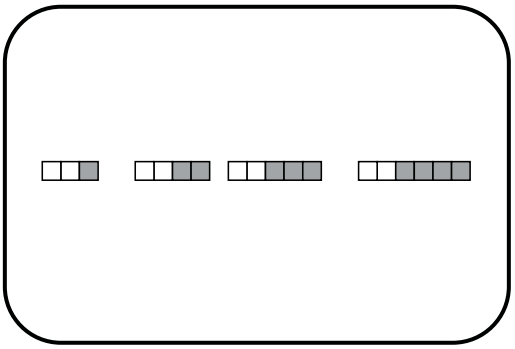

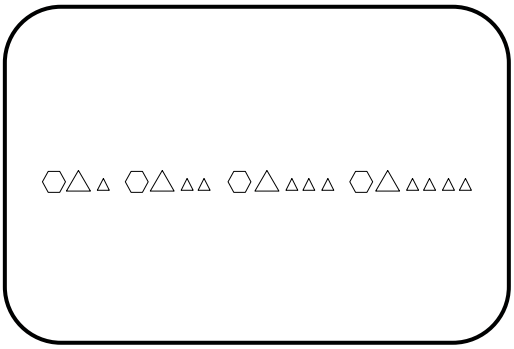

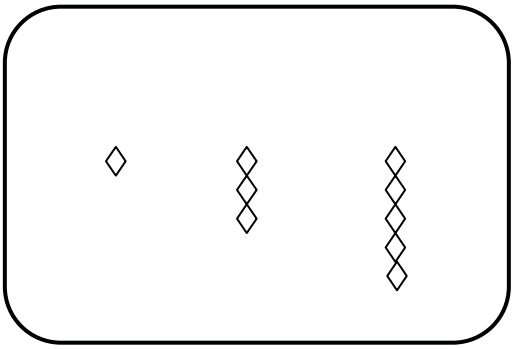

Presto Change-o! (continued)

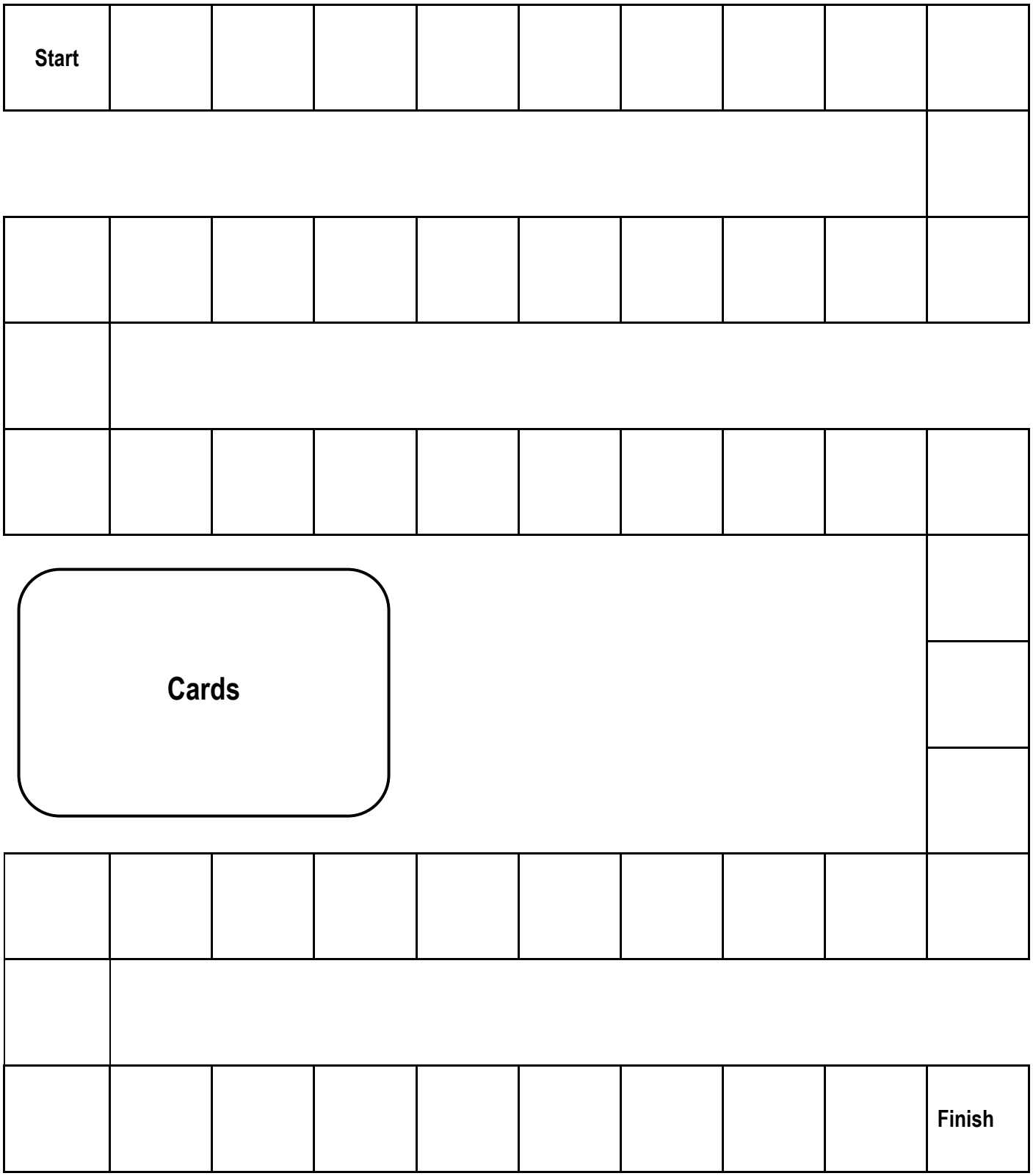

BLM 2.PR.3.1

Balance Scale Mat

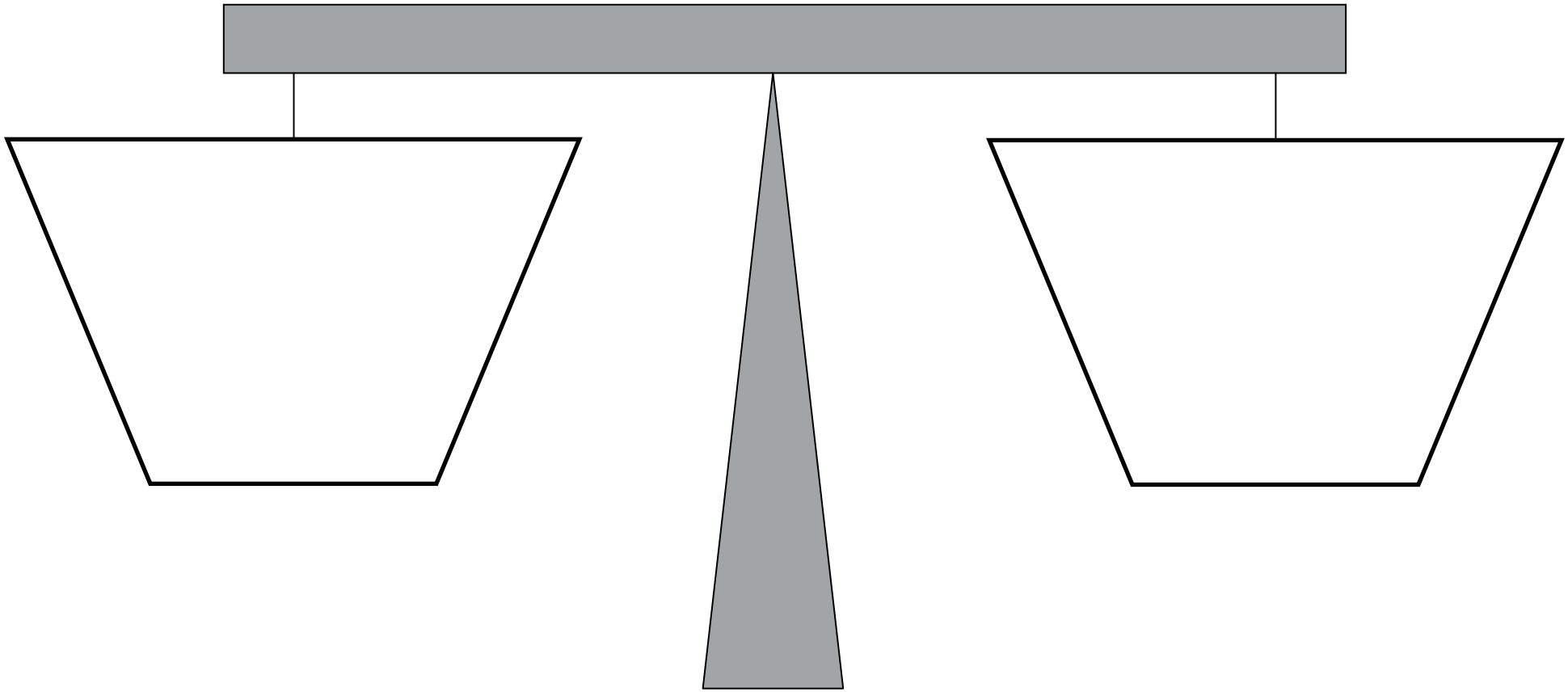

BLM 2.PR.3.2

Unequal Balance Scale Mat

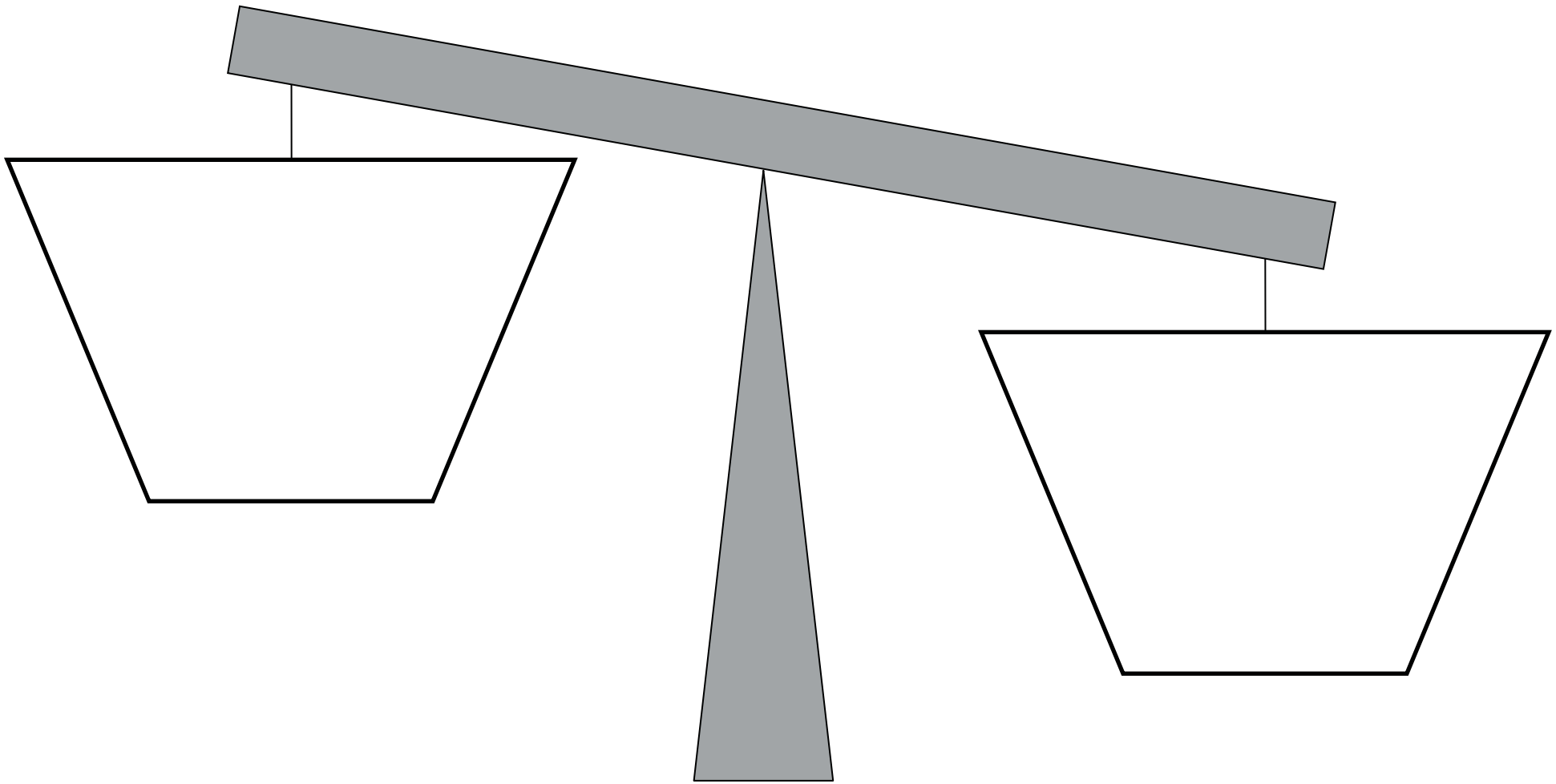

BLM 2.PR.3.2

Unequal Balance Scale Mat (continued)

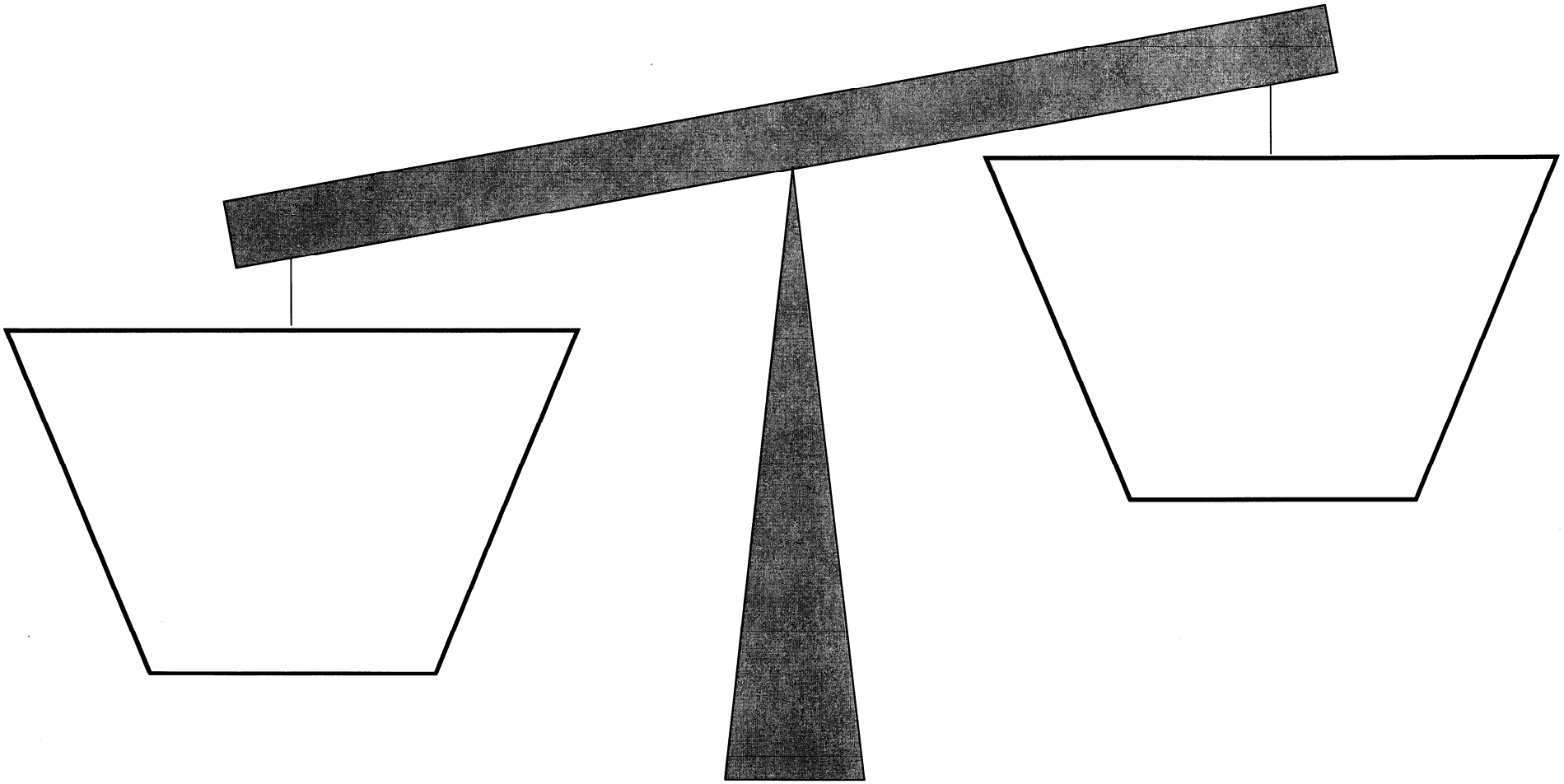

BLM 2.PR.3.3

Dominoes

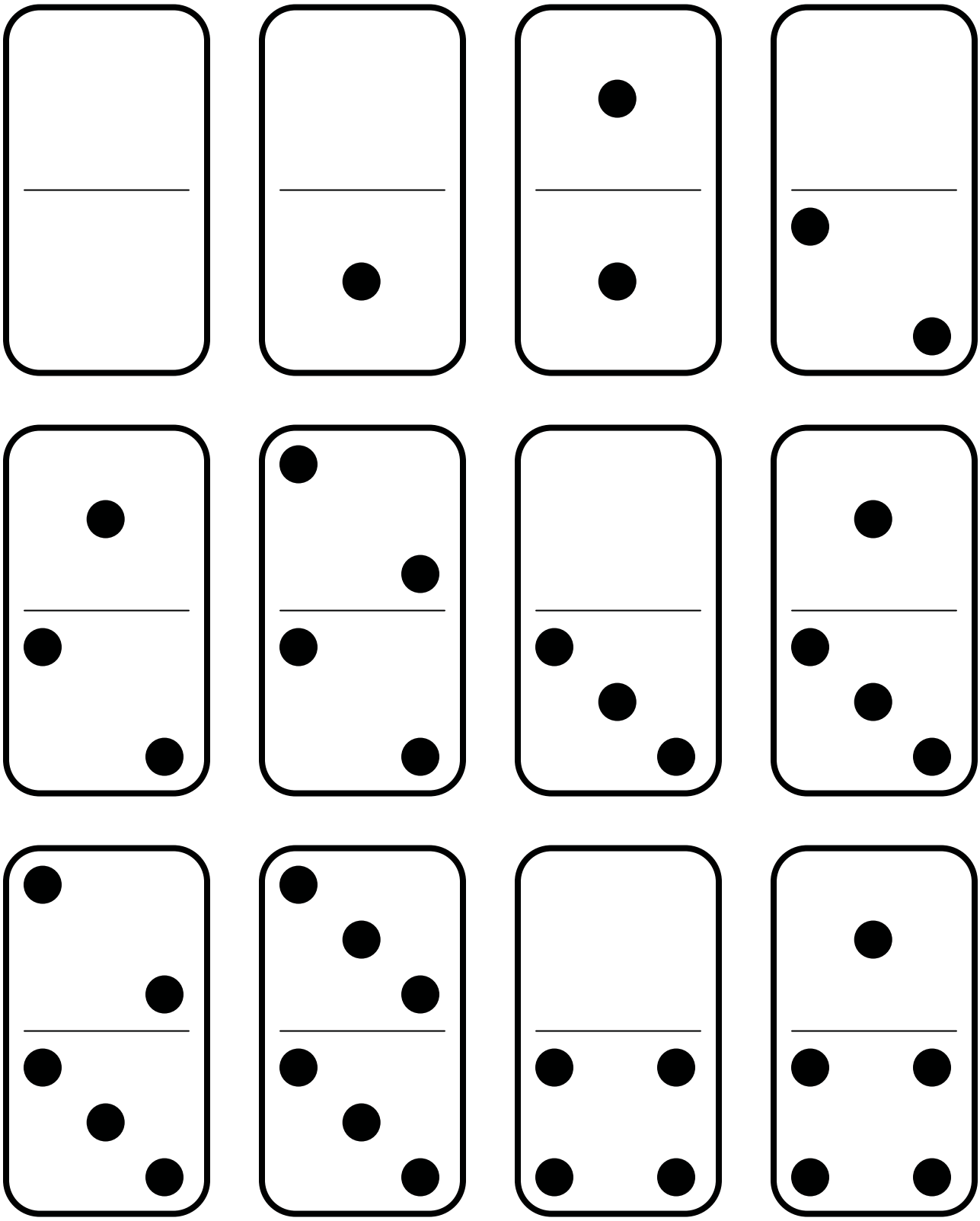

Dominoes (continued)

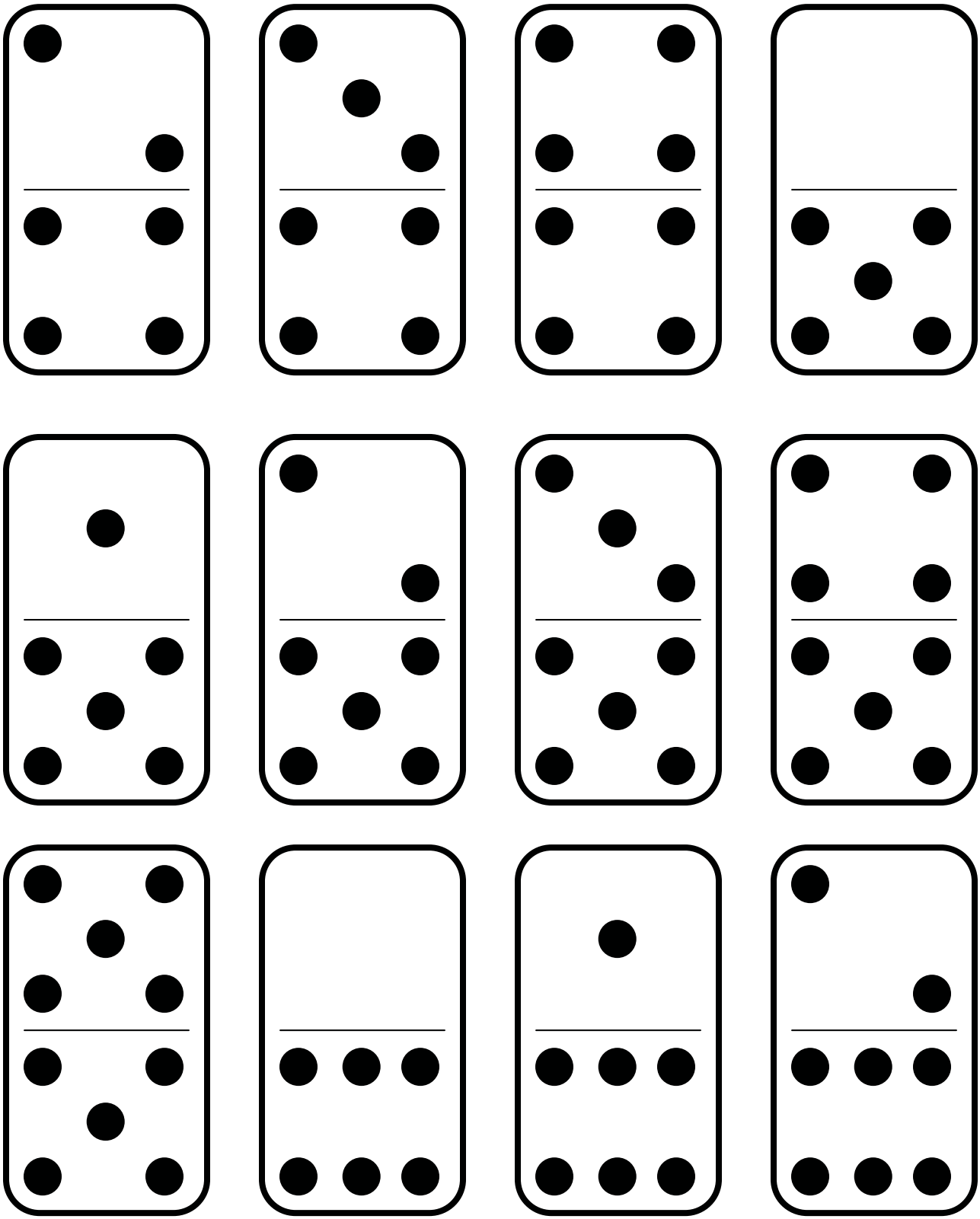

Dominoes (continued)

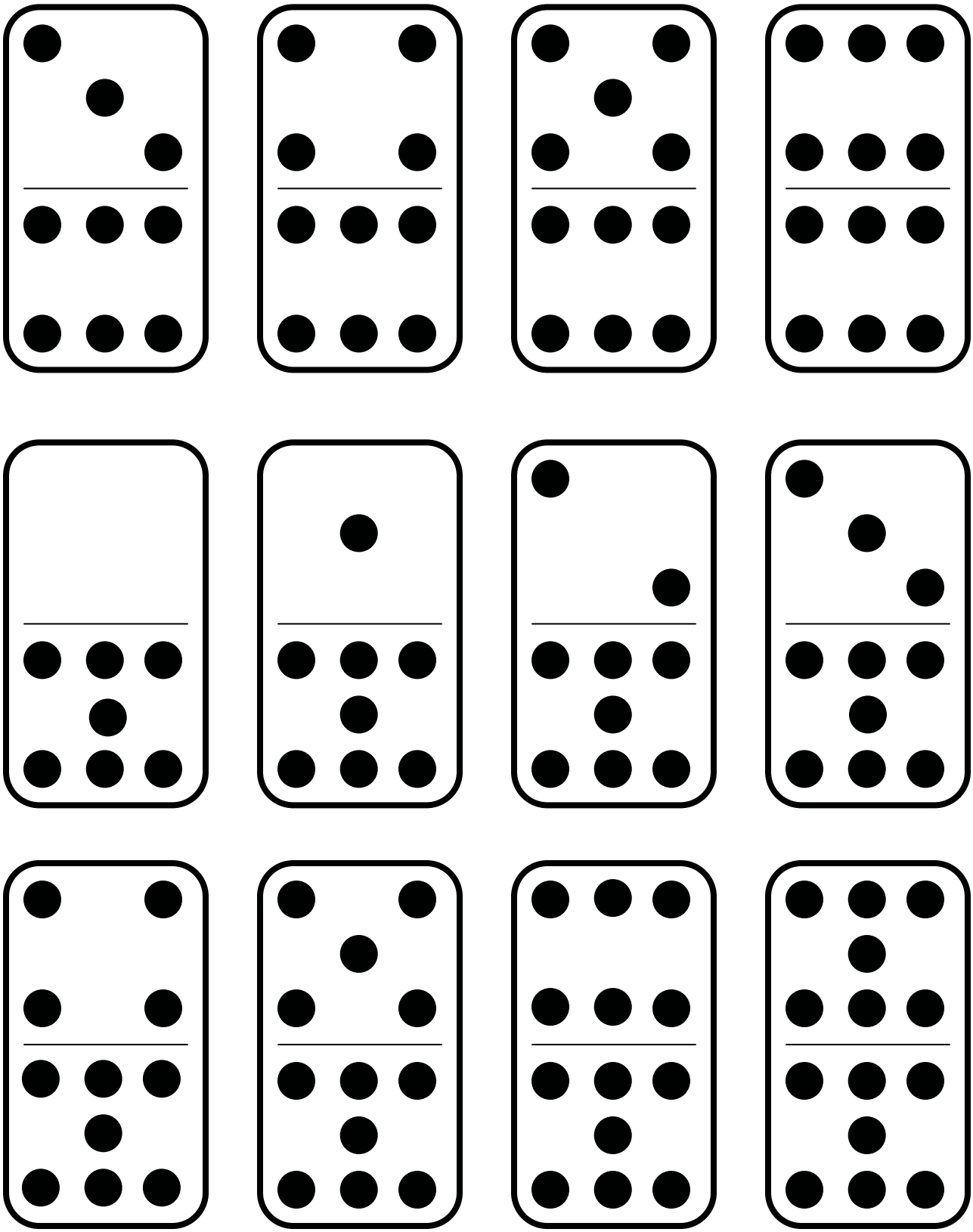

Dominoes (continued)

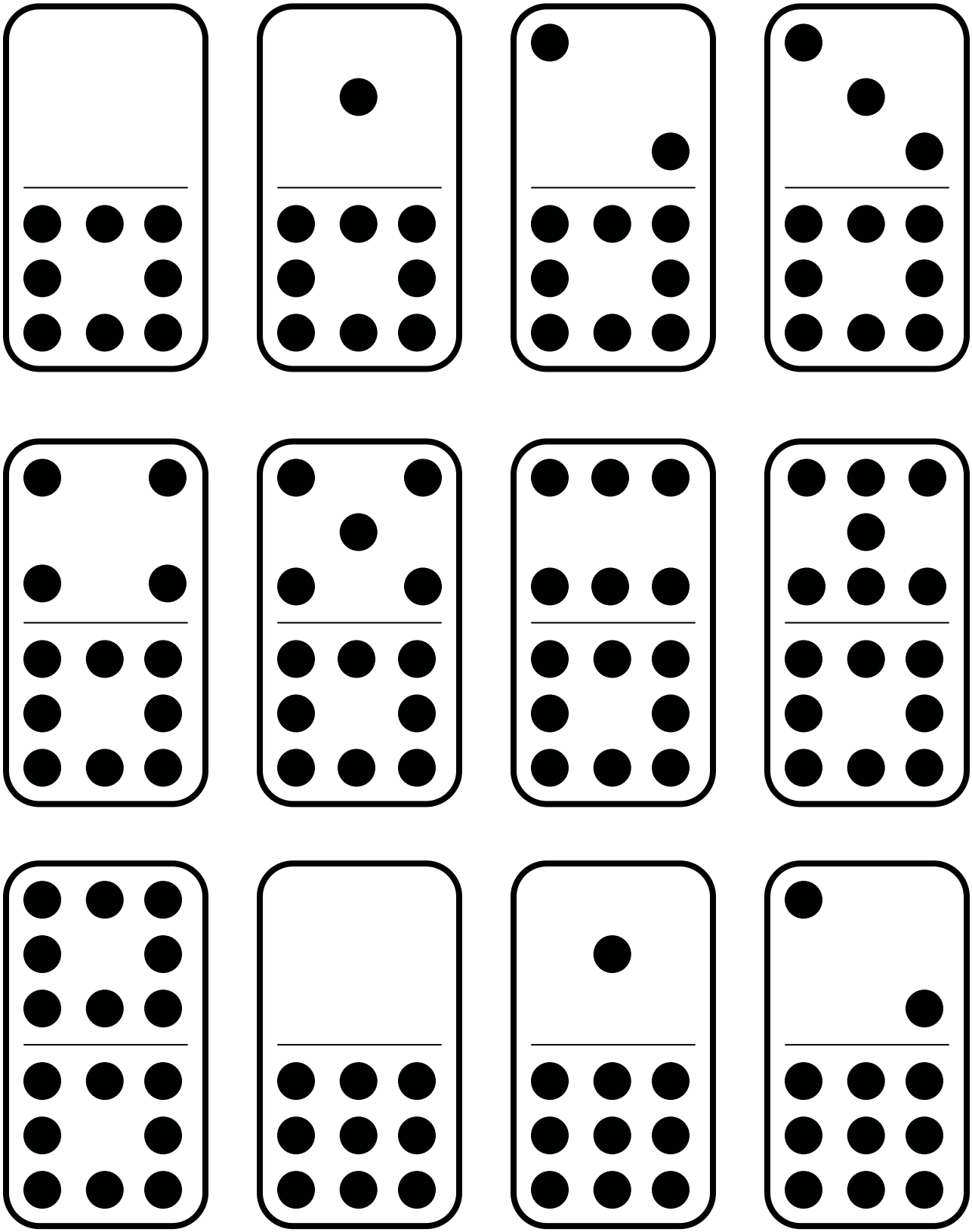

Dominoes (continued)

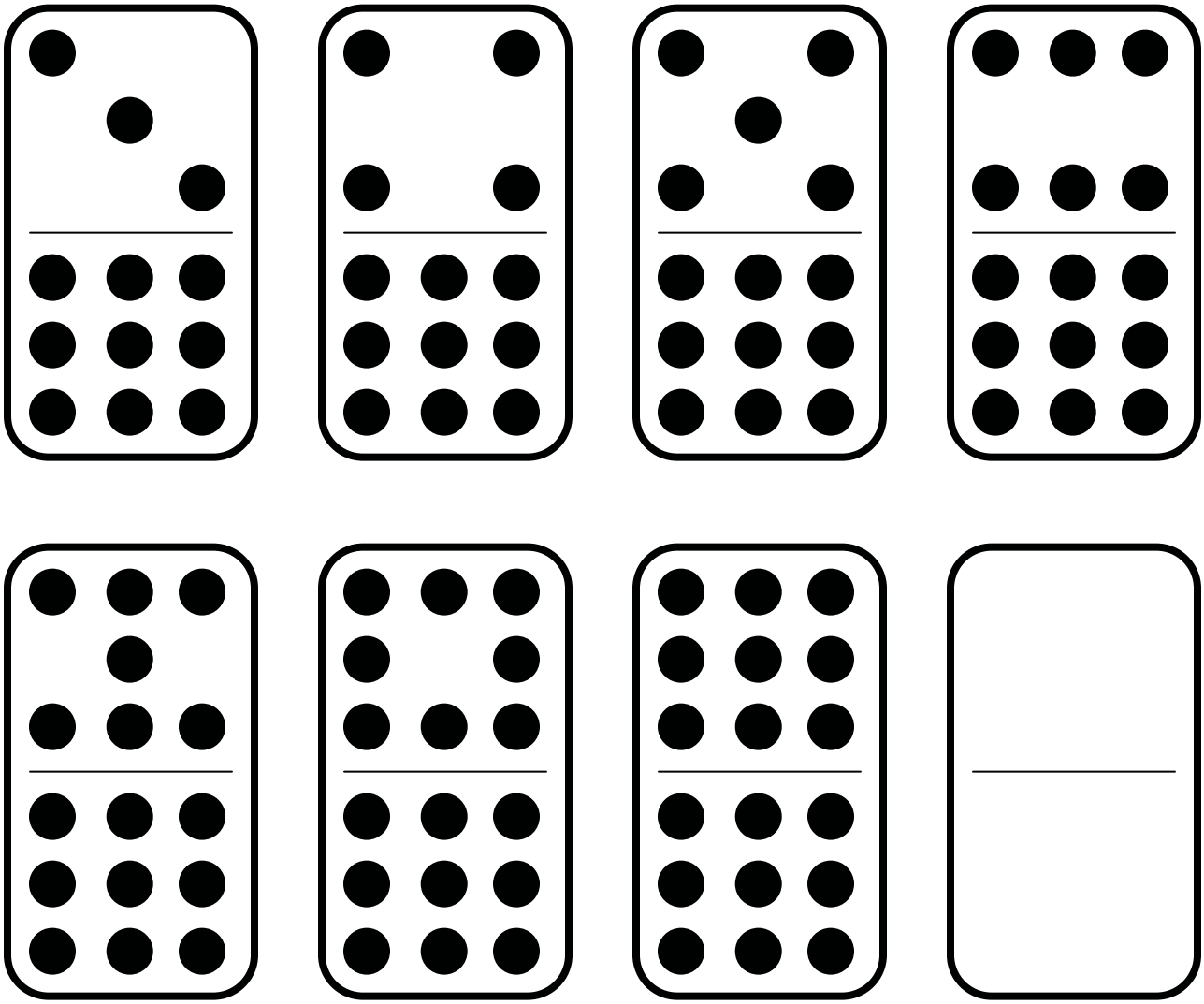

BLM 2.PR.3.4

Understanding Words Chart

What does it mean?	*Word*	*Picture*
Number examples	*Symbol*	

What does it mean?	*Word*	*Picture*
Number examples	*Symbol*	

BLM 2.PR.4.1

True or False Game

Materials:

Game board
True or false game cards
Game pieces

Directions:

Game cards are placed with number sentence facing up on the table.
Players take turns drawing a card, stating whether the number sentence/equation is true or false. If correct, the player moves their game marker 5 spaces for a true statement and 3 spaces for a false statement.

Scenario:

We have been asked to help design a True or False game for Grade 2 students. We already have the game board but we don't have the game cards. I need each of you to make 5 cards for the game. Each card needs to have a number sentence. The number sentence can be either true or false. The answer needs to be on the back of the card. Put a T for true or an F for false in the bottom right hand corner.

Sample:

26 + 32 = 44 + 14	T
Front	**Back**

Addressing student needs:

- Vary the number range assigned to each student
  - – combinations to 20
  - – combinations to 50
  - – combinations to 100

- Vary the operations used
  - – use only addition
  - – use only subtraction
  - – use a combination of both operations

- Colour code the cards based on the complexity of the equations.

BLM 2.PR.4.1

True or False Game (continued)

Start									
Finish									

BLM 2.SS.1.1

Calendar

Through the Year

January						
S	M	T	W	T	F	S
				1	2	3
4	5	6	7	8	9	10
11	12	13	14	15	16	17
18	19	20	21	22	23	24
25	26	27	28	29	30	31

February						
S	M	T	W	T	F	S
1	2	3	4	5	6	7
8	9	10	11	12	13	14
15	16	17	18	19	20	21
22	23	24	25	26	27	28

March						
S	M	T	W	T	F	S
1	2	3	4	5	6	7
8	9	10	11	12	13	14
15	16	17	18	19	20	21
22	23	24	25	26	27	28
29	30	31				

April						
S	M	T	W	T	F	S
			1	2	3	4
5	6	7	8	9	10	11
12	13	14	15	16	17	18
19	20	21	22	23	24	25
26	27	28	29	30		

May						
S	M	T	W	T	F	S
					1	2
3	4	5	6	7	8	9
10	11	12	13	14	15	16
17	18	19	20	21	22	23
24	25	26	27	28	29	30
31						

June						
S	M	T	W	T	F	S
	1	2	3	4	5	6
7	8	9	10	11	12	13
14	15	16	17	18	19	20
21	22	23	24	25	26	27
28	29	30				

July						
S	M	T	W	T	F	S
			1	2	3	4
5	6	7	8	9	10	11
12	13	14	15	16	17	18
19	20	21	22	23	24	25
26	27	28	29	30	31	

August						
S	M	T	W	T	F	S
						1
2	3	4	5	6	7	8
9	10	11	12	13	14	15
16	17	18	19	20	21	22
23	24	25	26	27	28	29
30	31					

September						
S	M	T	W	T	F	S
		1	2	3	4	5
6	7	8	9	10	11	12
13	14	15	16	17	18	19
20	21	22	23	24	25	26
27	28	29	30			

October						
S	M	T	W	T	F	S
				1	2	3
4	5	6	7	8	9	10
11	12	13	14	15	16	17
18	19	20	21	22	23	24
25	26	27	28	29	30	31

November						
S	M	T	W	T	F	S
1	2	3	4	5	6	7
8	9	10	11	12	13	14
15	16	17	18	19	20	21
22	23	24	25	26	27	28
29	30					

December						
S	M	T	W	T	F	S
		1	2	3	4	5
6	7	8	9	10	11	12
13	14	15	16	17	18	19
20	21	22	23	24	25	26
27	28	29	30	31		

Build-a-Week Game

Build a Week

Game Cards

Build-a-Week Game (continued)

Sunday	Monday	Tuesday	Wednesday	Thursday	Friday	Saturday
Sunday	Monday	Tuesday	Wednesday	Thursday	Friday	Saturday
Sunday	Monday	Tuesday	Wednesday	Thursday	Friday	Saturday
Sunday	Monday	Tuesday	Wednesday	Thursday	Friday	Saturday

BLM 2.SS.1.3

Months

January

BLM 2.SS.1.3

Months (continued)

February

Months (continued)

March

BLM 2.SS.1.3

Months (continued)

April

BLM 2.SS.1.3

Months (continued)

May

BLM 2.SS.1.3

Months (continued)

June

BLM 2.SS.1.3

Months (continued)

July

Months (continued)

August

BLM 2.SS.1.3

Months (continued)

September

Months (continued)

October

BLM 2.SS.1.3

Months (continued)

November

BLM 2.SS.1.3

Months (continued)

December

BLM 2.SS.1.4

Missing Months Game

February, _____, April

_____, October, November

January, _____, March

_____, June, July

February, March, _____

_____, March, April

January, February, _____

August, September, _____

April, _____, June

_____, April, May

June, _____, August

February, March, ____

Missing Months Game (continued)

March, _____, May	_____, May, June
March, _____, May	_____, September, October
August, September, _____	_____, May, June
April, May, ____	September, October, ___
August, _____, October	_____, October, November
October, _____, December	April, May, _____

BLM 2.SS.1.4

Missing Months Game (continued)

Start									
Finish									

BLM 2.SS.4.1

What Does It Measure?

Name: _____

Directions: With a partner, measure different objects in the classroom. Fill in the chart.

Object	Unit of Measure	Estimate	Actual

Measurement Tic-Tac-Toe

Name: _____

Measure the length of three different objects. Order the objects from shortest to longest. Record your results.	Select three different objects. Find their length and their mass. Record your results.	Find the mass of three different objects. Order them from heaviest to lightest. Record your results.
Make your own “ruler.” Use it to measure two different objects. Record your results.	Measure the masking tape lines on the floor. Record your results.	Demonstrate how to measure an object using only one unit.
Explain how to estimate length.	If you change the position of an object do its measurements change? Explain your thinking.	Measure an object of your choice. Explain your choice of unit.

BLM 2.SS.6.1

Problem-Solving Attribute Mat

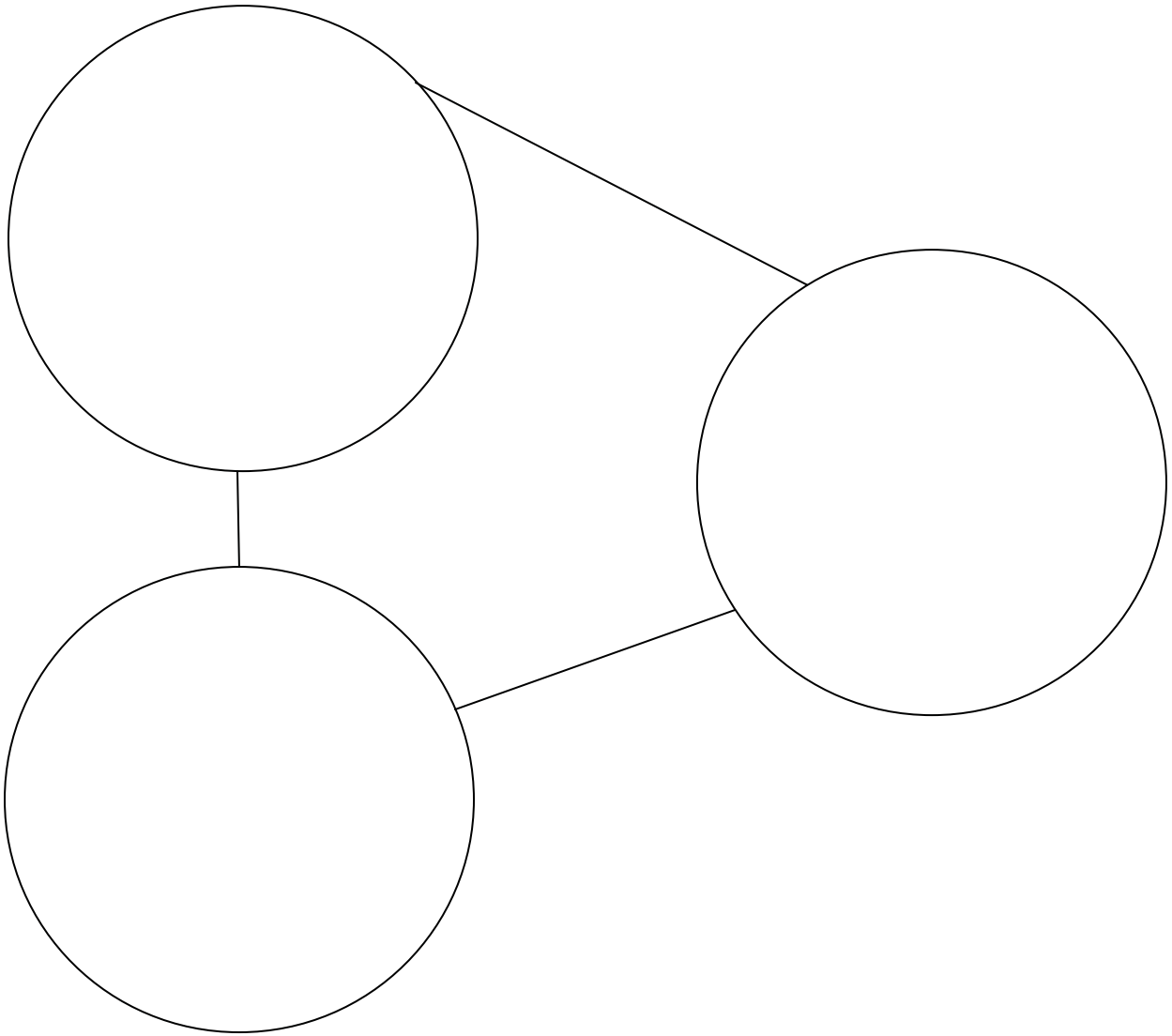

BLM 2.SS.6.1

Problem-Solving Attribute Mat (continued)

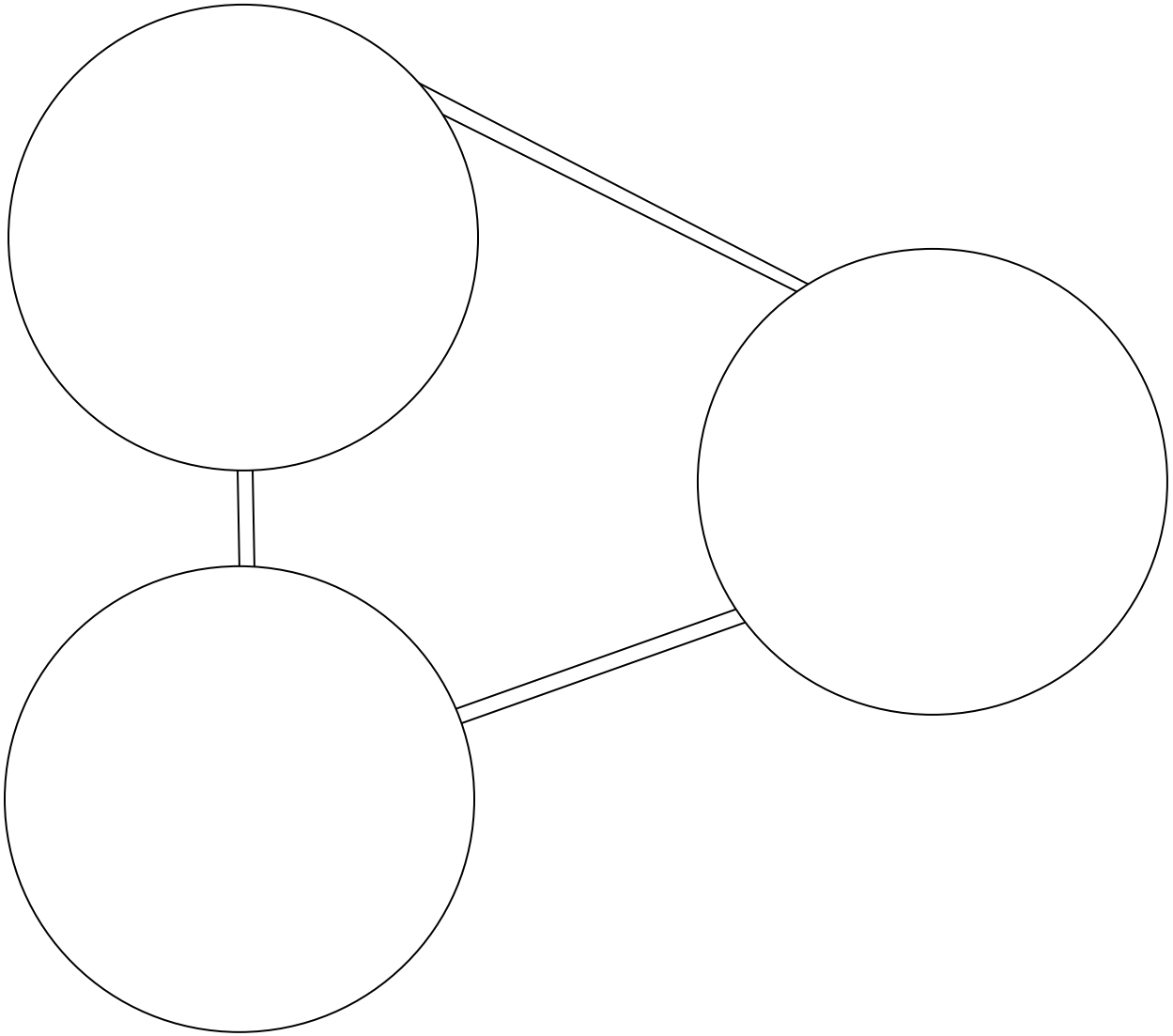

BLM 2.SS.6.1

Problem-Solving Attribute Mat (continued)

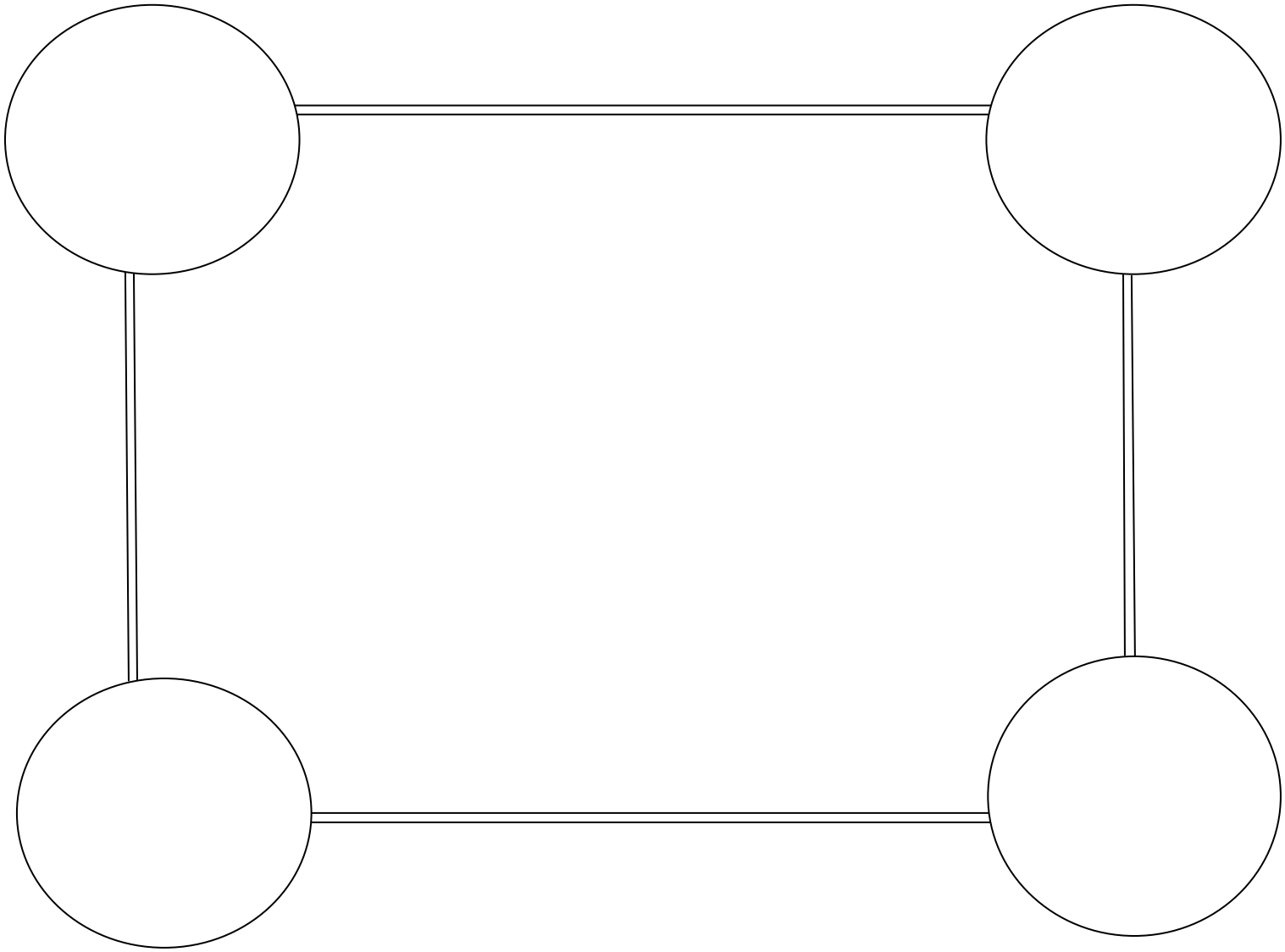

BLM 2.SS.6.2

Venn Diagram

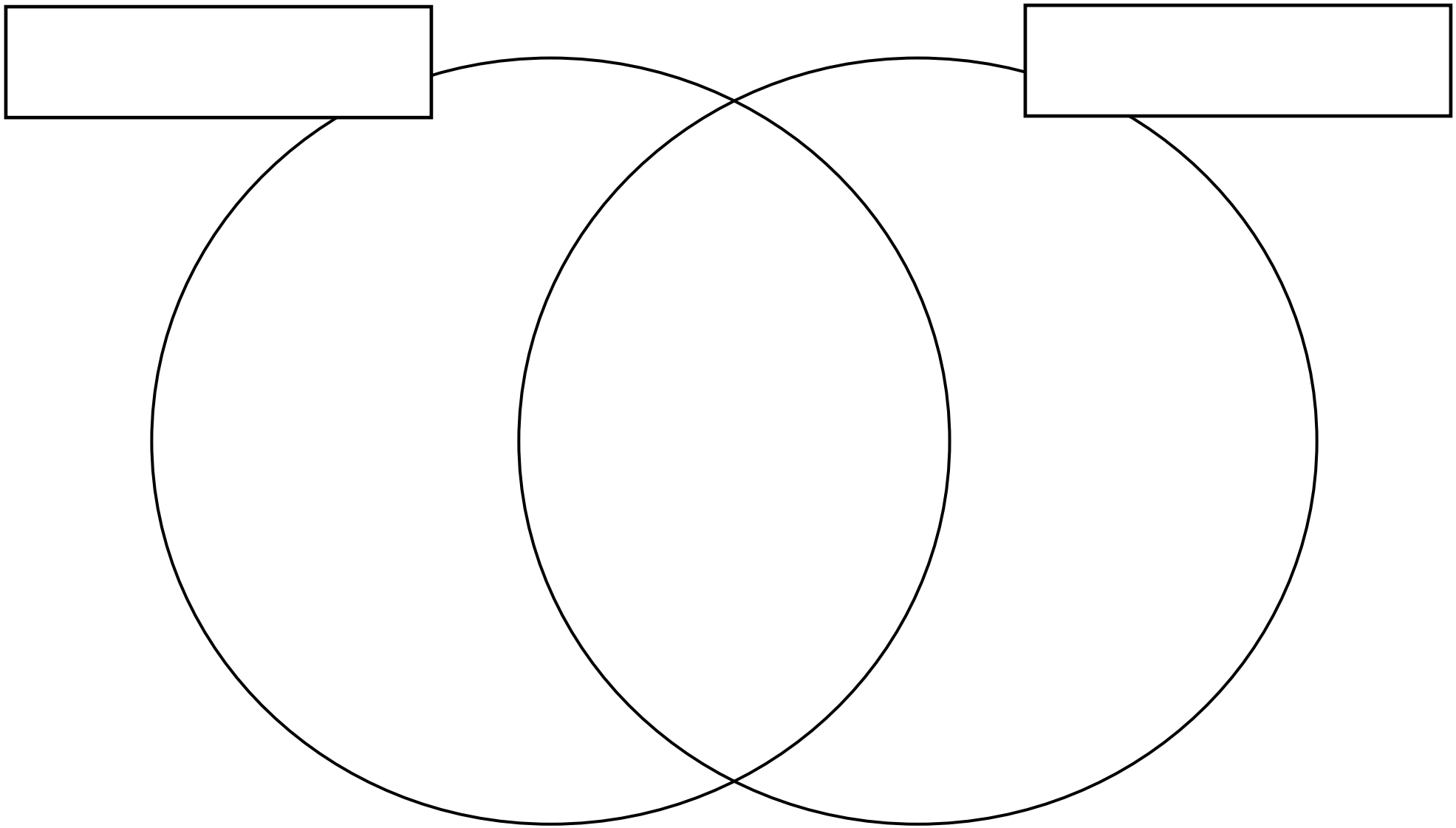

BLM 2.SS.7.1

3-

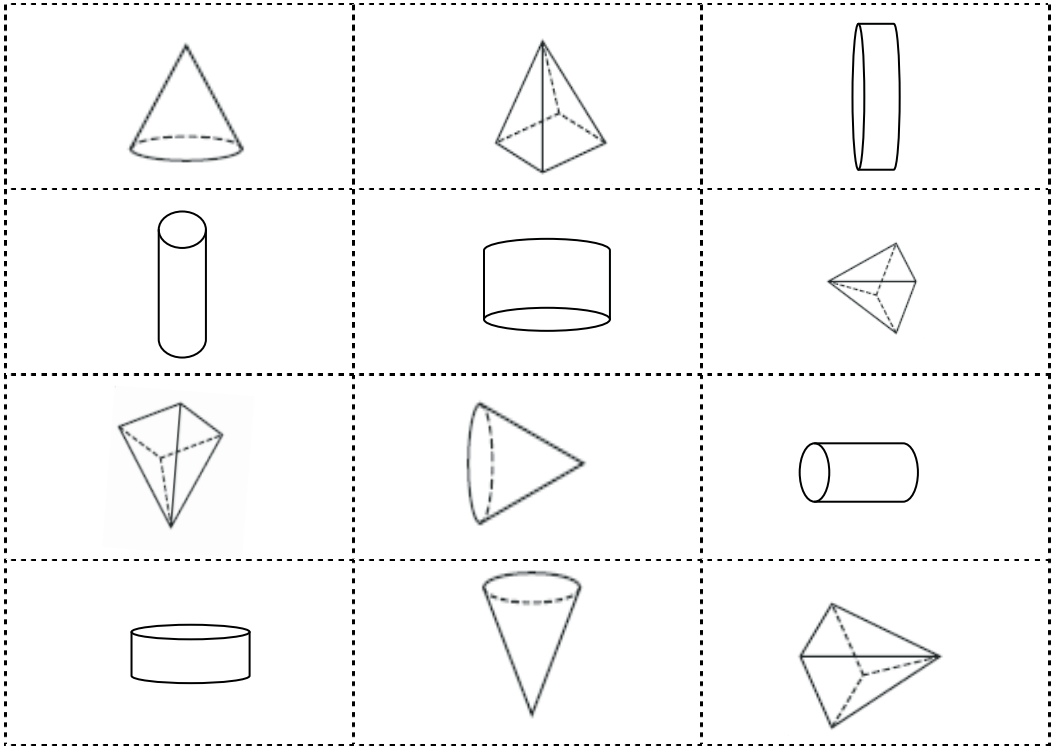

D Object Sort

Name: _____

Cut out the pictures of the 3-D objects and place them correctly in the chart.

3-D Object Sort (continued)

Name: _____

Cylinders	Cones	Pyramids

BLM 2.SS.7.2

2-

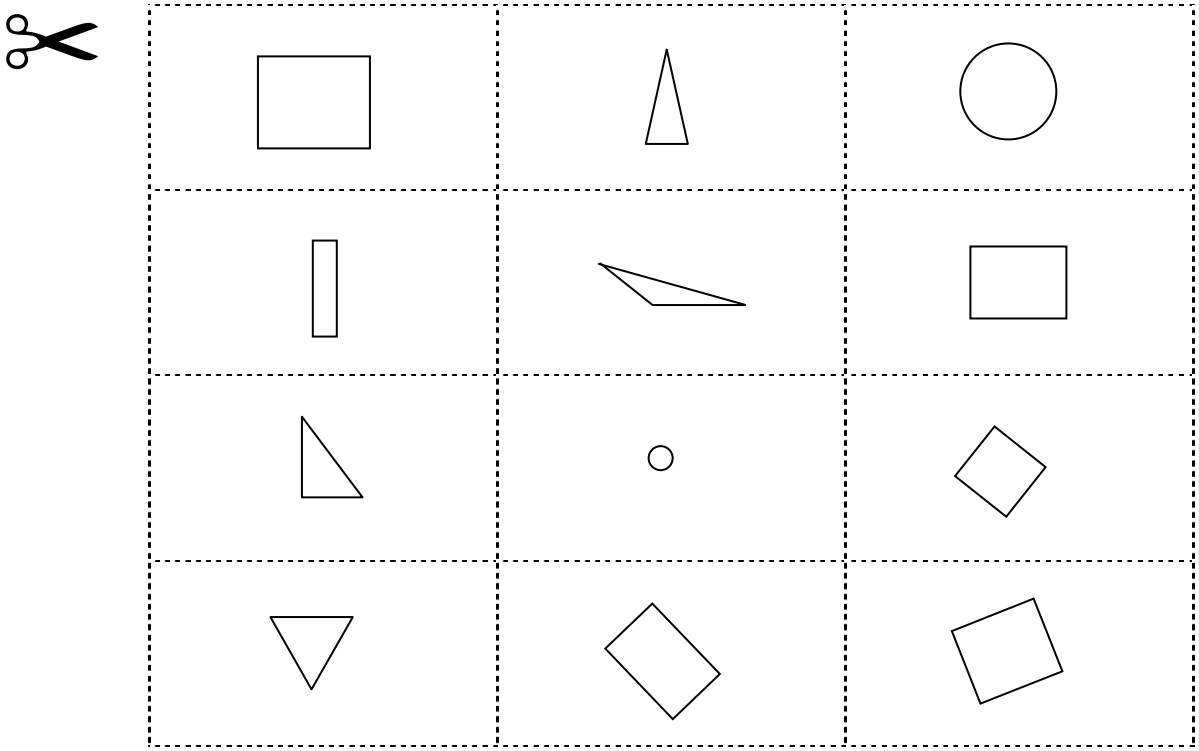

D Shape Sort

Name: _____

Cut out the pictures of the 2-D shapes and place them correctly in the chart.

BLM 2.SS.7.2

2-D Shape Sort (continued)

Name: _____

Triangles	Squares	Rectangles	Circles